Fraction unitaire d'un Entier sur une Droite Numérique Nom:

Utilisez la droite numérique pour résoudre chaque problème. Le premier est résolu.

1)

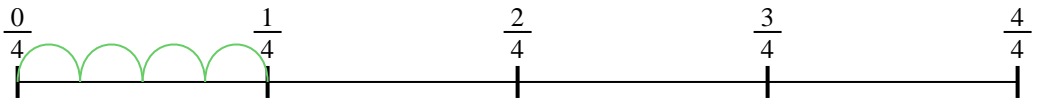

$\frac{1}{4} \div 4$

2)

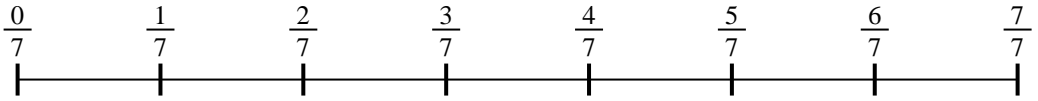

$\frac{1}{7} \div 6$

3)

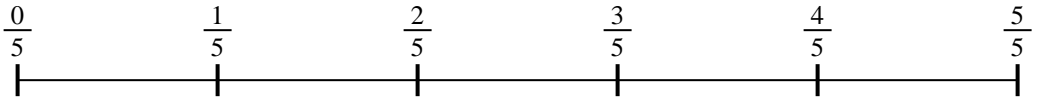

$\frac{1}{5} \div 5$

4)

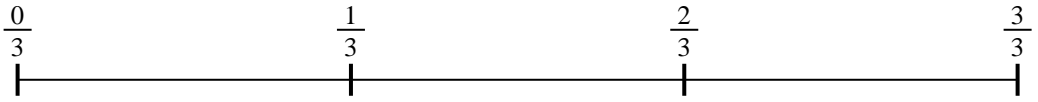

$\frac{1}{3} \div 3$

5)

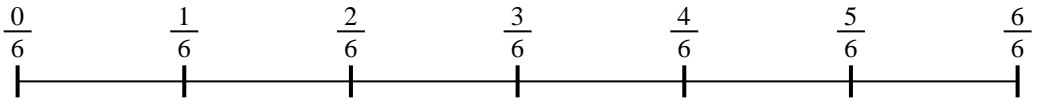

$\frac{1}{6} \div 6$

6)

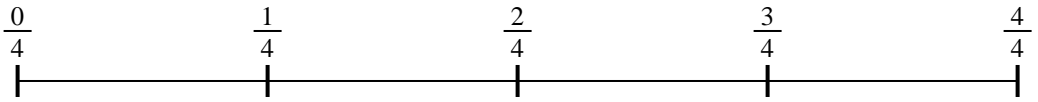

$\frac{1}{4} \div 5$

7)

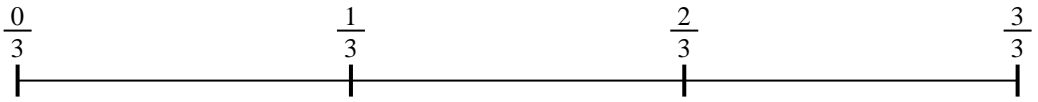

$\frac{1}{3} \div 6$

8)

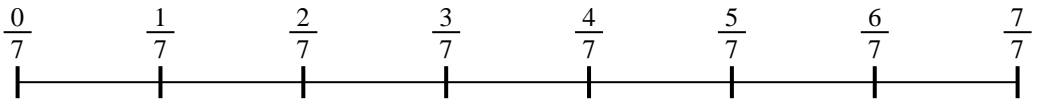

$\frac{1}{7} \div 2$

9)

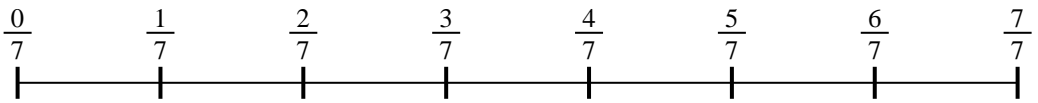

$\frac{1}{7} \div 3$

Réponses

1. _____
2. _____
3. _____
4. _____
5. _____
6. _____
7. _____
8. _____
9. _____

1-9	89	78	67	56	44	33	22	11	0

Fraction unitaire d'un Entier sur une Droite Numérique Nom: **Clé**

Utilisez la droite numérique pour résoudre chaque problème. Le premier est résolu.

1)

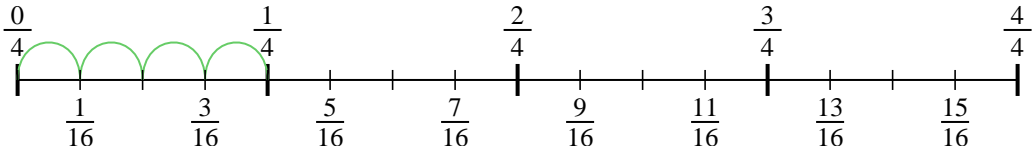

$\frac{1}{4} \div 4$

2)

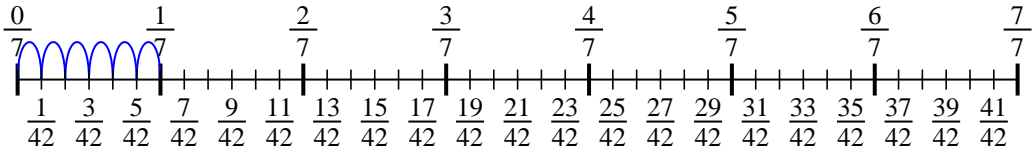

$\frac{1}{7} \div 6$

3)

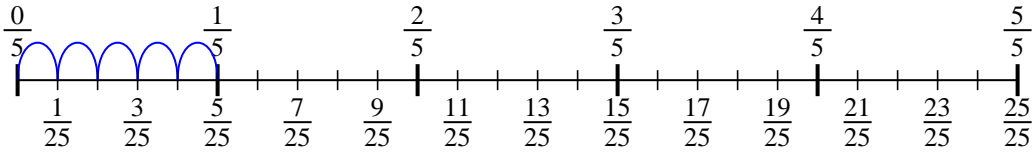

$\frac{1}{5} \div 5$

4)

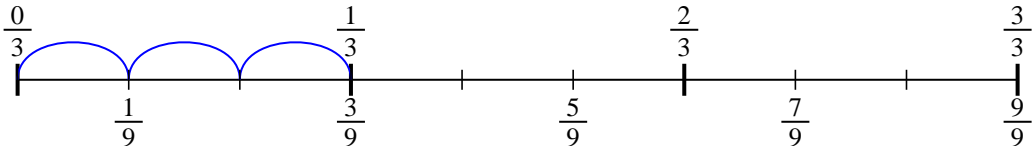

$\frac{1}{3} \div 3$

5)

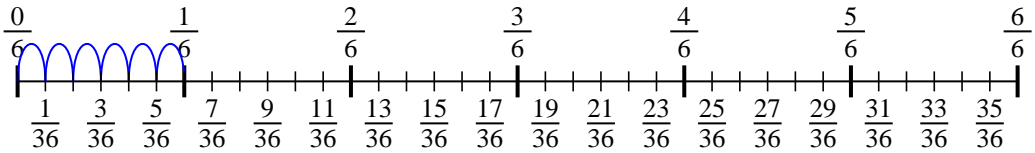

$\frac{1}{6} \div 6$

6)

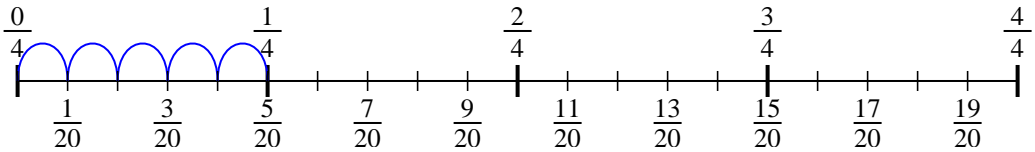

$\frac{1}{4} \div 5$

7)

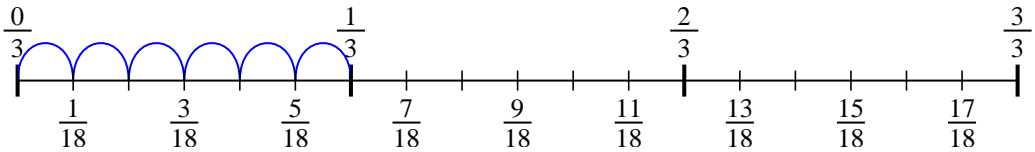

$\frac{1}{3} \div 6$

8)

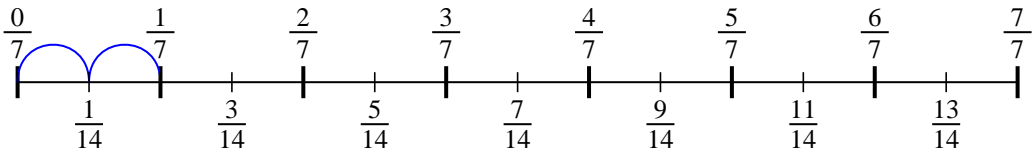

$\frac{1}{7} \div 2$

9)

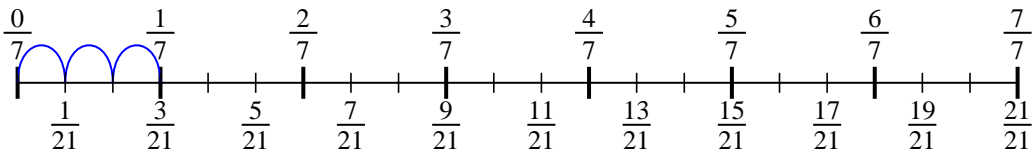

$\frac{1}{7} \div 3$

Réponses

1. $\frac{1}{16}$
2. $\frac{1}{42}$
3. $\frac{1}{25}$
4. $\frac{1}{9}$
5. $\frac{1}{36}$
6. $\frac{1}{20}$
7. $\frac{1}{18}$
8. $\frac{1}{14}$
9. $\frac{1}{21}$

1-9	89	78	67	56	44	33	22	11	0

Fraction unitaire d'un Entier sur une Droite Numérique Nom:

Utilisez la droite numérique pour résoudre chaque problème. Le premier est résolu.

$1/42$	$1/20$	$1/14$	$1/21$
$1/36$	$1/25$	$1/16$	$1/9$
$1/18$			

1)

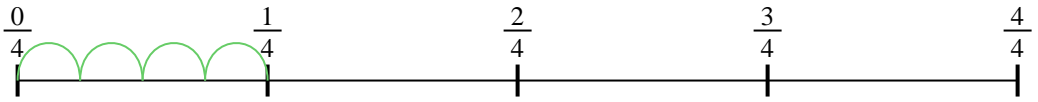

$1/4 \div 4$

2)

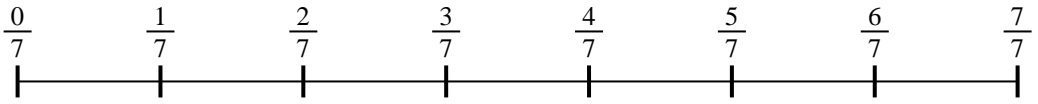

$1/7 \div 6$

3)

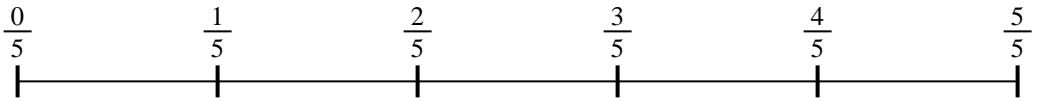

$1/5 \div 5$

4)

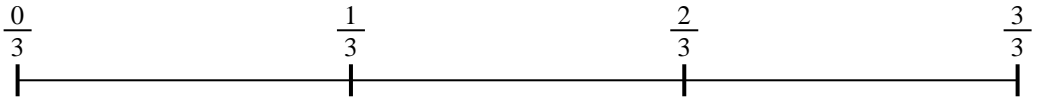

$1/3 \div 3$

5)

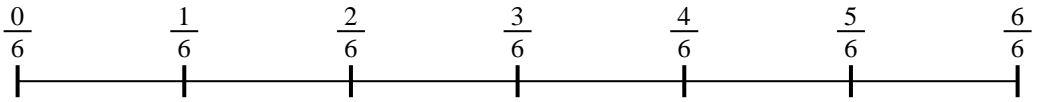

$1/6 \div 6$

6)

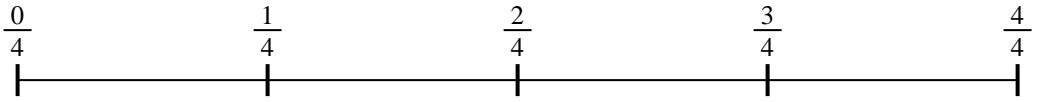

$1/4 \div 5$

7)

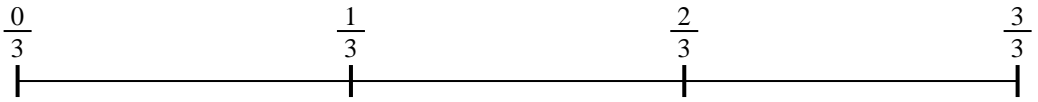

$1/3 \div 6$

8)

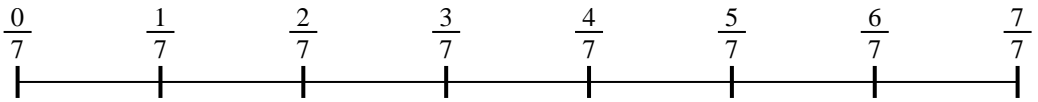

$1/7 \div 2$

9)

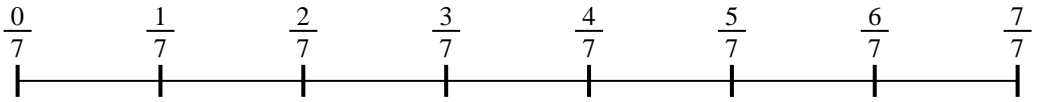

$1/7 \div 3$

Réponses

1. _____
2. _____
3. _____
4. _____
5. _____
6. _____
7. _____
8. _____
9. _____

1-9	89	78	67	56	44	33	22	11	0