Arrondir au Centième avec une Droite Numérique

Nom:

Avec les droites numériques arrondir chaque nombre à la centaine la plus proche.

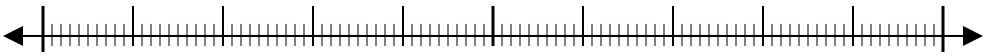

Ex) 612

1)

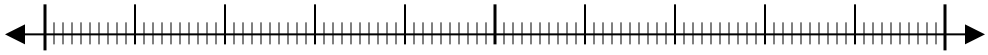

9 223

2)

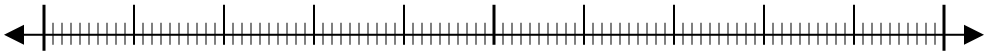

17 922

3)

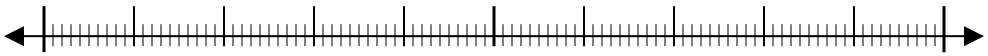

87 465

4) 653

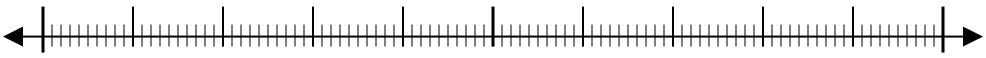

5)

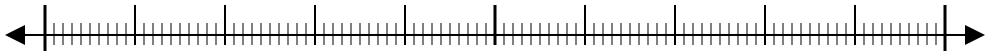

3 616

6)

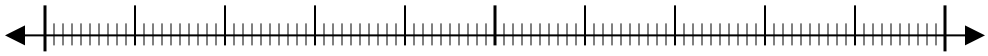

6 677

7)

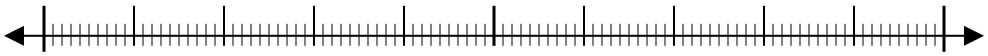

22 598

8)

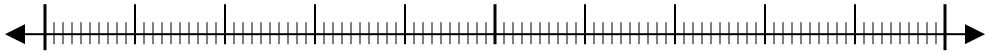

1 241

9) 960

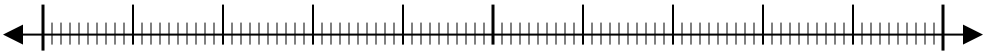

10) 873

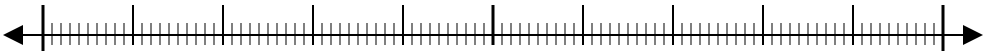

Réponses

Ex. **600**

1. _____
2. _____
3. _____
4. _____
5. _____
6. _____
7. _____
8. _____
9. _____
10. _____

1-10	90	80	70	60	50	40	30	20	10	0

Arrondir au Centième avec une Droite Numérique Nom: **Clé**

Avec les droites numériques arrondir chaque nombre à la centaine la plus proche.

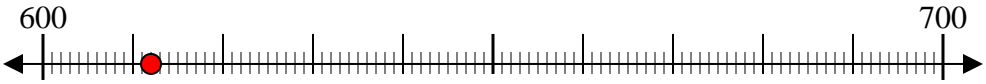

Ex) 612

1)

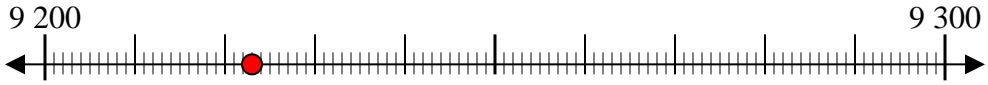

9 223

2)

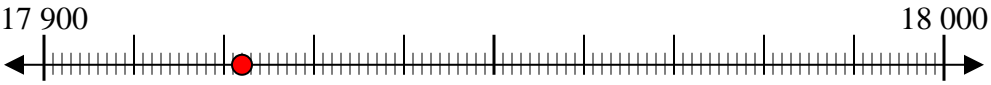

17 922

3)

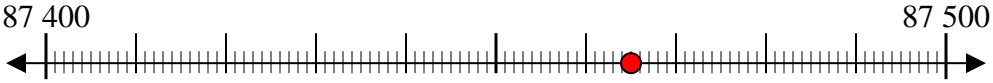

87 465

4) 653

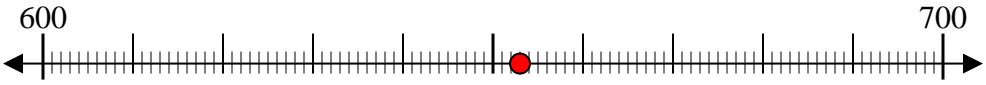

5)

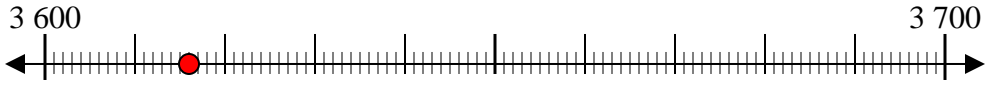

3 616

6)

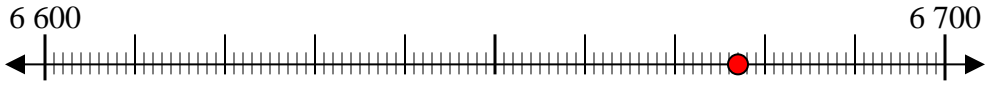

6 677

7)

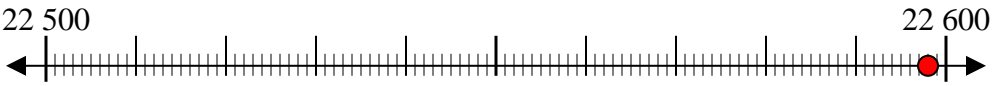

22 598

8)

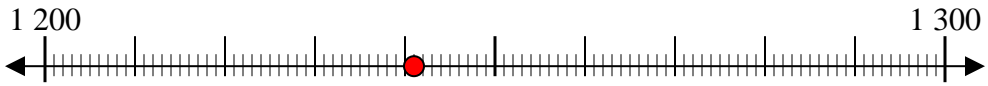

1 241

9) 960

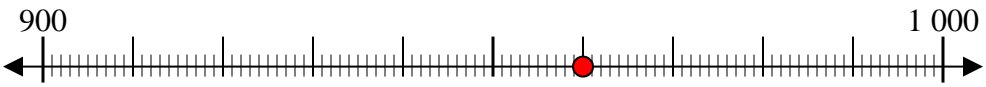

10) 873

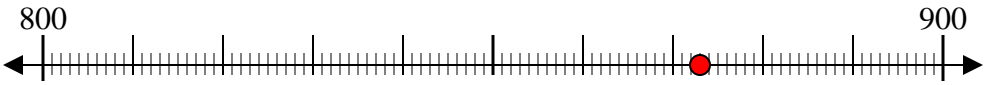

Réponses

Ex.	600
1.	9 200
2.	17 900
3.	87 500
4.	700
5.	3 600
6.	6 700
7.	22 600
8.	1 200
9.	1 000
10.	900

1-10	90	80	70	60	50	40	30	20	10	0

Arrondir au Centième avec une Droite Numérique

Nom:

Avec les droites numériques arrondir chaque nombre à la centaine la plus proche.

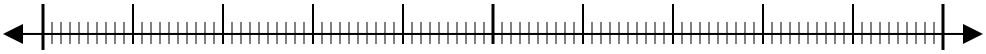

Ex) 356

1)

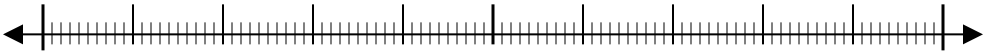

1 360

2)

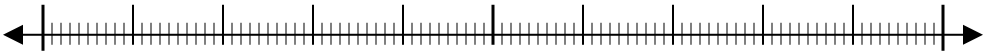

7 216

3)

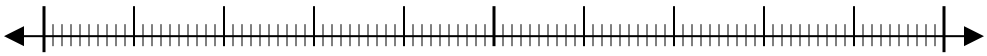

51 669

4) 670

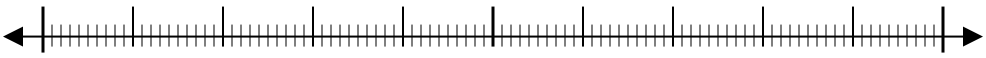

5) 171

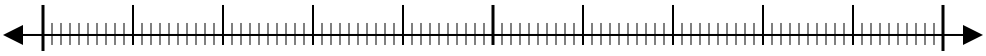

6)

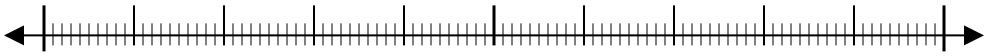

80 458

7)

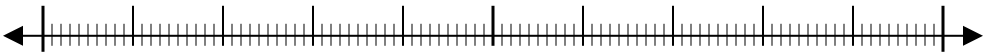

9 425

8) 616

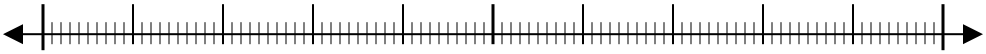

9)

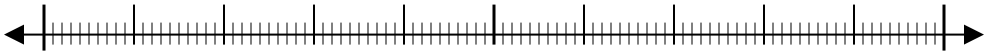

88 299

10)

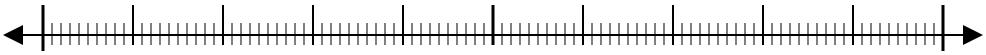

5 076

Réponses

Ex. **400**

1. _____
2. _____
3. _____
4. _____
5. _____
6. _____
7. _____
8. _____
9. _____
10. _____

1-10	90	80	70	60	50	40	30	20	10	0

Arrondir au Centième avec une Droite Numérique Nom: **Clé**

Avec les droites numériques arrondir chaque nombre à la centaine la plus proche.

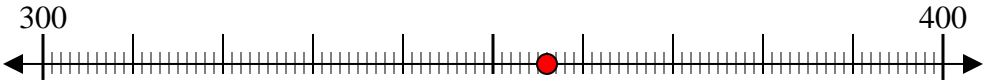

Ex) 356

1)

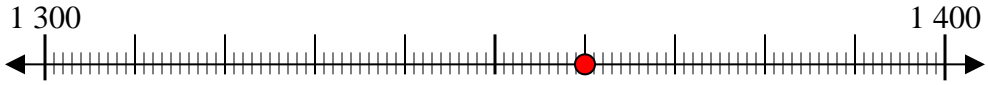

1 360

2)

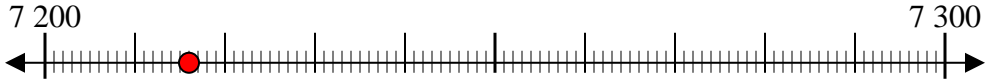

7 216

3)

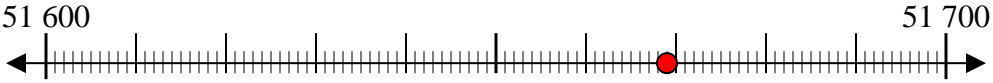

51 669

4) 670

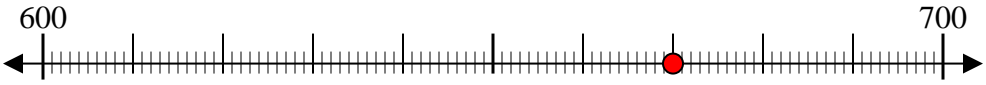

5) 171

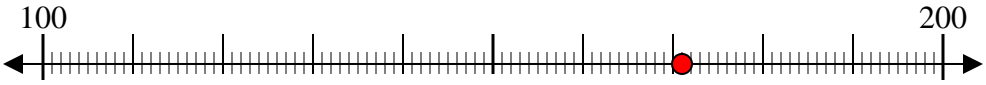

6)

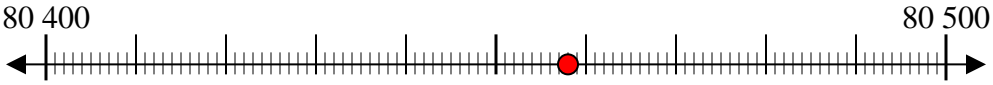

80 458

7)

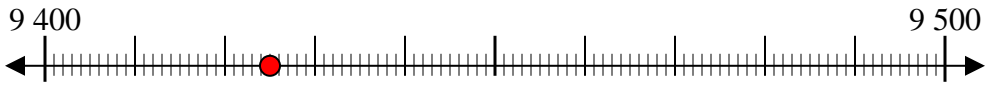

9 425

8) 616

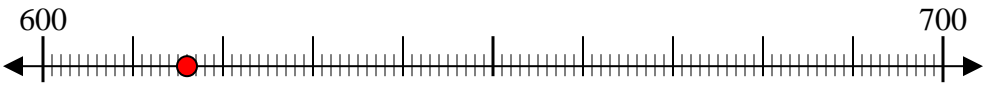

9)

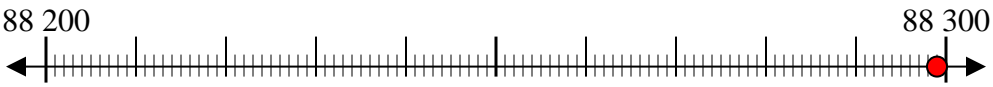

88 299

10)

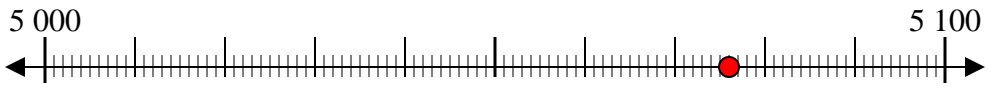

5 076

Réponses

Ex.	400
1.	1 400
2.	7 200
3.	51 700
4.	700
5.	200
6.	80 500
7.	9 400
8.	600
9.	88 300
10.	5 100

1-10	90	80	70	60	50	40	30	20	10	0

Arrondir au Centième avec une Droite Numérique

Nom:

Avec les droites numériques arrondir chaque nombre à la centaine la plus proche.

Ex) 908

1) 257

2) 8 566

3) 18 478

4) 84 766

5) 991

6) 76 319

7) 759

8) 4 490

9) 70 699

10) 1 399

Réponses

Ex. 900

1. _____
2. _____
3. _____
4. _____
5. _____
6. _____
7. _____
8. _____
9. _____
10. _____

1-10	90	80	70	60	50	40	30	20	10	0

Arrondir au Centième avec une Droite Numérique Nom: **Clé**

Avec les droites numériques arrondir chaque nombre à la centaine la plus proche.

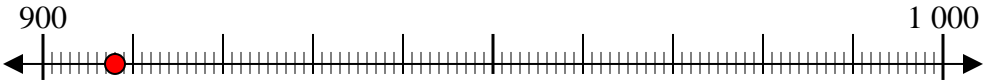

Ex) 908

1) 257

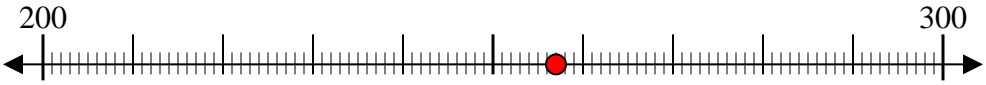

2)

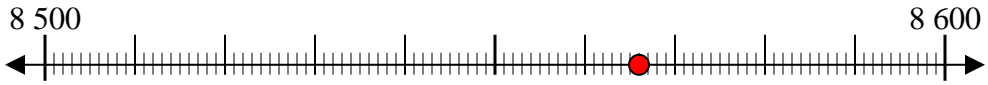

8 566

3)

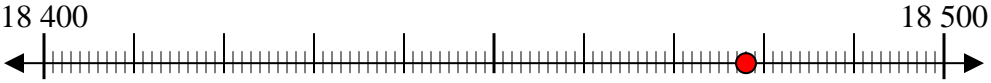

18 478

4)

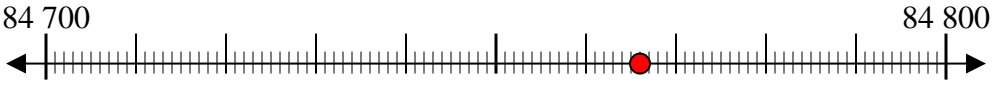

84 766

5) 991

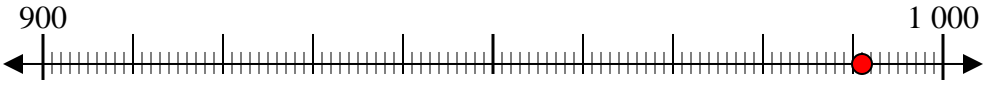

6)

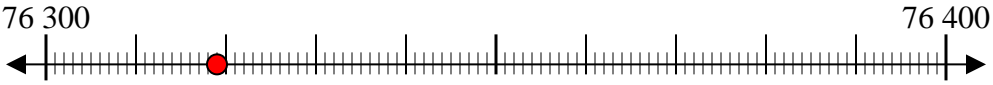

76 319

7) 759

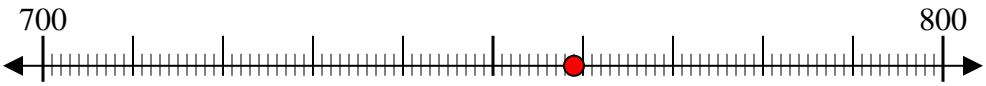

8)

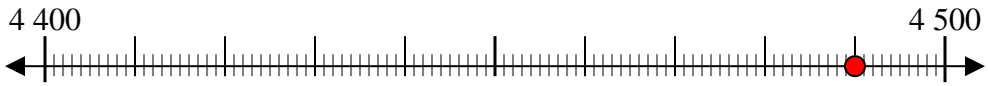

4 490

9)

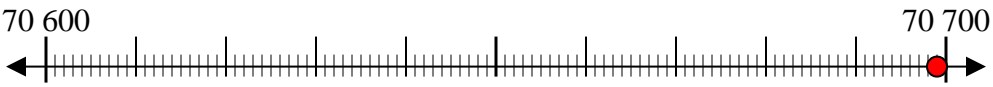

70 699

10)

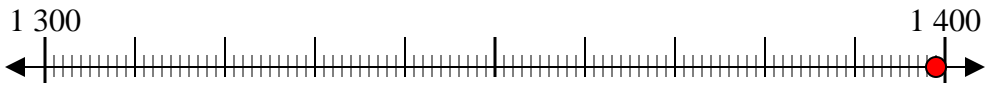

1 399

Réponses

Ex.	900
1.	300
2.	8 600
3.	18 500
4.	84 800
5.	1 000
6.	76 300
7.	800
8.	4 500
9.	70 700
10.	1 400

1-10	90	80	70	60	50	40	30	20	10	0

Arrondir au Centième avec une Droite Numérique

Nom:

Avec les droites numériques arrondir chaque nombre à la centaine la plus proche.

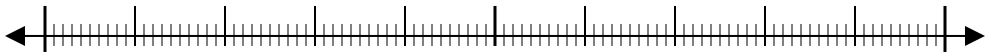

Ex) 4 410

1) 853

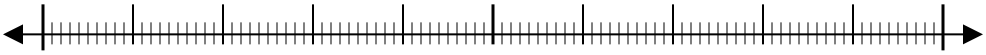

2) 783

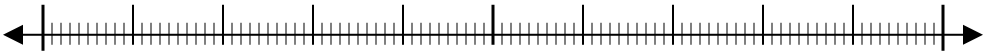

3)

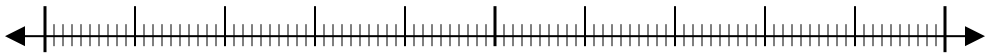

9 697

4)

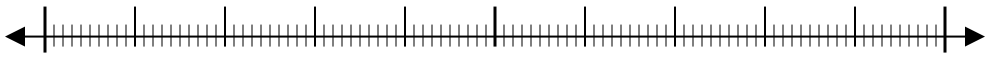

8 980

5) 569

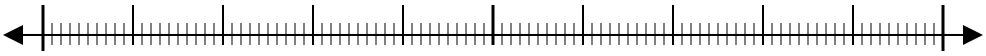

6)

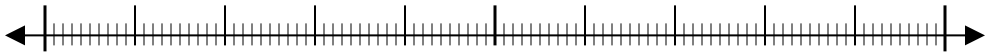

9 924

7)

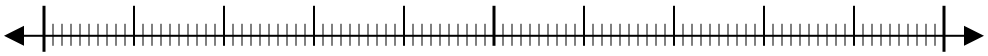

99 310

8)

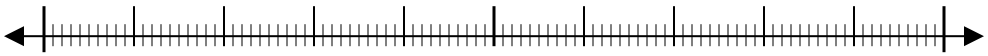

90 005

9)

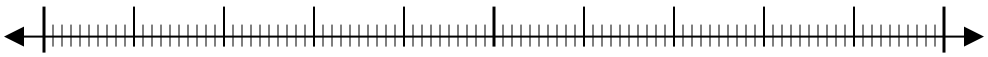

17 192

10)

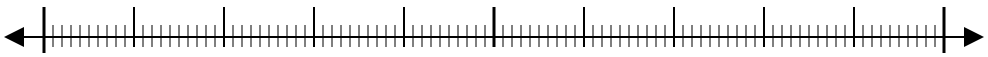

60 453

Réponses

Ex. **4 400**

1. _____
2. _____
3. _____
4. _____
5. _____
6. _____
7. _____
8. _____
9. _____
10. _____

1-10	90	80	70	60	50	40	30	20	10	0

Arrondir au Centième avec une Droite Numérique Nom: **Clé**

Avec les droites numériques arrondir chaque nombre à la centaine la plus proche.

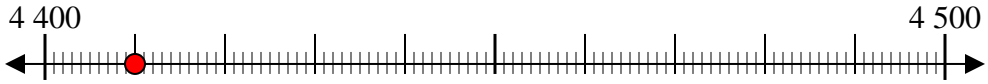

Ex) 4 410

1) 853

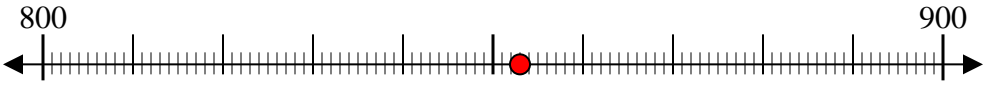

2) 783

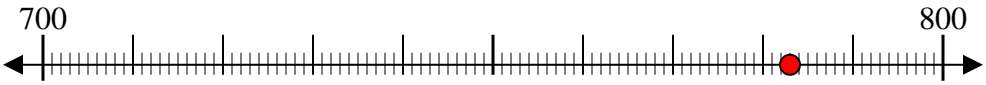

3)

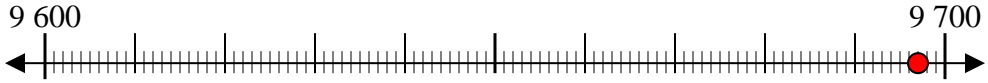

9 697

4)

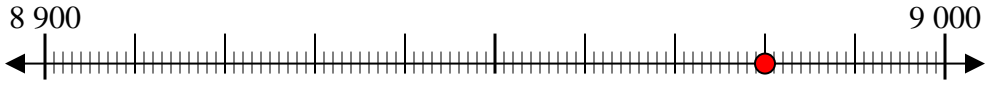

8 980

5) 569

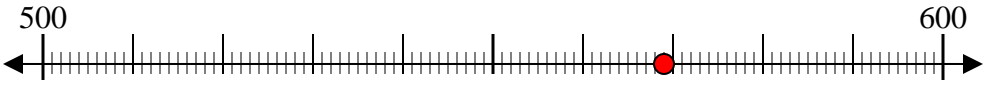

6)

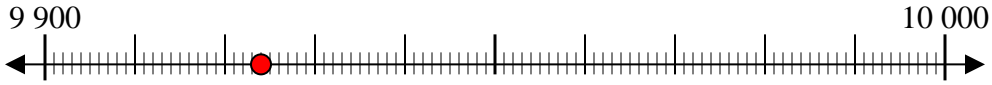

9 924

7)

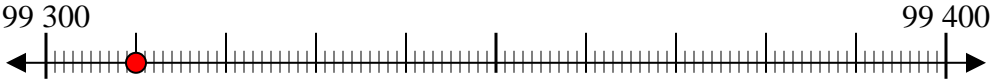

99 310

8)

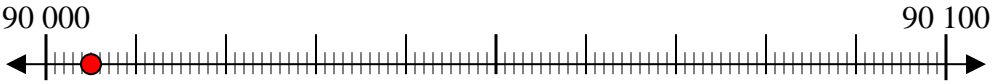

90 005

9)

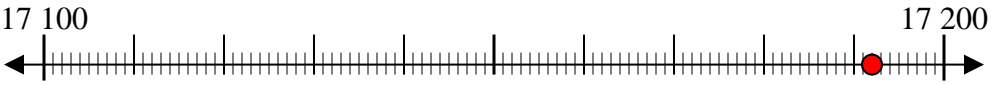

17 192

10)

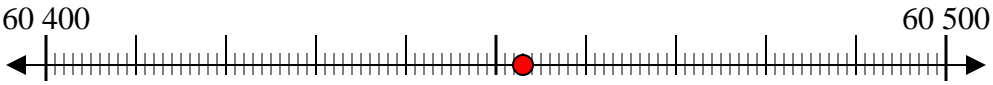

60 453

Réponses

Ex.	4 400
1.	900
2.	800
3.	9 700
4.	9 000
5.	600
6.	9 900
7.	99 300
8.	90 000
9.	17 200
10.	60 500

1-10	90	80	70	60	50	40	30	20	10	0

Arrondir au Centième avec une Droite Numérique Nom:

Avec les droites numériques arrondir chaque nombre à la centaine la plus proche.

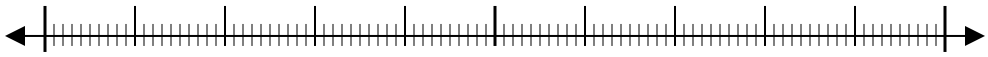

Ex) 1 224

1)

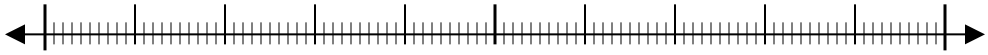

9 937

2)

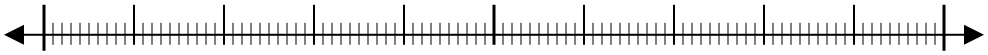

81 895

3) 791

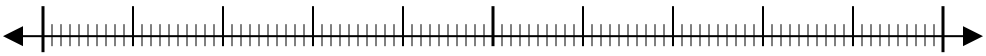

4)

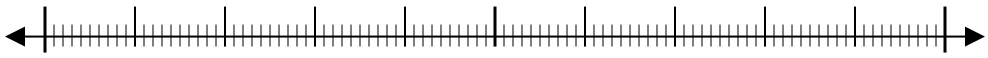

3 821

5) 216

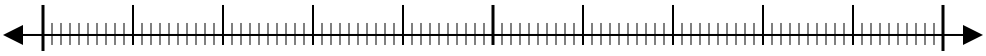

6)

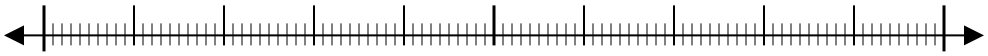

45 078

7)

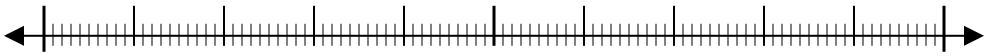

21 436

8)

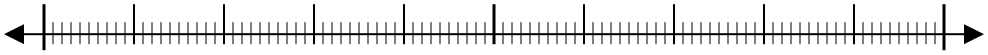

85 063

9) 232

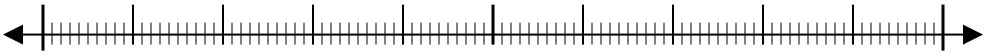

10) 608

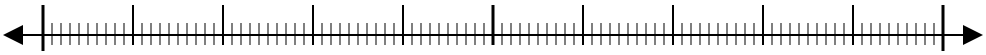

Réponses

Ex. **1 200**

1. _____
2. _____
3. _____
4. _____
5. _____
6. _____
7. _____
8. _____
9. _____
10. _____

1-10	90	80	70	60	50	40	30	20	10	0

Arrondir au Centième avec une Droite Numérique Nom: **Clé**

Avec les droites numériques arrondir chaque nombre à la centaine la plus proche.

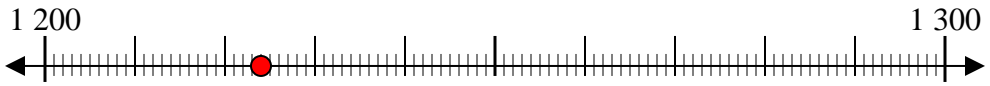

Ex) 1 224

1)

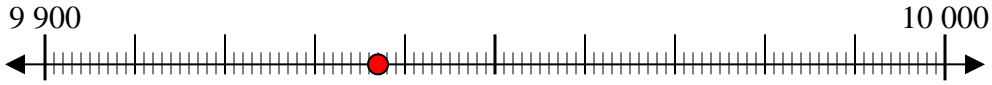

9 937

2)

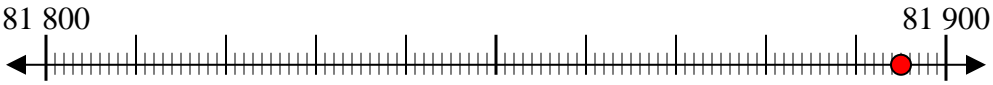

81 895

3) 791

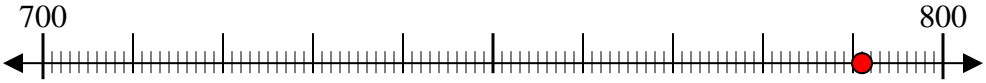

4)

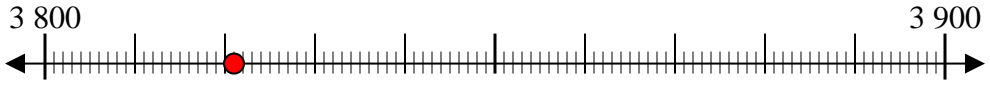

3 821

5) 216

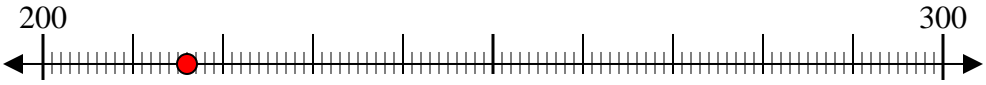

6)

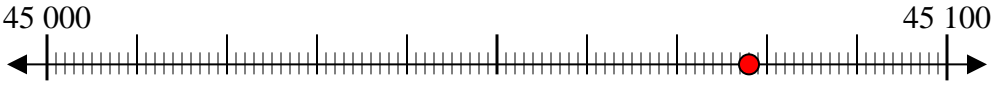

45 078

7)

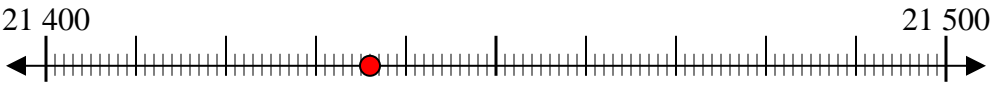

21 436

8)

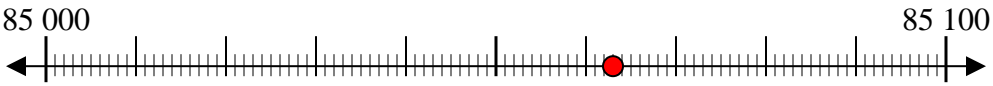

85 063

9) 232

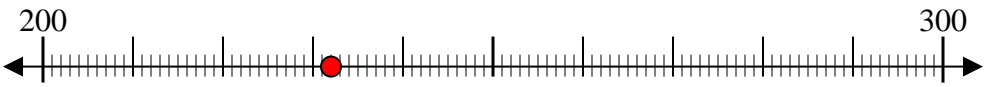

10) 608

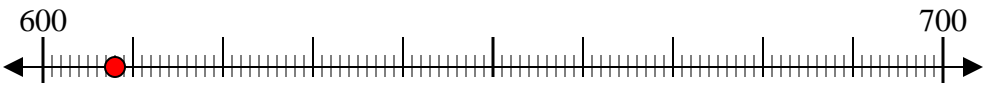

Réponses

Ex.	1 200
1.	9 900
2.	81 900
3.	800
4.	3 800
5.	200
6.	45 100
7.	21 400
8.	85 100
9.	200
10.	600

1-10	90	80	70	60	50	40	30	20	10	0

Arrondir au Centième avec une Droite Numérique Nom:

Avec les droites numériques arrondir chaque nombre à la centaine la plus proche.

Ex) 25 932

1) 28 551

2) 854

3) 831

4) 274

5) 12 793

6) 5 558

7) 5 688

8) 134

9) 9 335

10) 36 045

Réponses

Ex. **25 900**

1. _____

2. _____

3. _____

4. _____

5. _____

6. _____

7. _____

8. _____

9. _____

10. _____

1-10	90	80	70	60	50	40	30	20	10	0

Arrondir au Centième avec une Droite Numérique Nom: **Clé**

Avec les droites numériques arrondir chaque nombre à la centaine la plus proche.

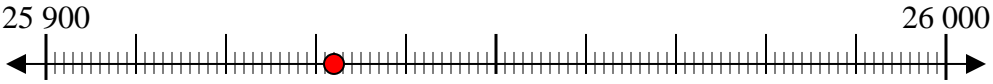

Ex) 25 932

1)

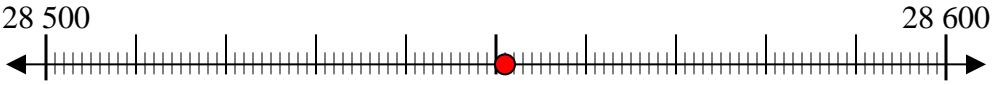

28 551

2) 854

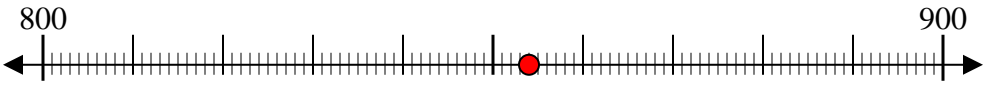

3) 831

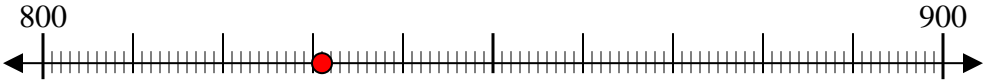

4) 274

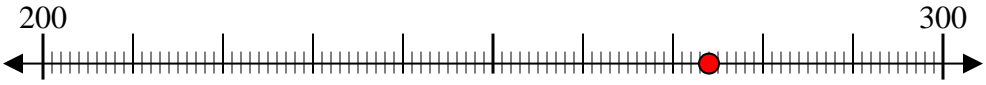

5)

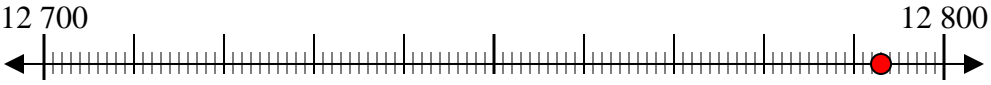

12 793

6)

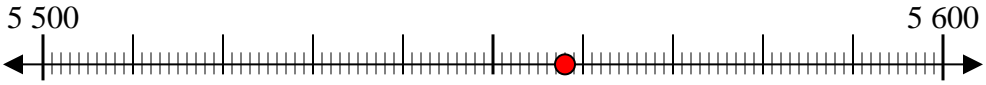

5 558

7)

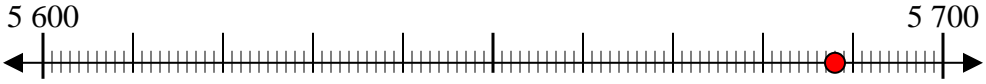

5 688

8) 134

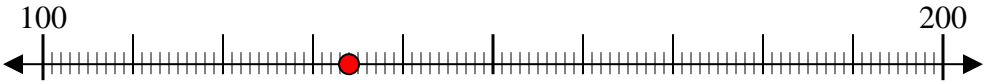

9)

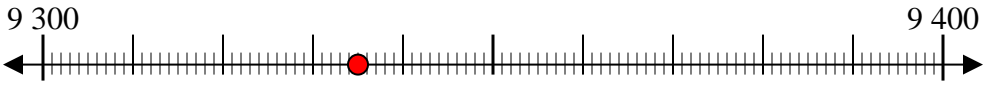

9 335

10)

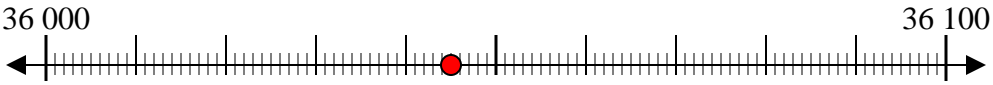

36 045

Réponses

Ex.	25 900
1.	28 600
2.	900
3.	800
4.	300
5.	12 800
6.	5 600
7.	5 700
8.	100
9.	9 300
10.	36 000

1-10	90	80	70	60	50	40	30	20	10	0

Arrondir au Centième avec une Droite Numérique

Nom:

Avec les droites numériques arrondir chaque nombre à la centaine la plus proche.

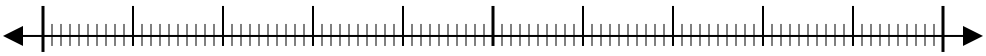

Ex) 803

1) 589

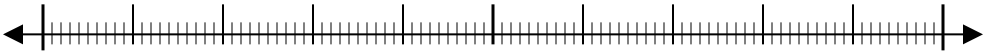

2)

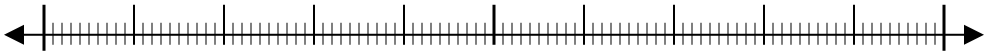

35 102

3)

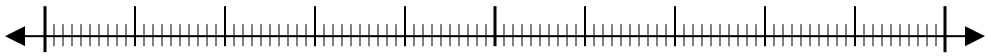

6 126

4)

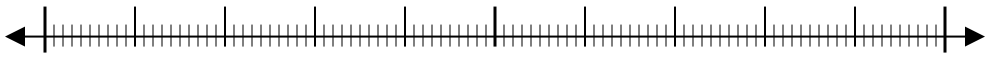

5 531

5)

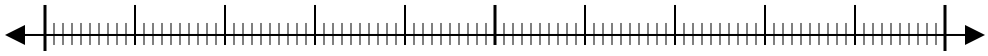

5 313

6) 951

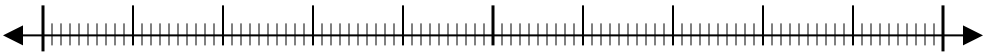

7)

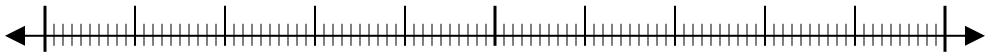

8 816

8) 152

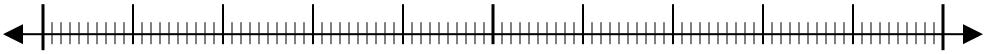

9)

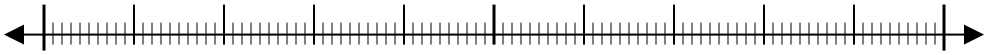

62 481

10)

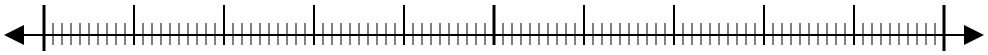

59 409

Réponses

Ex. 800

1. _____
2. _____
3. _____
4. _____
5. _____
6. _____
7. _____
8. _____
9. _____
10. _____

1-10	90	80	70	60	50	40	30	20	10	0

Arrondir au Centième avec une Droite Numérique Nom: **Clé**

Avec les droites numériques arrondir chaque nombre à la centaine la plus proche.

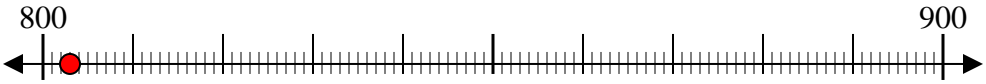

Ex) 803

1) 589

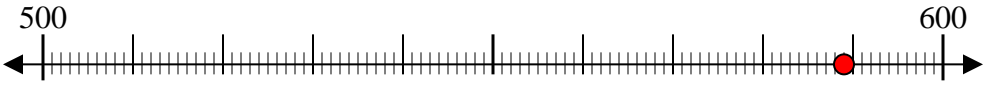

2)

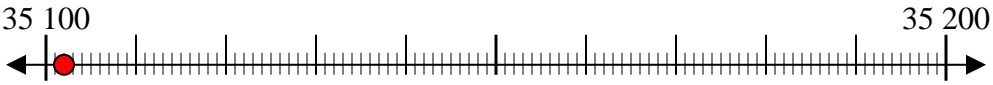

35 102

3)

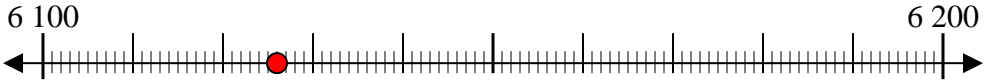

6 126

4)

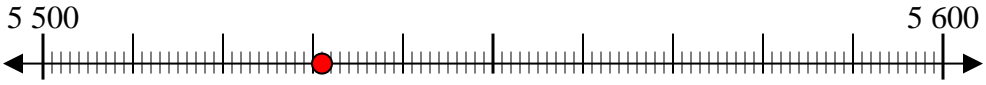

5 531

5)

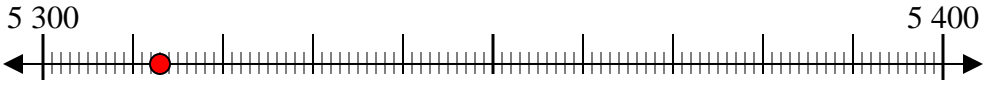

5 313

6) 951

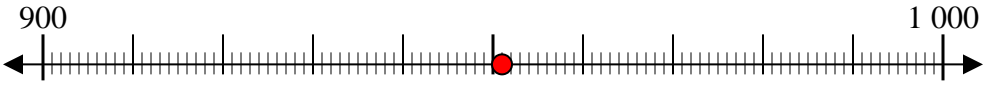

7)

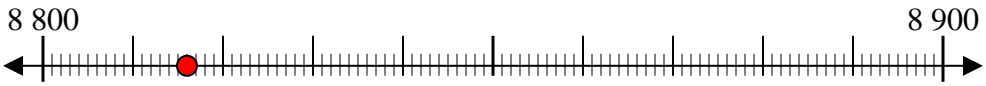

8 816

8) 152

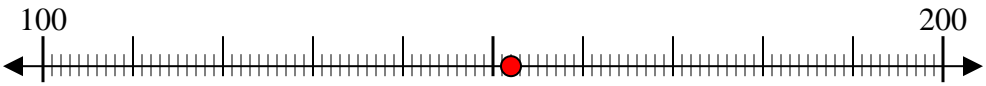

9)

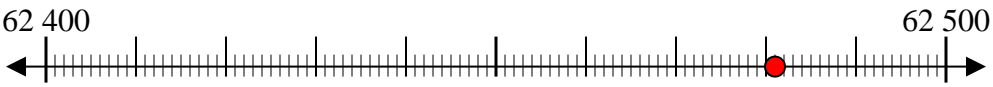

62 481

10)

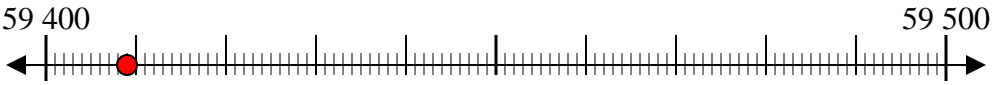

59 409

Réponses

Ex.	800
1.	600
2.	35 100
3.	6 100
4.	5 500
5.	5 300
6.	1 000
7.	8 800
8.	200
9.	62 500
10.	59 400

1-10	90	80	70	60	50	40	30	20	10	0

Arrondir au Centième avec une Droite Numérique Nom:

Avec les droites numériques arrondir chaque nombre à la centaine la plus proche.

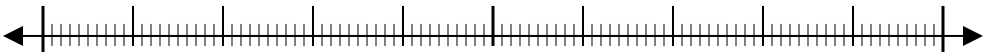

Ex) 842

1) 777

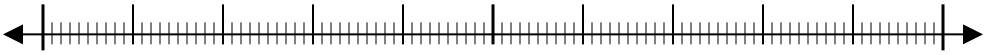

2) 395

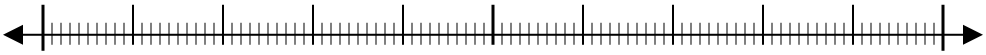

3) 856

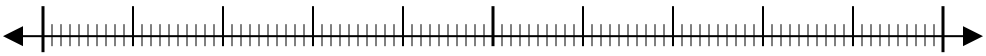

4)

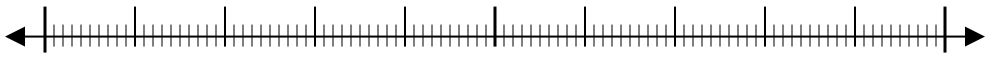

7 693

5)

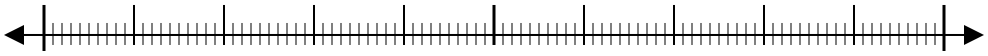

22 440

6)

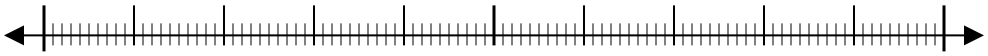

52 709

7)

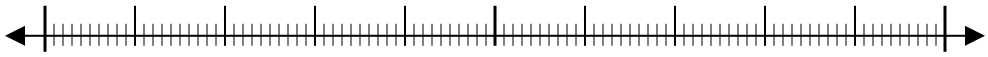

5 550

8)

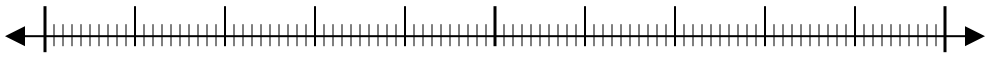

6 348

9)

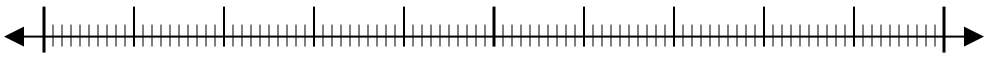

76 807

10)

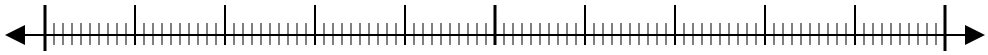

1 323

Réponses

Ex. **800**

1. _____
2. _____
3. _____
4. _____
5. _____
6. _____
7. _____
8. _____
9. _____
10. _____

1-10	90	80	70	60	50	40	30	20	10	0

Arrondir au Centième avec une Droite Numérique Nom: **Clé**

Avec les droites numériques arrondir chaque nombre à la centaine la plus proche.

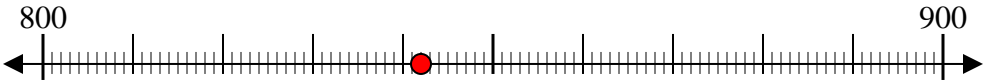

Ex) 842

1) 777

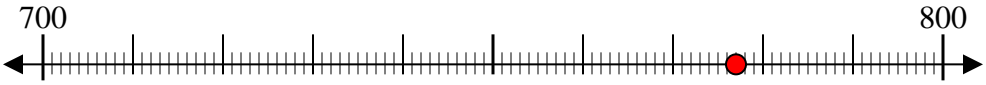

2) 395

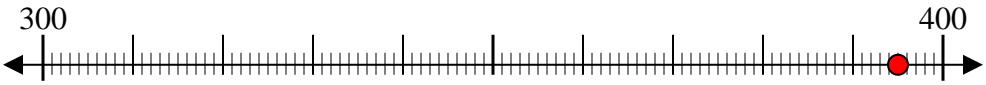

3) 856

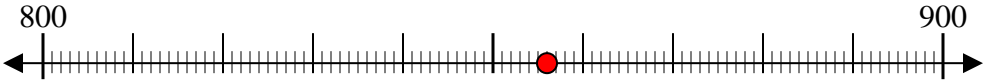

4)

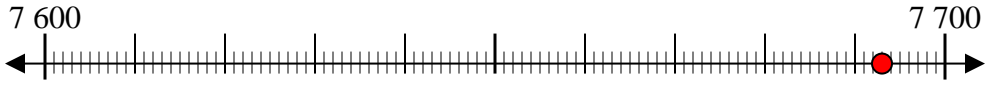

7 693

5)

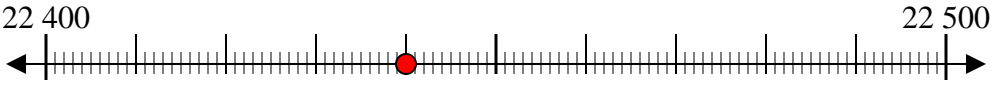

22 440

6)

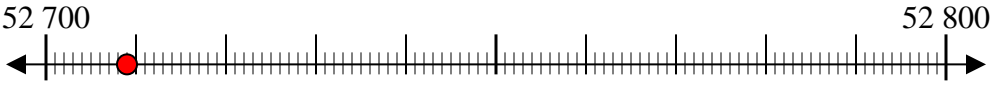

52 709

7)

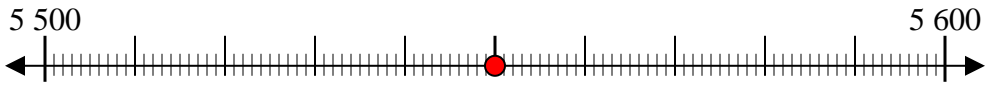

5 550

8)

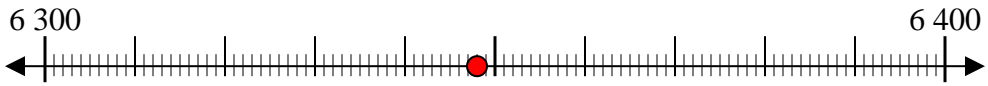

6 348

9)

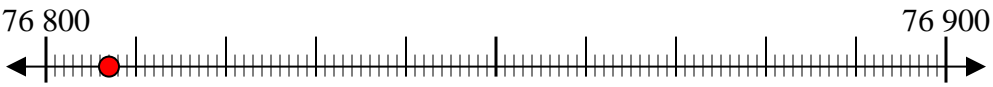

76 807

10)

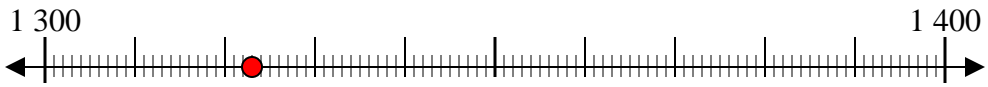

1 323

Réponses

Ex.	800
1.	800
2.	400
3.	900
4.	7 700
5.	22 400
6.	52 700
7.	5 600
8.	6 300
9.	76 800
10.	1 300

1-10	90	80	70	60	50	40	30	20	10	0

Arrondir au Centième avec une Droite Numérique

Nom:

Avec les droites numériques arrondir chaque nombre à la centaine la plus proche.

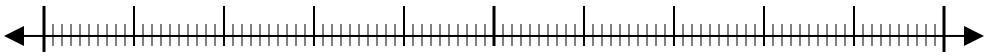

Ex) 22 128

1)

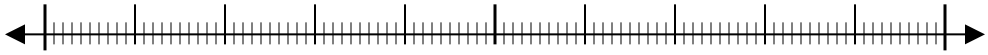

7 798

2)

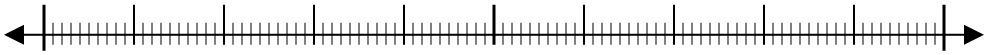

73 791

3)

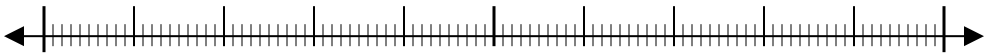

48 807

4)

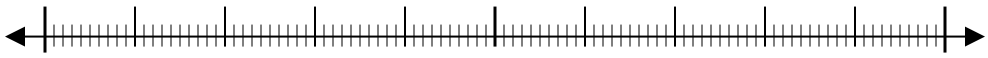

1 381

5) 746

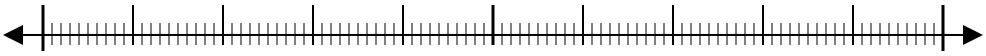

6) 140

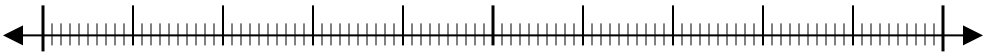

7) 904

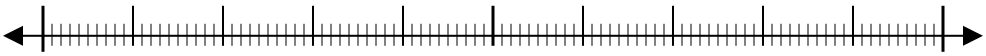

8)

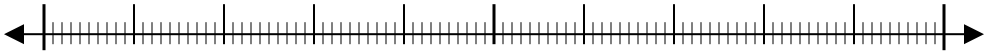

93 445

9)

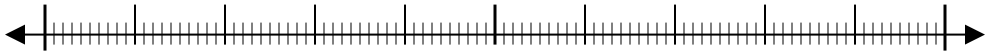

4 176

10) 369

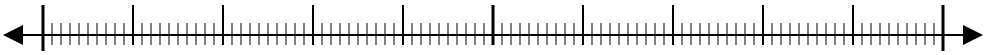

Réponses

Ex. **22 100**

1. _____
2. _____
3. _____
4. _____
5. _____
6. _____
7. _____
8. _____
9. _____
10. _____

1-10	90	80	70	60	50	40	30	20	10	0

Arrondir au Centième avec une Droite Numérique Nom: **Clé**

Avec les droites numériques arrondir chaque nombre à la centaine la plus proche.

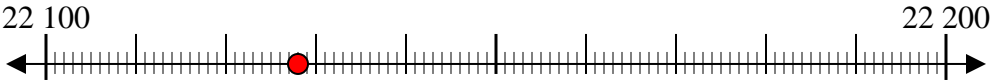

Ex) 22 128

1)

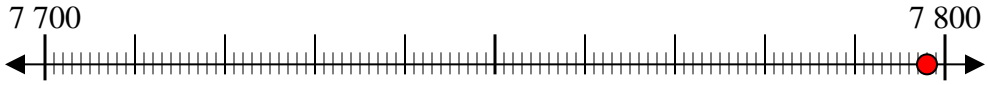

7 798

2)

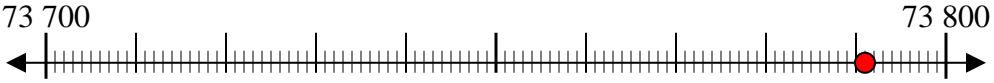

73 791

3)

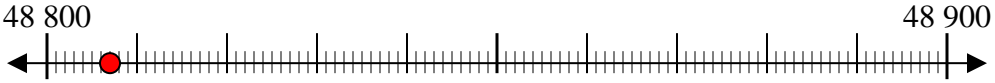

48 807

4)

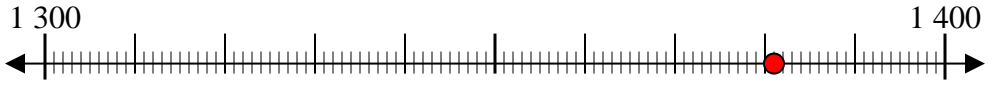

1 381

5) 746

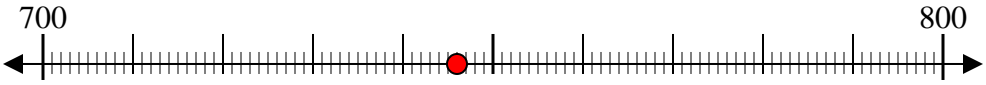

6) 140

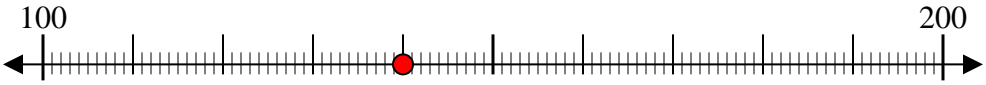

7) 904

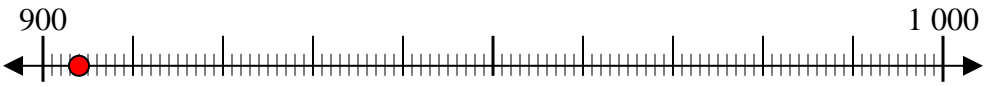

8)

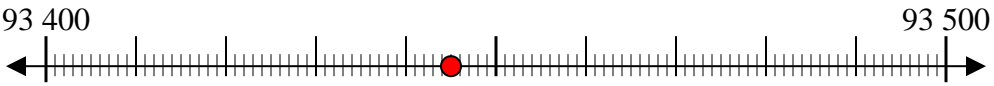

93 445

9)

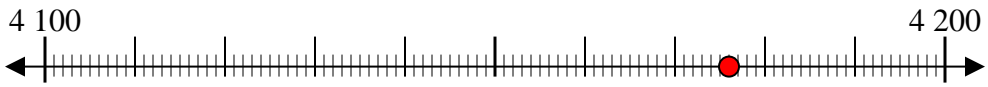

4 176

10) 369

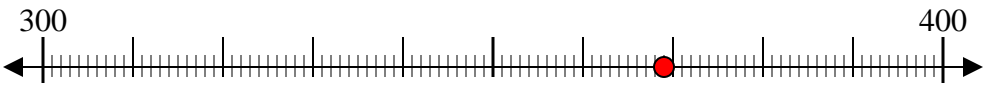

Réponses

Ex.	22 100
1.	7 800
2.	73 800
3.	48 800
4.	1 400
5.	700
6.	100
7.	900
8.	93 400
9.	4 200
10.	400

1-10	90	80	70	60	50	40	30	20	10	0

Arrondir au Centième avec une Droite Numérique

Nom:

Avec les droites numériques arrondir chaque nombre à la centaine la plus proche.

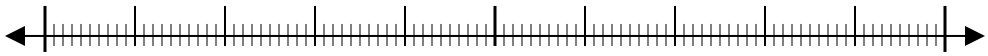

Ex) 4 028

1) 905

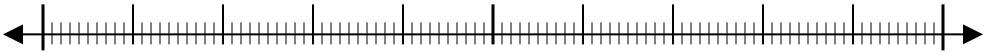

2)

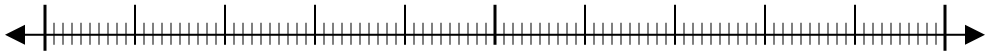

4 915

3) 984

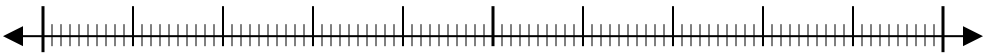

4)

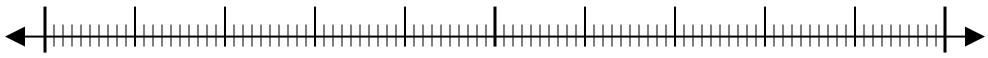

6 410

5)

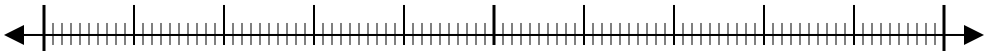

43 902

6)

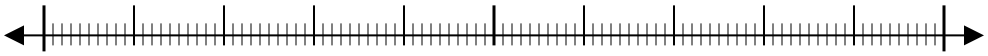

20 088

7)

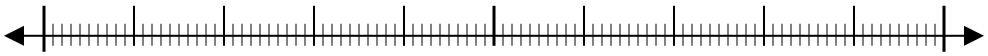

59 370

8) 815

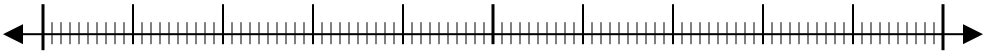

9)

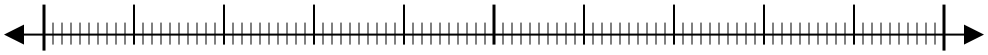

38 901

10)

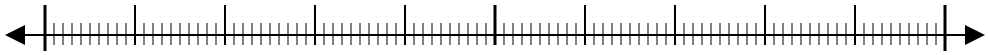

4 908

Réponses

Ex. **4 000**

1. _____
2. _____
3. _____
4. _____
5. _____
6. _____
7. _____
8. _____
9. _____
10. _____

1-10	90	80	70	60	50	40	30	20	10	0

Arrondir au Centième avec une Droite Numérique Nom: **Clé**

Avec les droites numériques arrondir chaque nombre à la centaine la plus proche.

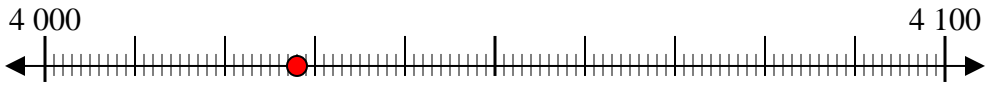

Ex) 4 028

1) 905

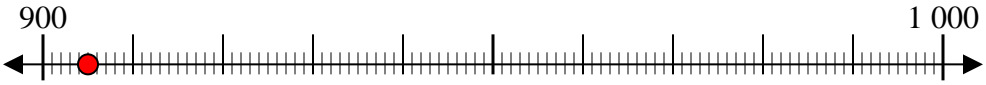

2)

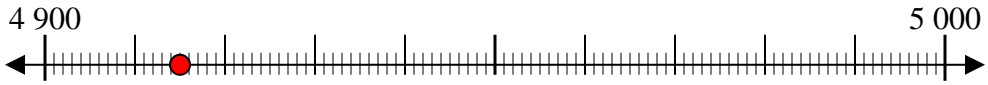

4 915

3) 984

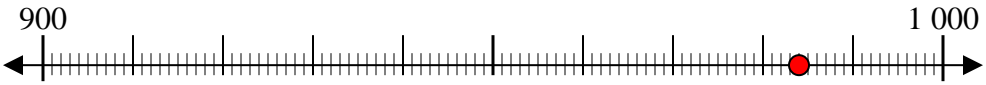

4)

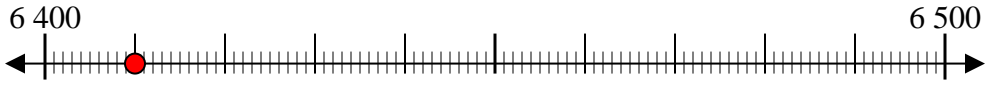

6 410

5)

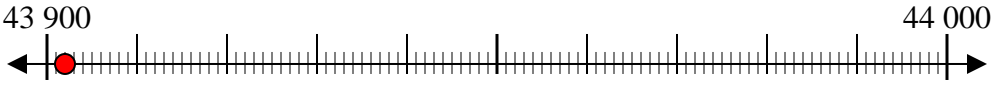

43 902

6)

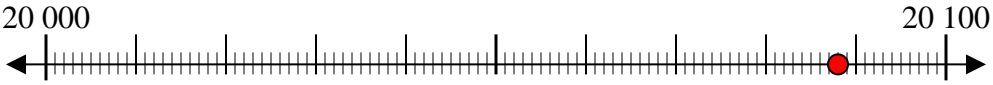

20 088

7)

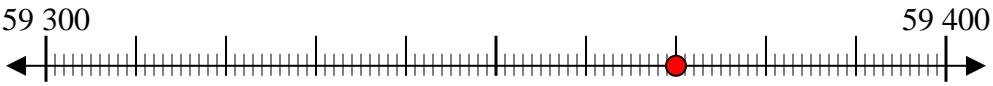

59 370

8) 815

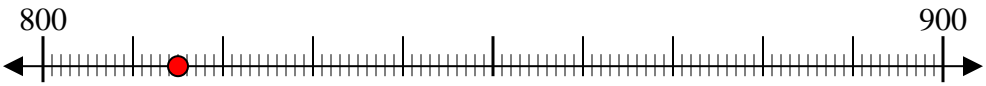

9)

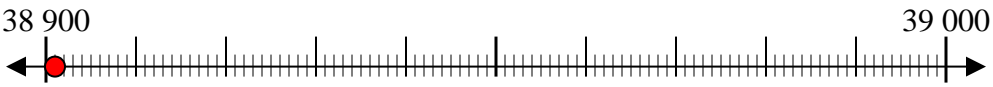

38 901

10)

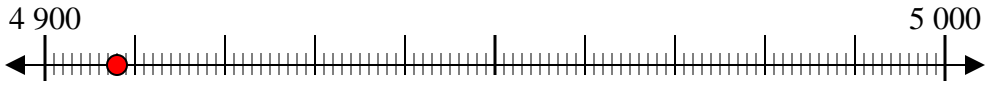

4 908

Réponses

Ex.	4 000
1.	900
2.	4 900
3.	1 000
4.	6 400
5.	43 900
6.	20 100
7.	59 400
8.	800
9.	38 900
10.	4 900

1-10	90	80	70	60	50	40	30	20	10	0