# Arrondir à la Dizaine avec une Droite Numérique

Nom:

**Utilisez la droite numérique associée pour arrondir à la dizaine.**

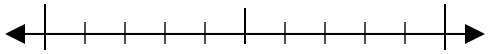

**Ex)** 36

**1)** 68

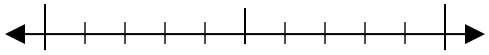

**2)** 71

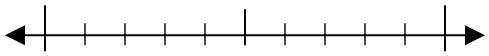

**3)** 52

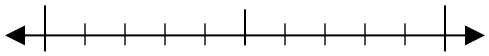

**4)** 324

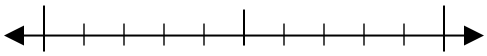

**5)** 123

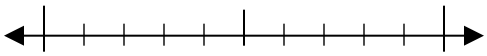

**6)** 937

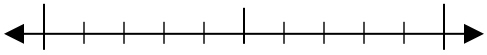

**7)** 221

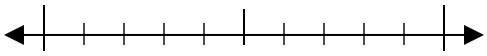

**8)**

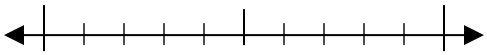

9 895

**9)**

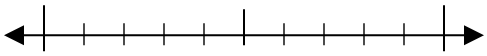

4 063

## Réponses

Ex. **40**

1. _____
2. _____
3. _____
4. _____
5. _____
6. _____
7. _____
8. _____
9. _____



| 1-9 | 89 | 78 | 67 | 56 | 44 | 33 | 22 | 11 | 0 |
|---|---|---|---|---|---|---|---|---|---|

Arrondir à la Dizaine avec une Droite Numérique Nom: **Clé**

**Utilisez la droite numérique associée pour arrondir à la dizaine.**

**Ex)**

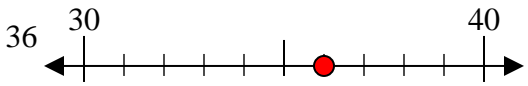


**1)**

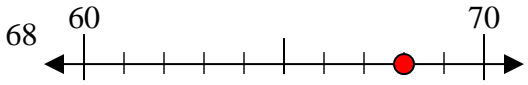


**2)**

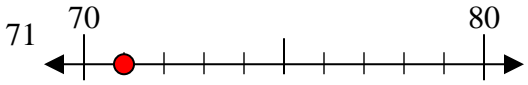


**3)**

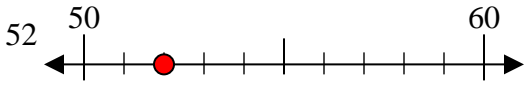


**4)**

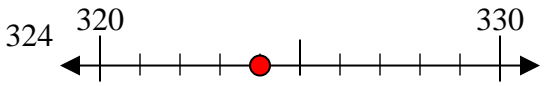


**5)**

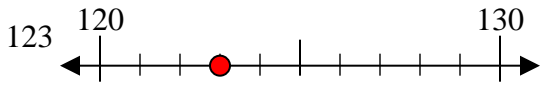


**6)**

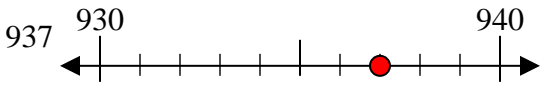


**7)**

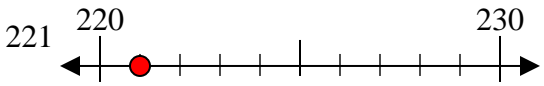


**8)**

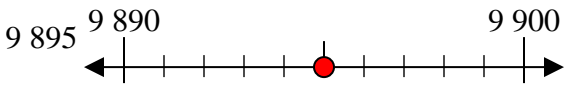


**9)**

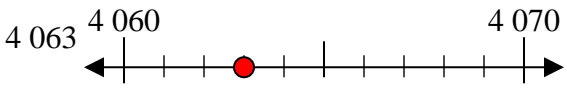


**Réponses**

| | |
|---|---|
| Ex. | 40 |
| 1. | 70 |
| 2. | 70 |
| 3. | 50 |
| 4. | 320 |
| 5. | 120 |
| 6. | 940 |
| 7. | 220 |
| 8. | 9900 |
| 9. | 4060 |



| 1-9 | 89 | 78 | 67 | 56 | 44 | 33 | 22 | 11 | 0 |
|---|---|---|---|---|---|---|---|---|---|