Arrondir à la Dizaine avec une Droite Numérique Nom:

Utilisez la droite numérique associée pour arrondir à la dizaine.

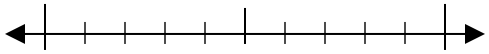

Ex)

51

1)

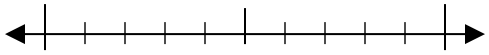

83

2)

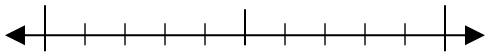

49

3)

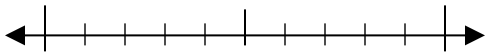

62

4)

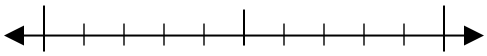

726

5)

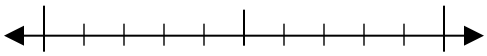

716

6)

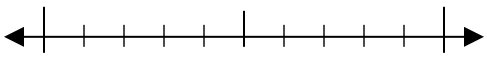

813

7)

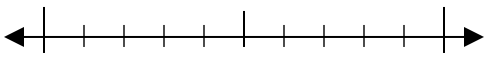

131

8)

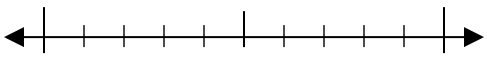

5 409

9)

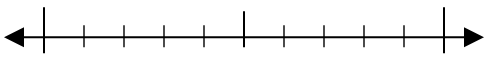

8 102

Réponses

Ex. 50

1. _____

2. _____

3. _____

4. _____

5. _____

6. _____

7. _____

8. _____

9. _____

1-9	89	78	67	56	44	33	22	11	0

Arrondir à la Dizaine avec une Droite Numérique Nom: **Clé**

Utilisez la droite numérique associée pour arrondir à la dizaine.

Ex)

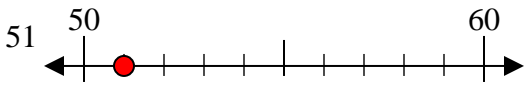

1)

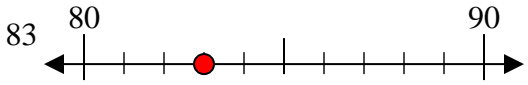

2)

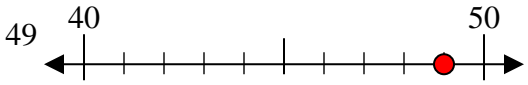

3)

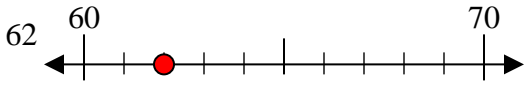

4)

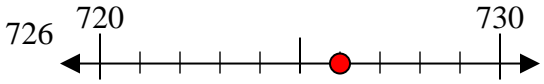

5)

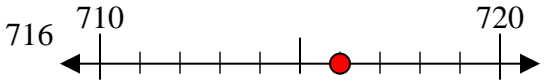

6)

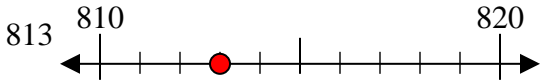

7)

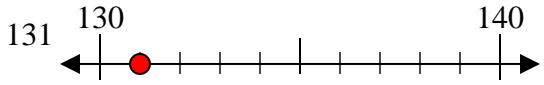

8)

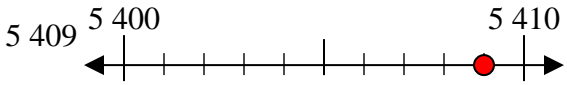

9)

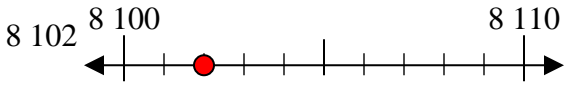

Réponses

Ex.	50
1.	80
2.	50
3.	60
4.	730
5.	720
6.	810
7.	130
8.	5410
9.	8100

1-9	89	78	67	56	44	33	22	11	0