Création d'horloges Nom:

Dessinez l'aiguille des heures et des minutes sur l'horloge pour qu'elle représente l'heure indiquée.

1) 5:30

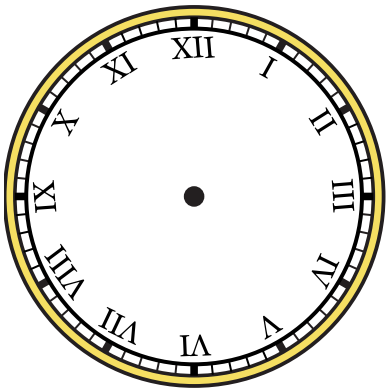

2) 6:00

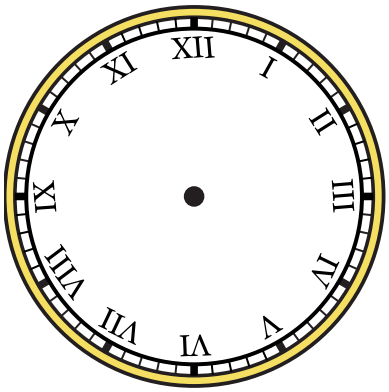

3) 9:00

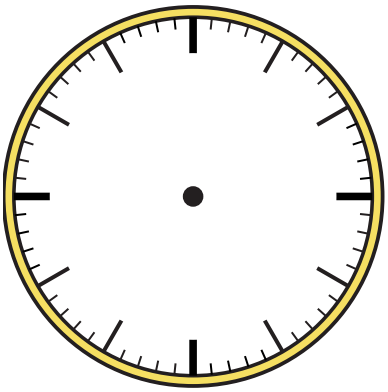

4) 1:15

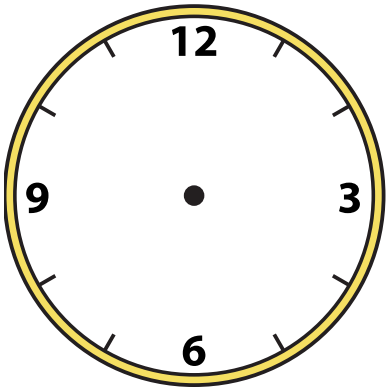

5)

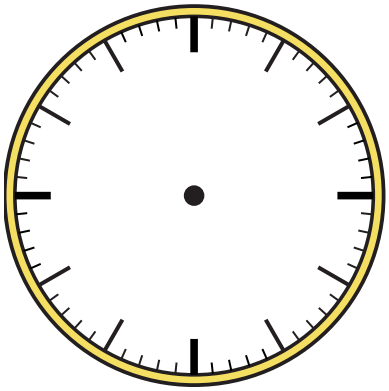

11:45

6) 2:30

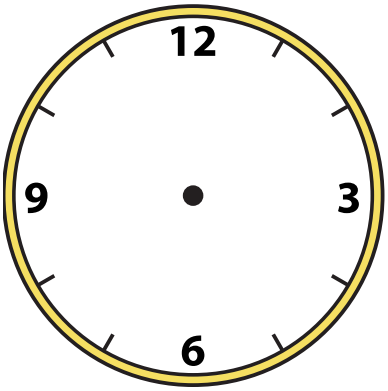

7)

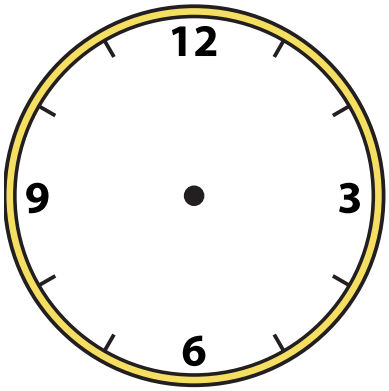

10:15

8) 6:30

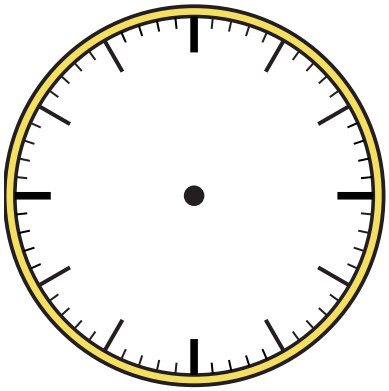

9) 2:00

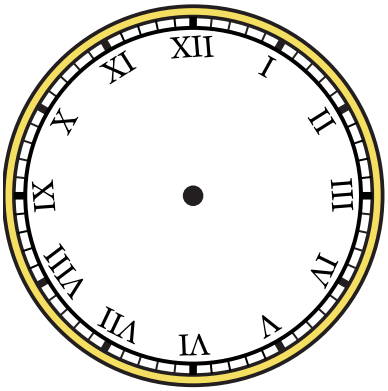

Création d'horloges Nom: **Clé**

Dessinez l'aiguille des heures et des minutes sur l'horloge pour qu'elle représente l'heure indiquée.

1) 5:30

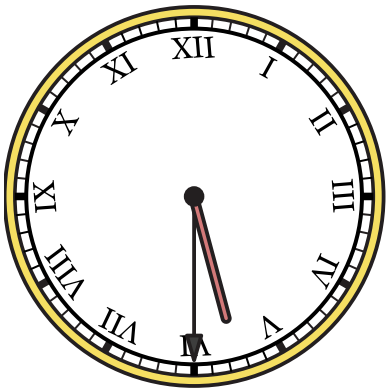

2) 6:00

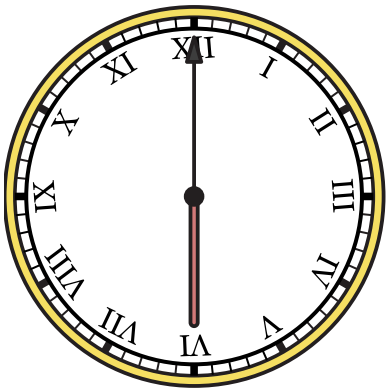

3) 9:00

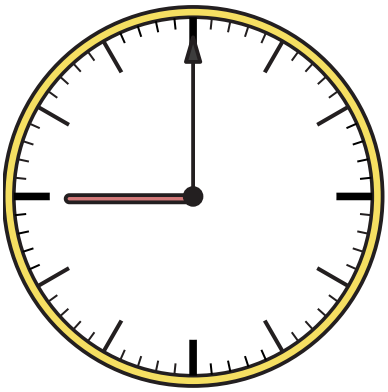

4) 1:15

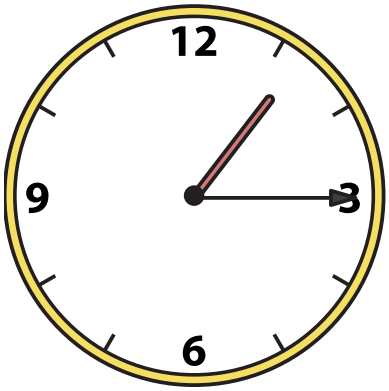

5)

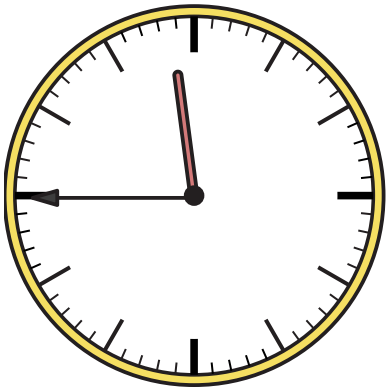

11:45

6) 2:30

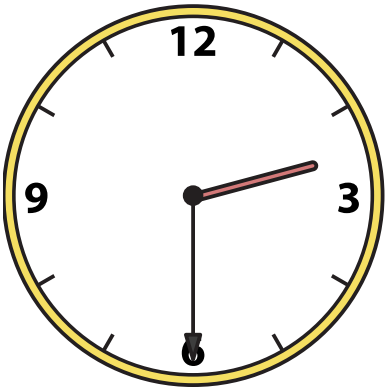

7)

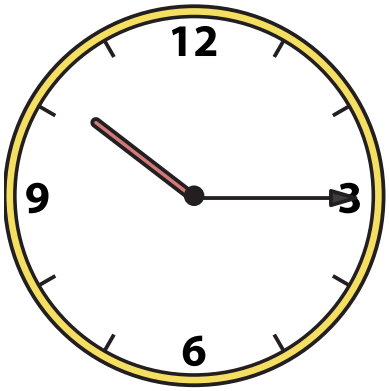

10:15

8) 6:30

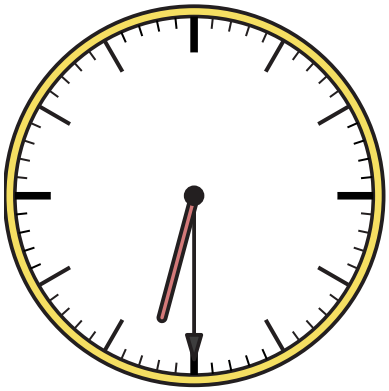

9) 2:00

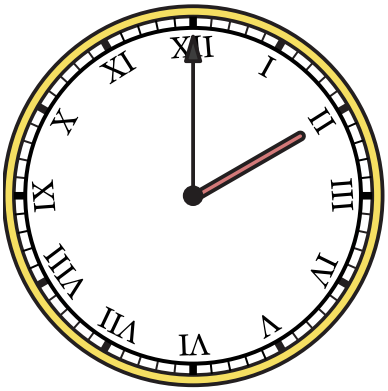