Création d'horloges Nom:

Dessinez l'aiguille des heures et des minutes sur l'horloge pour qu'elle représente l'heure indiquée.

1) 9:45

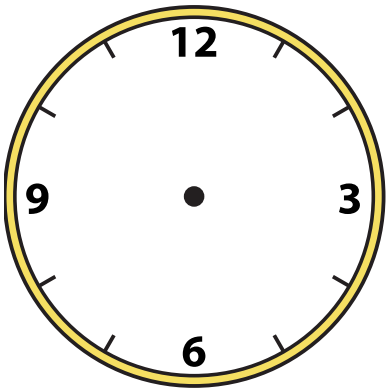

2) 6:45

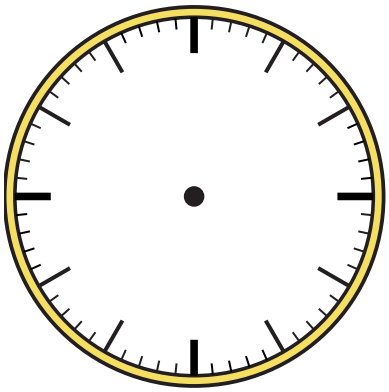

3) 4:15

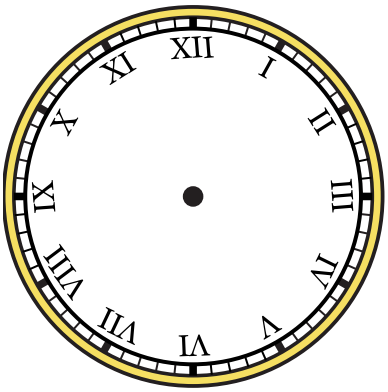

4) 5:15

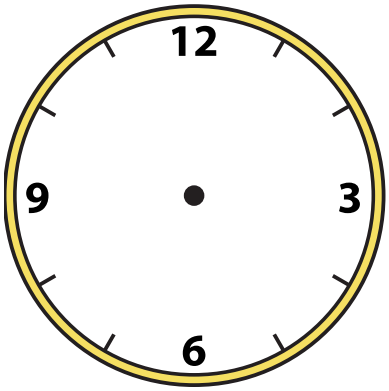

5) 6:15

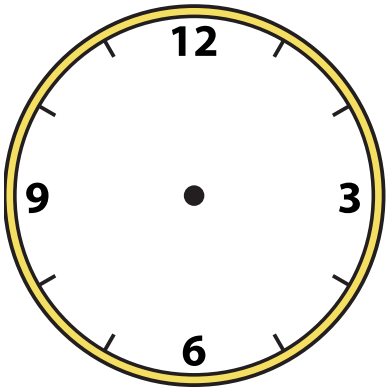

6) 5:30

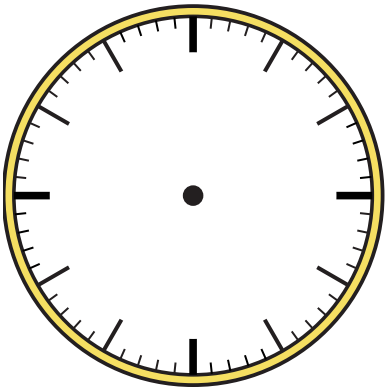

7) 4:00

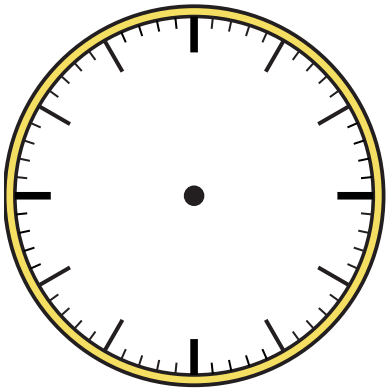

8) 9:30

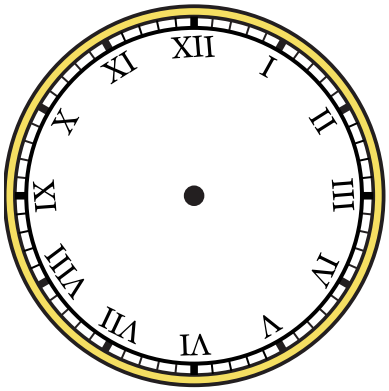

9) 5:00

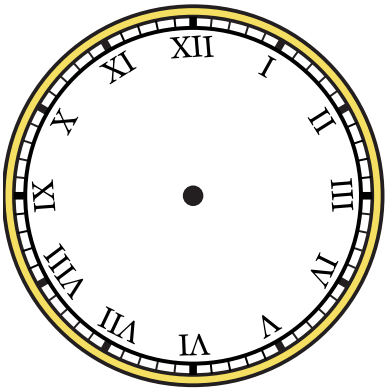

Création d'horloges Nom: **Clé**

Dessinez l'aiguille des heures et des minutes sur l'horloge pour qu'elle représente l'heure indiquée.

1) 9:45

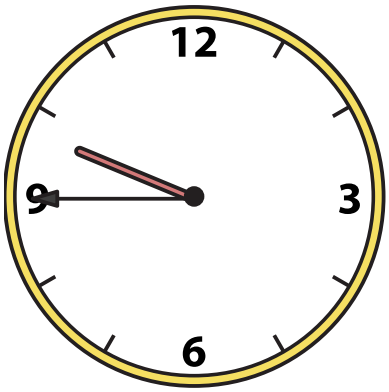

2) 6:45

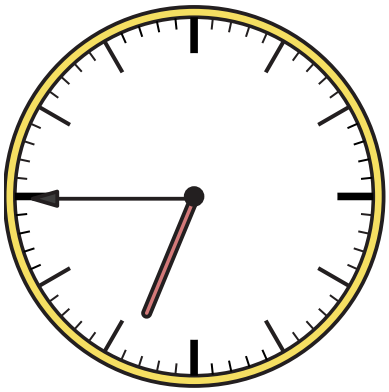

3) 4:15

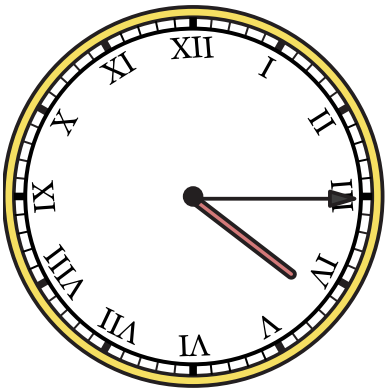

4) 5:15

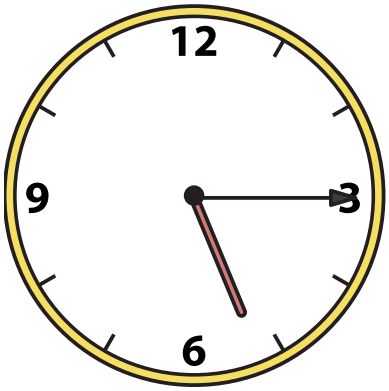

5) 6:15

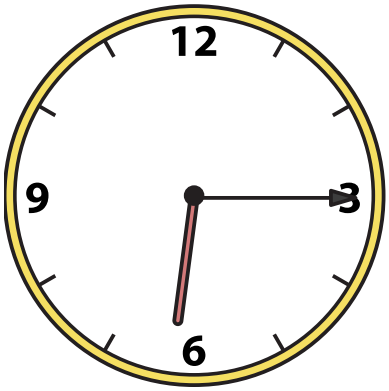

6) 5:30

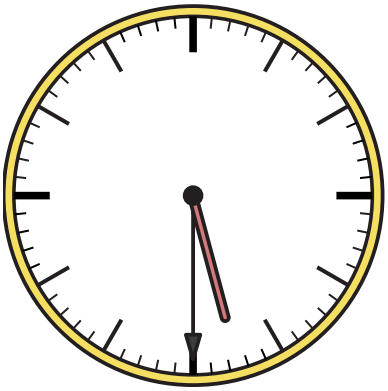

7) 4:00

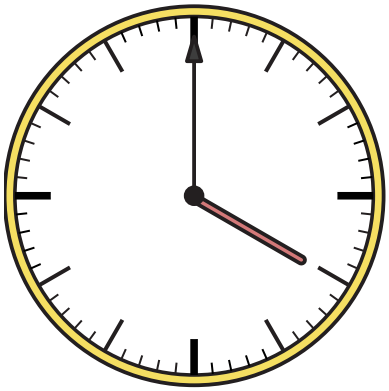

8) 9:30

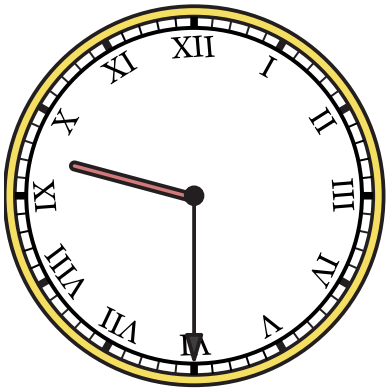

9) 5:00

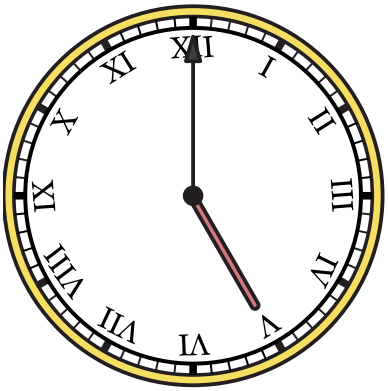