Création d'horloges Nom:

Dessinez l'aiguille des heures et des minutes sur l'horloge pour qu'elle représente l'heure indiquée.

1) 1:07

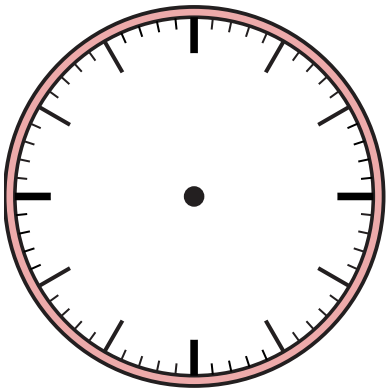

2) 2:13

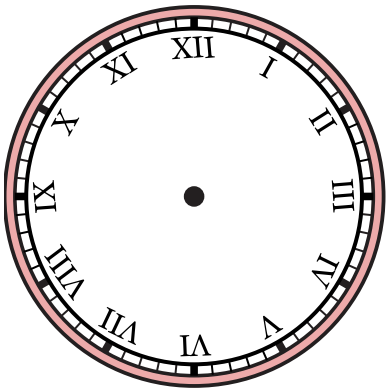

3) 1:34

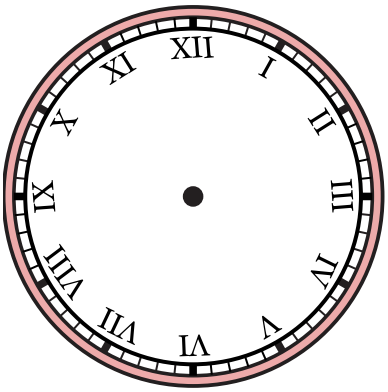

4) 3:15

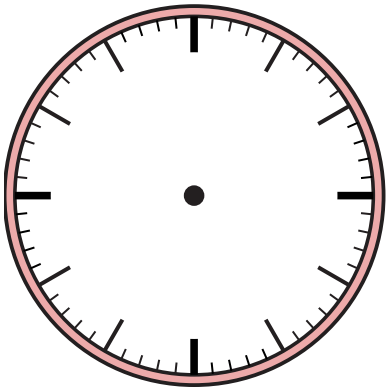

5) 1:19

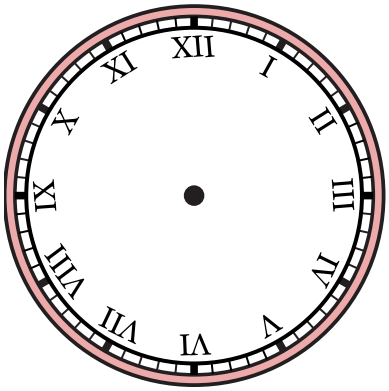

6) 4:48

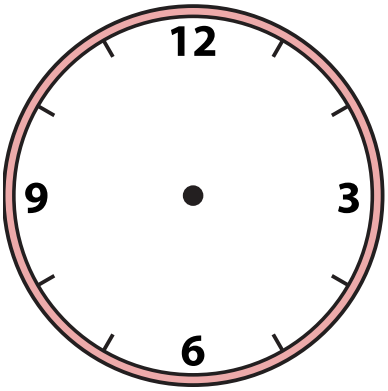

7) 7:19

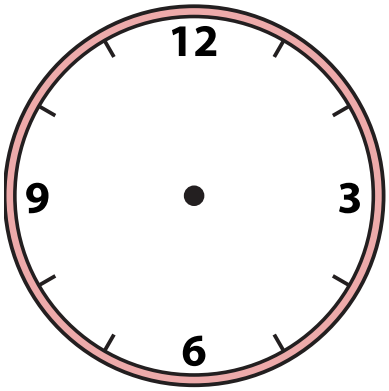

8) 5:58

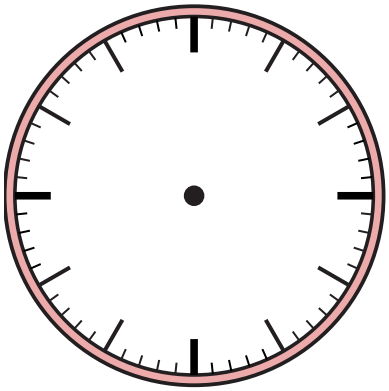

9) 7:28

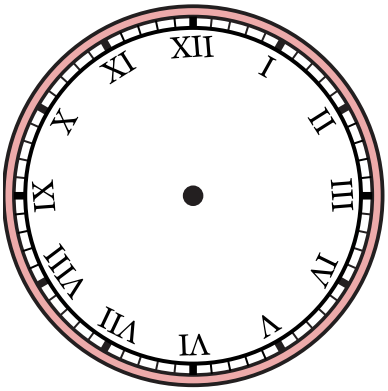

Création d'horloges Nom: **Clé**

Dessinez l'aiguille des heures et des minutes sur l'horloge pour qu'elle représente l'heure indiquée.

1) 1:07

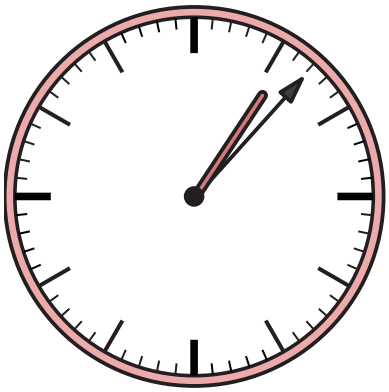

2) 2:13

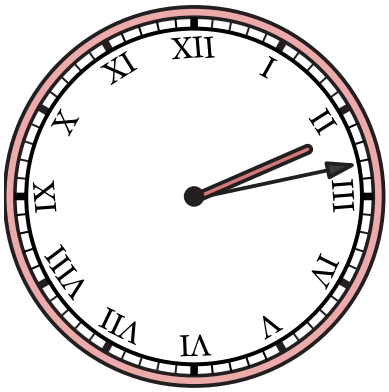

3) 1:34

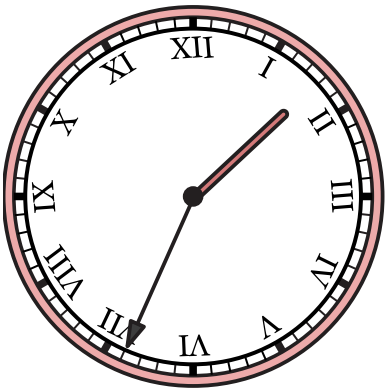

4) 3:15

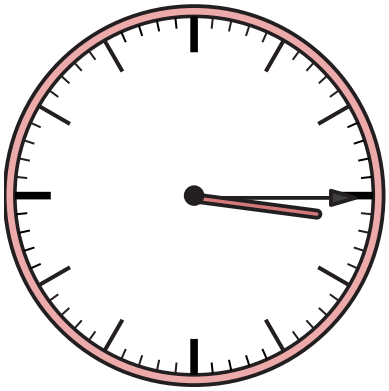

5) 1:19

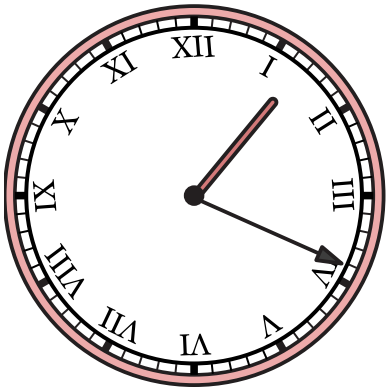

6) 4:48

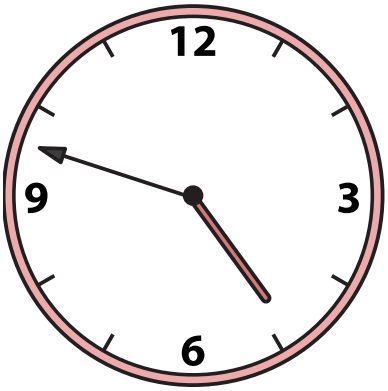

7) 7:19

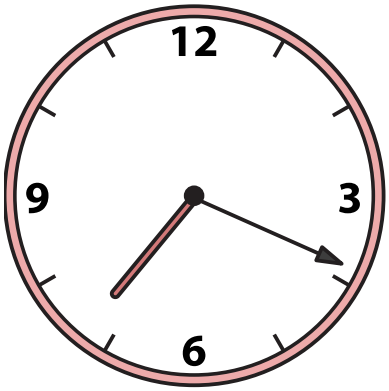

8) 5:58

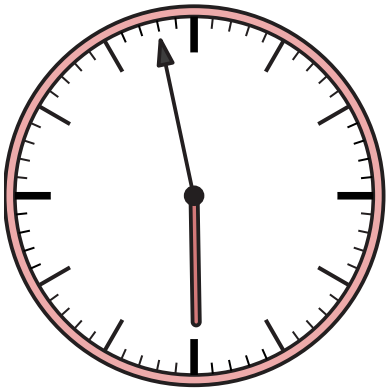

9) 7:28

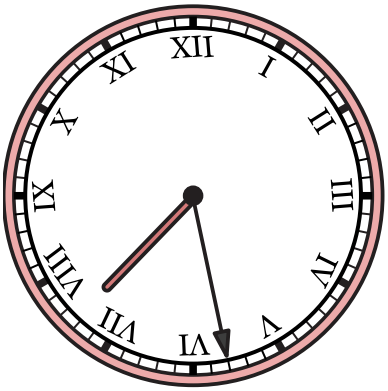

1-9	89	78	67	56	44	33	22	11	0