Création d'horloges Nom:

Dessinez l'aiguille des heures et des minutes sur l'horloge pour qu'elle représente l'heure indiquée.

1)

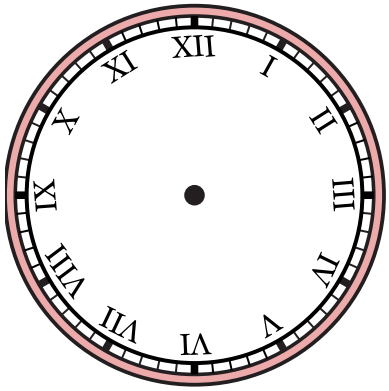

10:21

2) 1:48

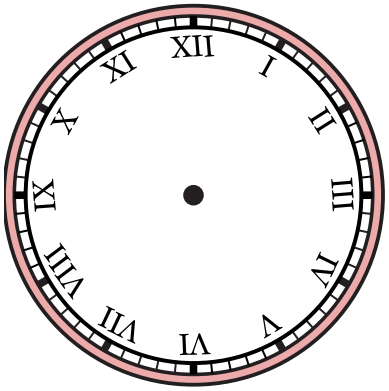

3) 6:36

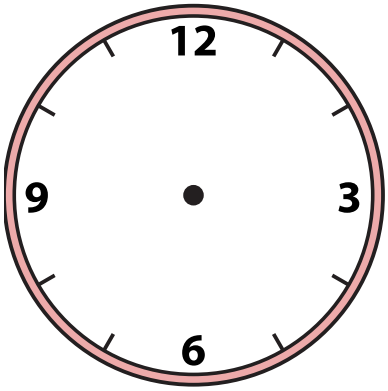

4) 5:25

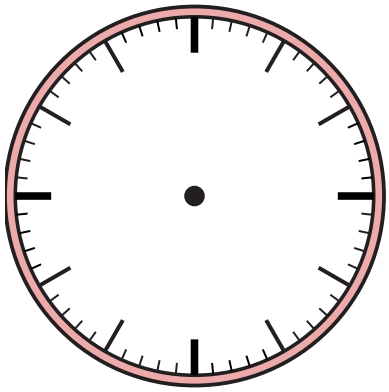

5) 7:48

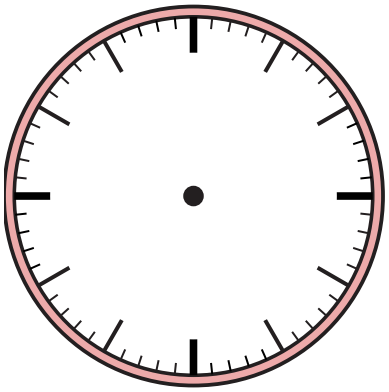

6)

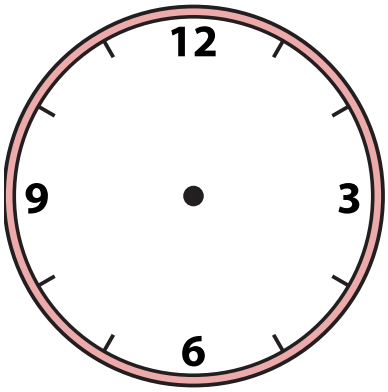

10:14

7)

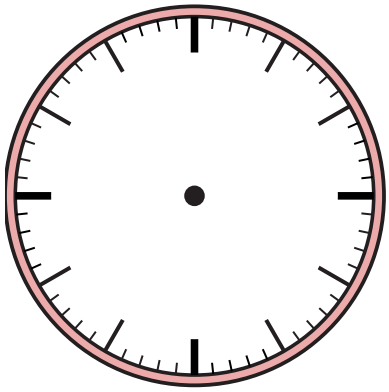

10:27

8)

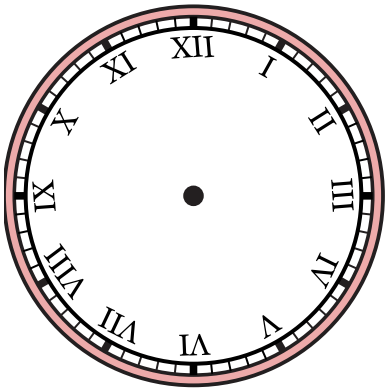

12:51

9) 9:10

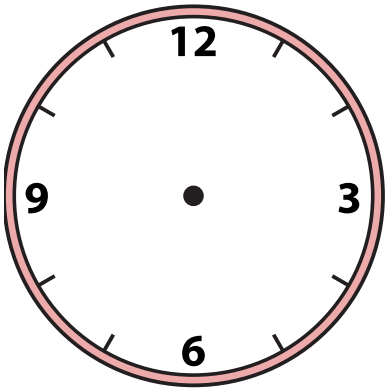

1-9	89	78	67	56	44	33	22	11	0

Création d'horloges Nom: **Clé**

Dessinez l'aiguille des heures et des minutes sur l'horloge pour qu'elle représente l'heure indiquée.

1)

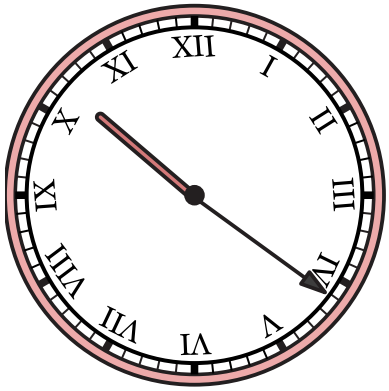

10:21

2) 1:48

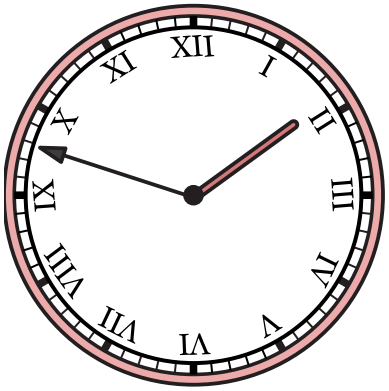

3) 6:36

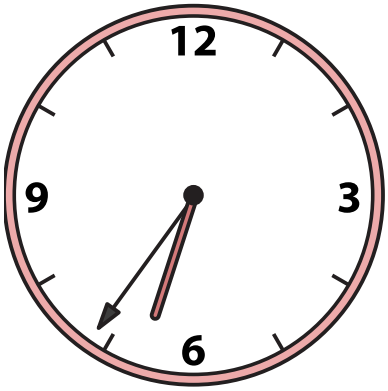

4) 5:25

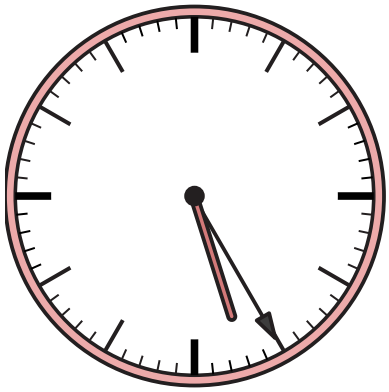

5) 7:48

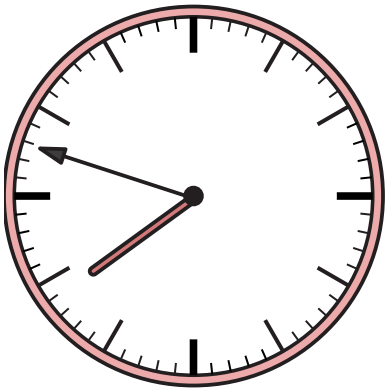

6)

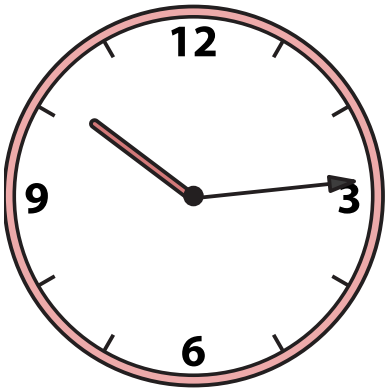

10:14

7)

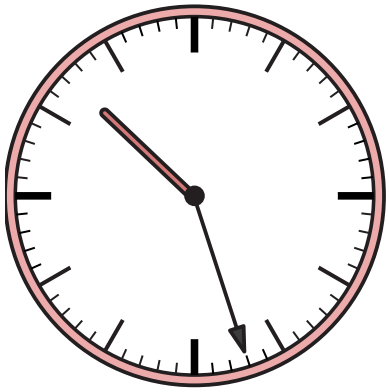

10:27

8)

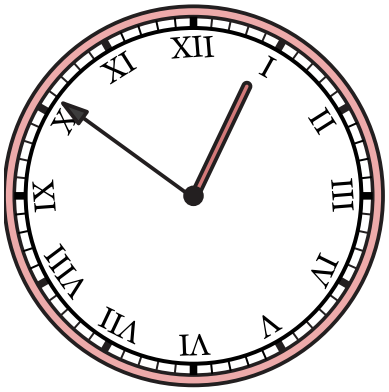

12:51

9) 9:10

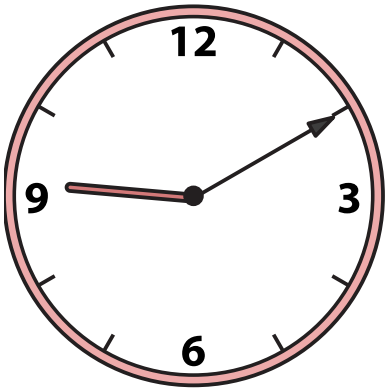

1-9	89	78	67	56	44	33	22	11	0