Création d'horloges Nom:

Dessinez l'aiguille des heures et des minutes sur l'horloge pour qu'elle représente l'heure indiquée.

1) 3:30

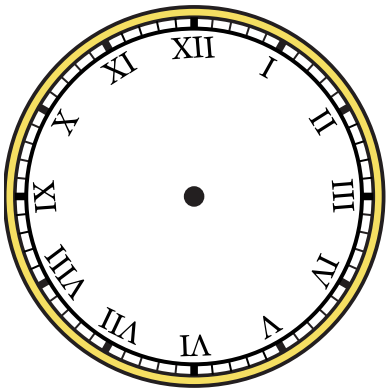

2) 6:25

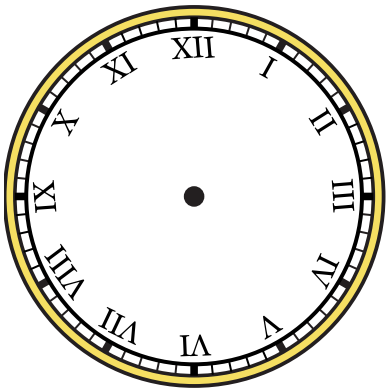

3) 9:45

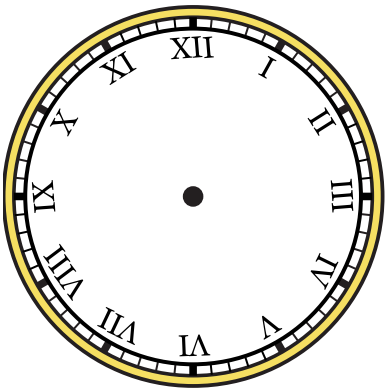

4) 4:20

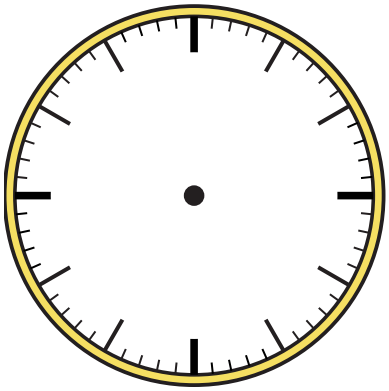

5) 1:00

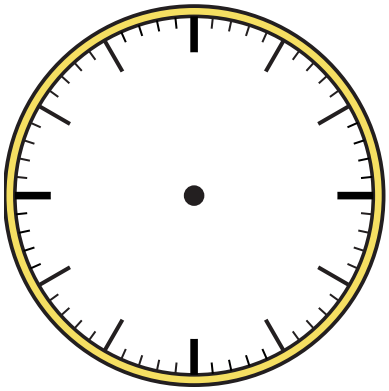

6) 6:05

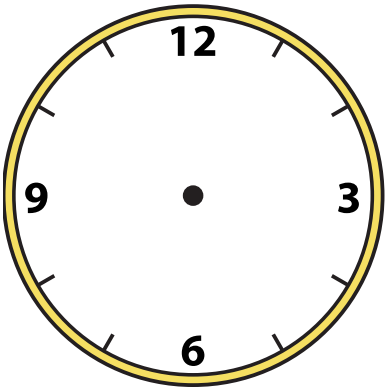

7) 1:10

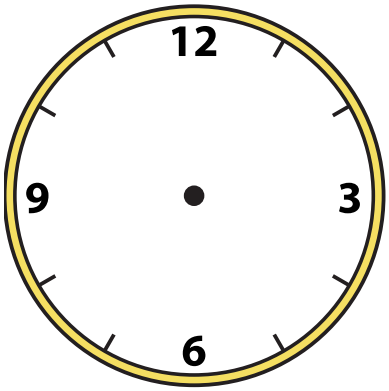

8) 5:10

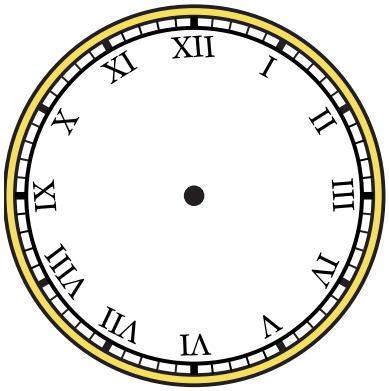

9) 7:20

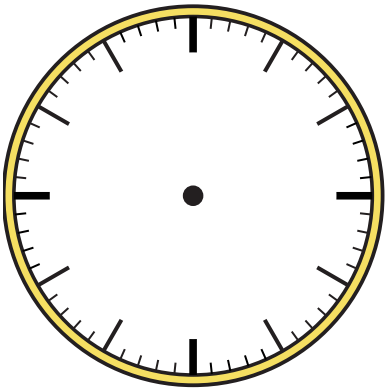

1-9	89	78	67	56	44	33	22	11	0

Création d'horloges Nom: **Clé**

Dessinez l'aiguille des heures et des minutes sur l'horloge pour qu'elle représente l'heure indiquée.

1) 3:30

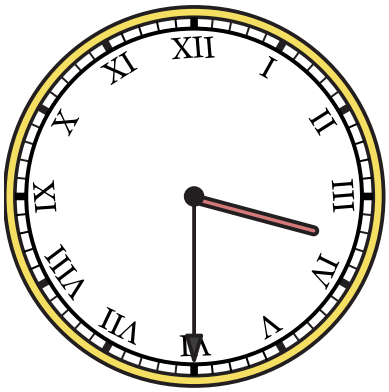

2) 6:25

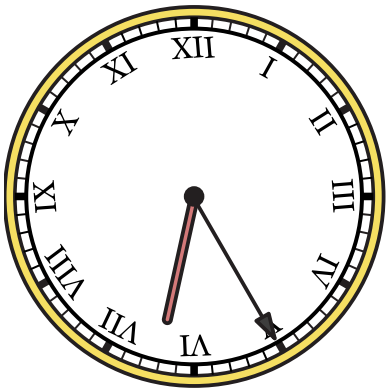

3) 9:45

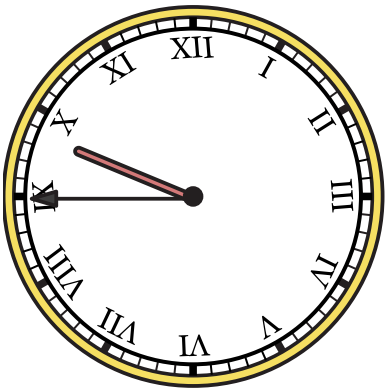

4) 4:20

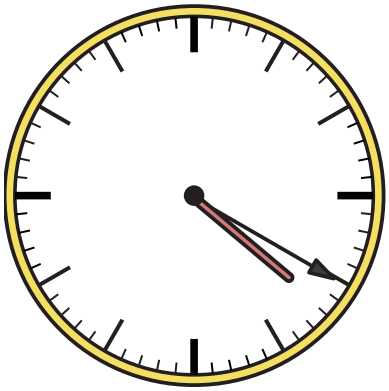

5) 1:00

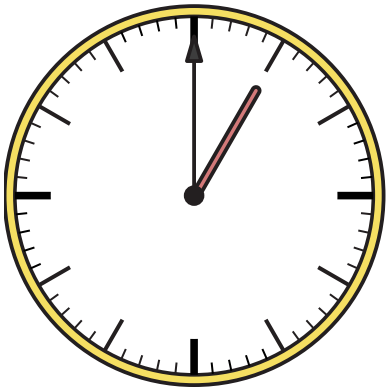

6) 6:05

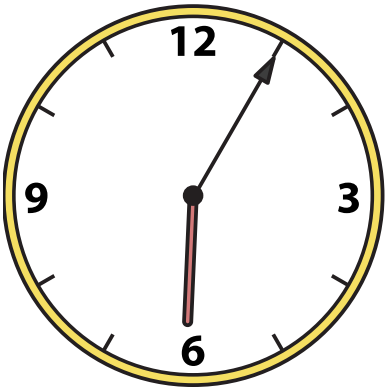

7) 1:10

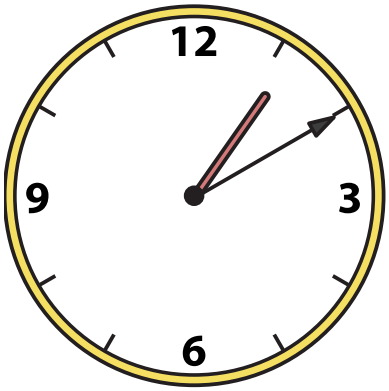

8) 5:10

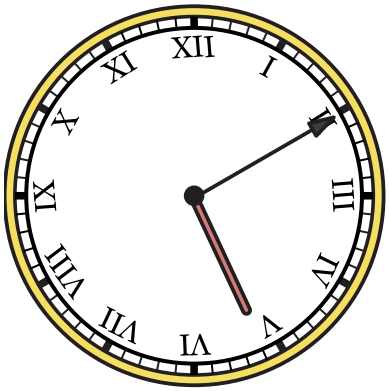

9) 7:20

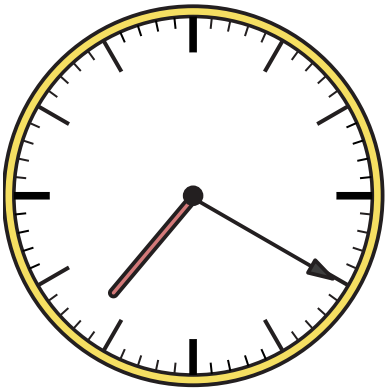

1-9	89	78	67	56	44	33	22	11	0