Création d'horloges Nom:

Dessinez l'aiguille des heures et des minutes sur l'horloge pour qu'elle représente l'heure indiquée.

1) 3:30

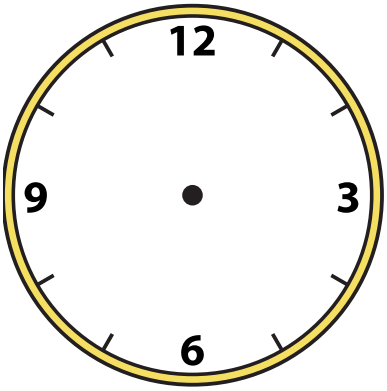

2) 5:45

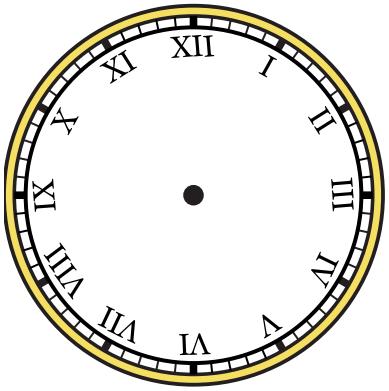

3) 3:25

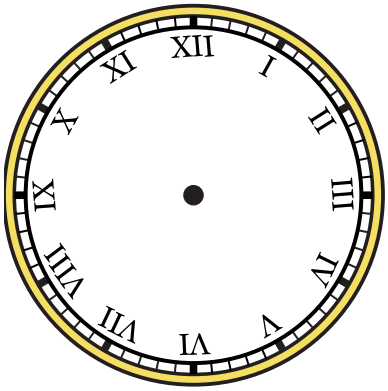

4) 7:10

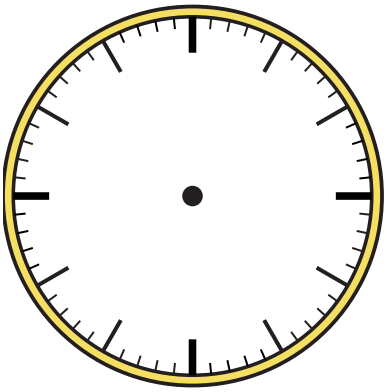

5)

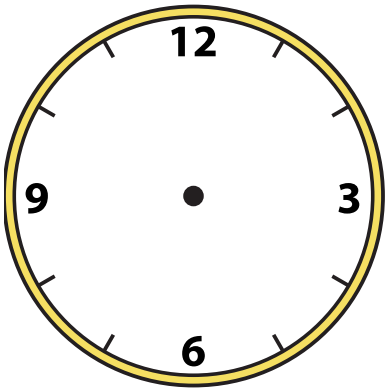

12:40

6) 4:35

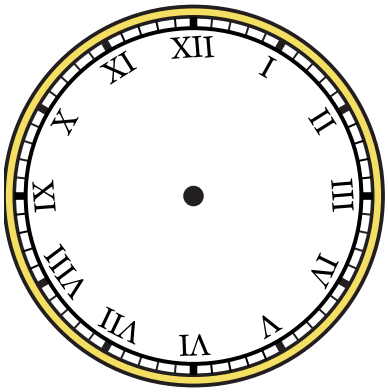

7) 5:20

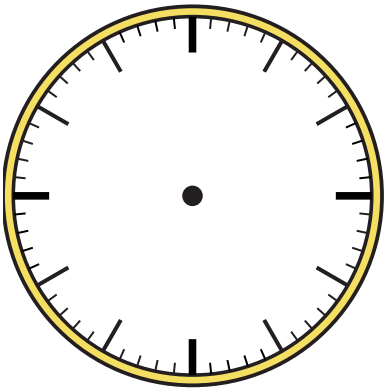

8)

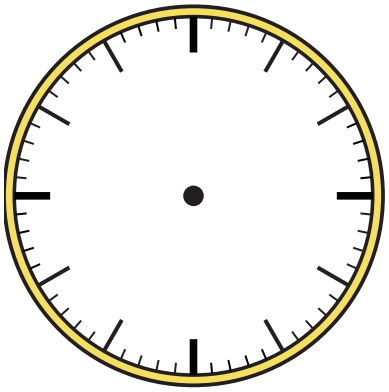

12:50

9) 6:55

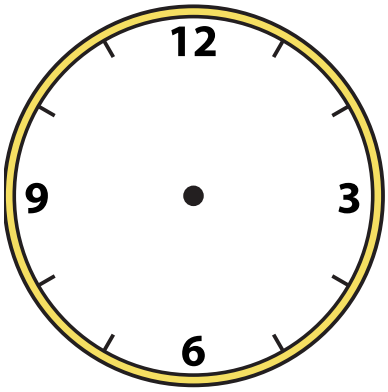

1-9	89	78	67	56	44	33	22	11	0

Création d'horloges Nom: **Clé**

Dessinez l'aiguille des heures et des minutes sur l'horloge pour qu'elle représente l'heure indiquée.

1) 3:30

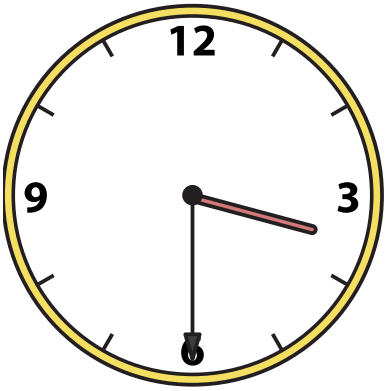

2) 5:45

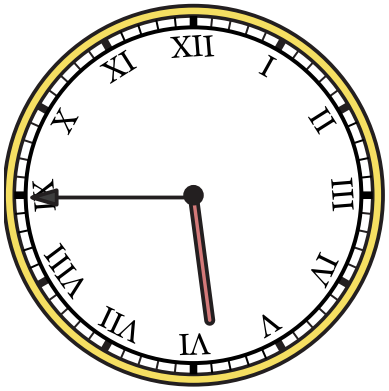

3) 3:25

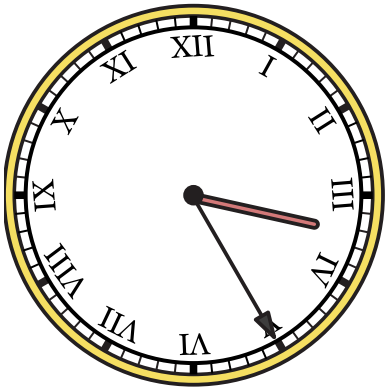

4) 7:10

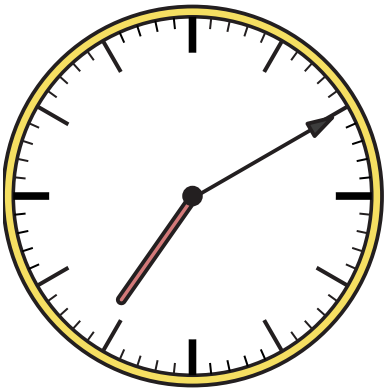

5)

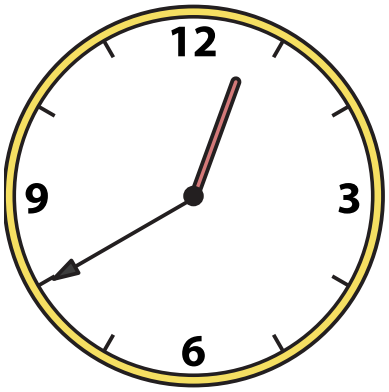

12:40

6) 4:35

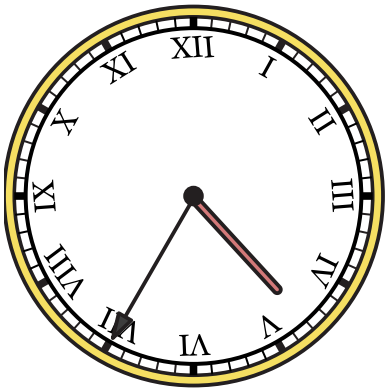

7) 5:20

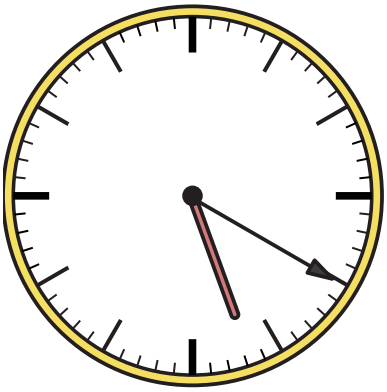

8)

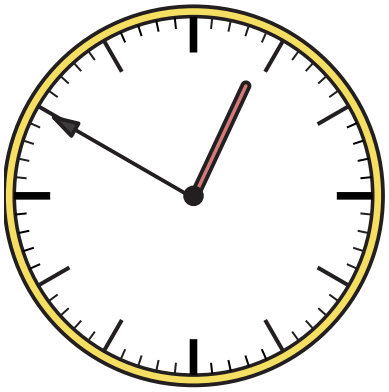

12:50

9) 6:55

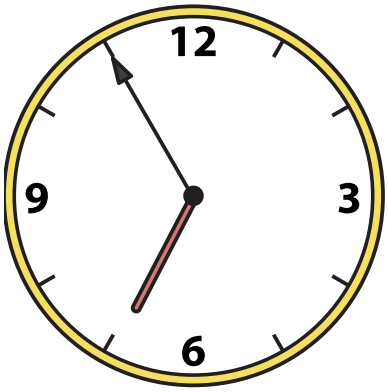