Trouver l'heure de début avec une ligne numérique Nom:

Résoudre chaque problème.

1)

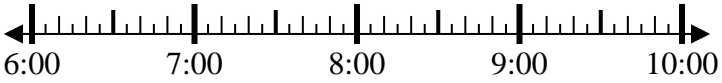

Start: _____
Elapsed: 1 hr et 10 mins
End: 7:55

2)

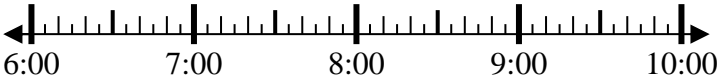

Start: _____
Elapsed: 2 hrs et 40 mins
End: 9:05

3)

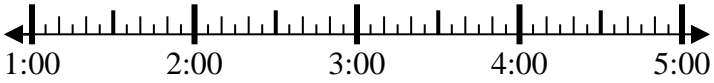

Start: _____
Elapsed: 1 hr et 50 mins
End: 3:00

4)

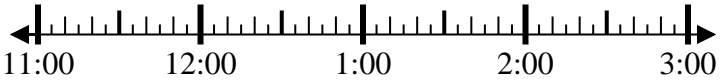

Start: _____
Elapsed: 1 hr et 45 mins
End: 1:00

5)

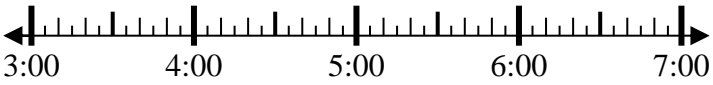

Start: _____
Elapsed: 2 hrs et 10 mins
End: 5:35

6)

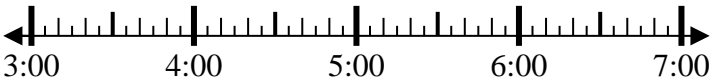

Start: _____
Elapsed: 2 hrs et 35 mins
End: 5:55

7)

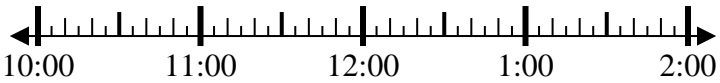

Start: _____
Elapsed: 1 hr et 50 mins
End: 12:25

8)

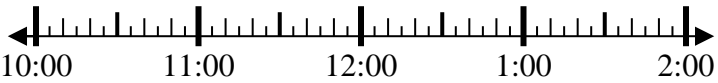

Start: _____
Elapsed: 1 hr et 30 mins
End: 11:30

Réponses

1. _____
2. _____
3. _____
4. _____
5. _____
6. _____
7. _____
8. _____

1-8	88	75	63	50	38	25	13	0

Trouver l'heure de début avec une ligne numérique Nom: **Clé**

Résoudre chaque problème.

1)

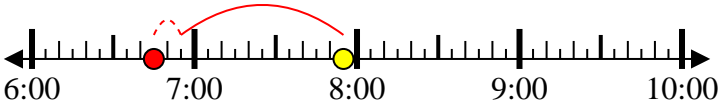

Start: 6:45
Elapsed: 1 hr et 10 mins
End: 7:55

2)

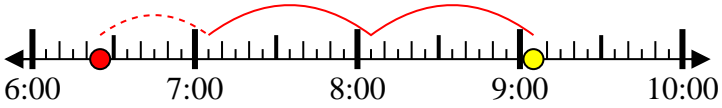

Start: 6:25
Elapsed: 2 hrs et 40 mins
End: 9:05

3)

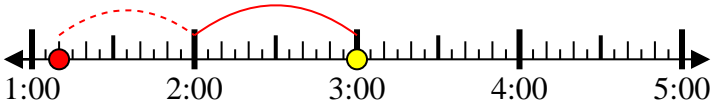

Start: 1:10
Elapsed: 1 hr et 50 mins
End: 3:00

4)

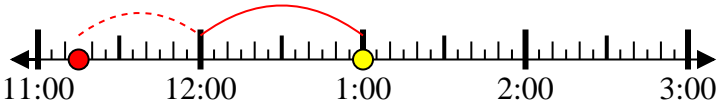

Start: 11:15
Elapsed: 1 hr et 45 mins
End: 1:00

5)

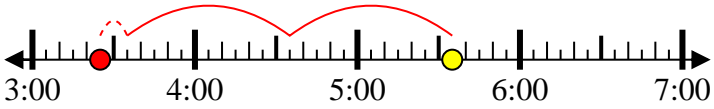

Start: 3:25
Elapsed: 2 hrs et 10 mins
End: 5:35

6)

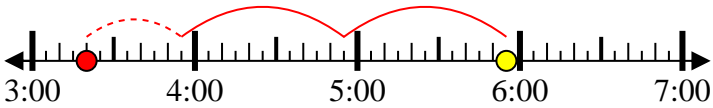

Start: 3:20
Elapsed: 2 hrs et 35 mins
End: 5:55

7)

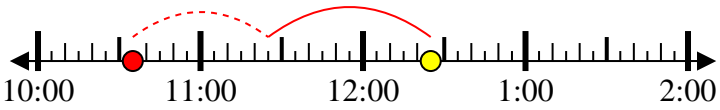

Start: 10:35
Elapsed: 1 hr et 50 mins
End: 12:25

8)

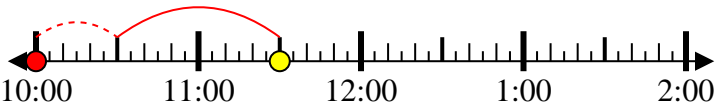

Start: 10:00
Elapsed: 1 hr et 30 mins
End: 11:30

Réponses

1. **6:45**
2. **6:25**
3. **1:10**
4. **11:15**
5. **3:25**
6. **3:20**
7. **10:35**
8. **10:00**

1-8	88	75	63	50	38	25	13	0