Compter les formes

Nom:

Comptez le nombre de formes affichées.

1)

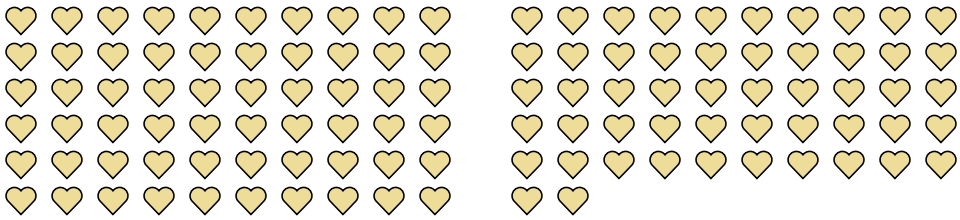

2)

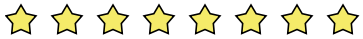

3)

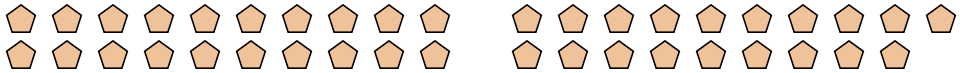

4)

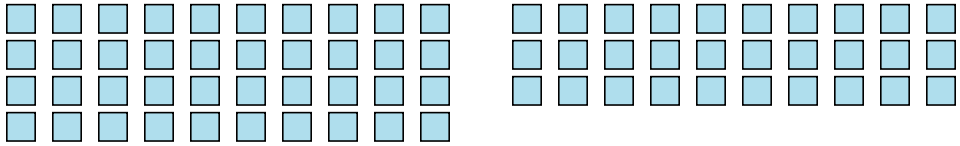

5)

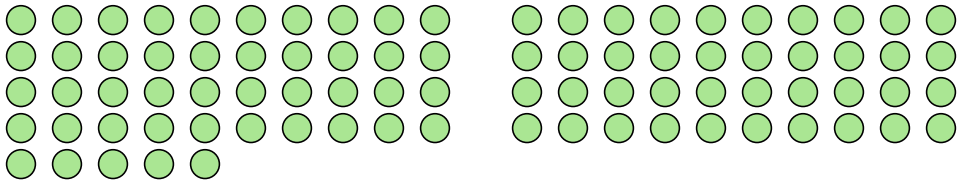

Réponses

1. _____
2. _____
3. _____
4. _____
5. _____

1-5	80	60	40	20	0

Compter les formes

Nom: **Clé**

Comptez le nombre de formes affichées.

1)

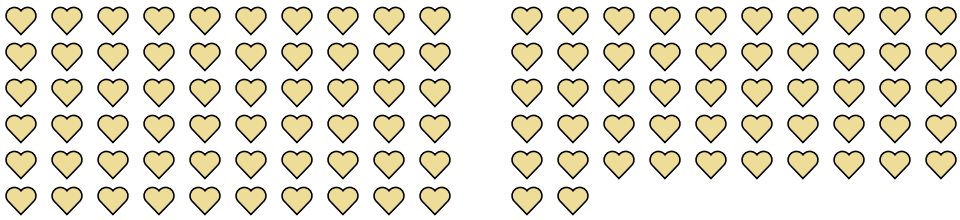

2)

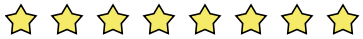

3)

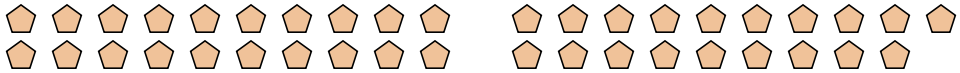

4)

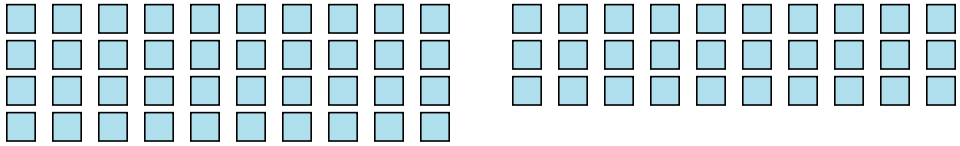

5)

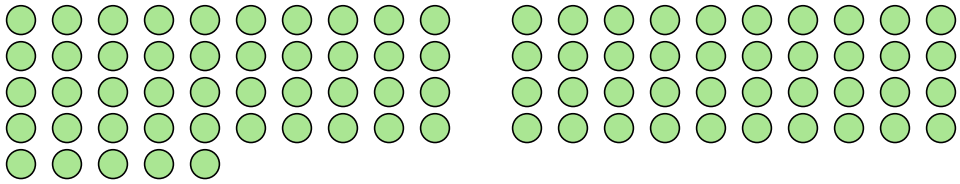

Réponses

1. **112**
2. **8**
3. **39**
4. **70**
5. **85**

1-5	80	60	40	20	0