Identification de Figures Divisées

Nom:

Quelle(s) figure(s) divisée(s) représente(nt) la même surface, si pas de réponse, écrire: 'aucune'

1) A. 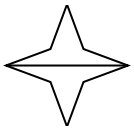 B. 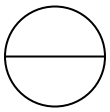 C. 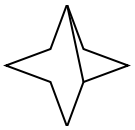 D. 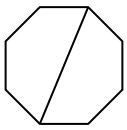

2) A. 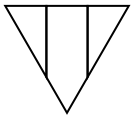 B. 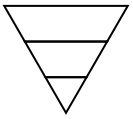 C. 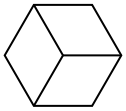 D. 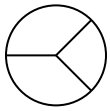

3) A. 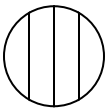 B. 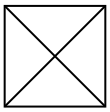 C. 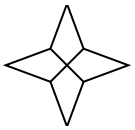 D. 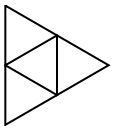

4) A. 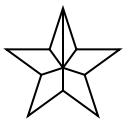 B. 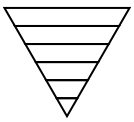 C. 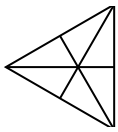 D. 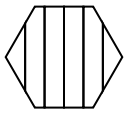

5) A. 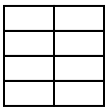 B. 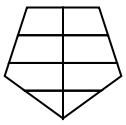 C. 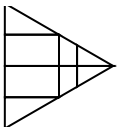 D. 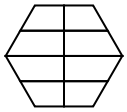

6) A. 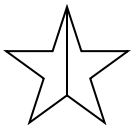 B. 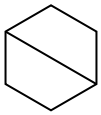 C. 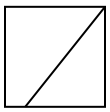 D. 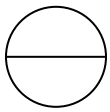

7) A. 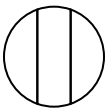 B. 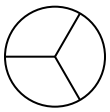 C. 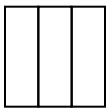 D. 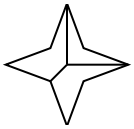

8) A. 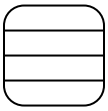 B. 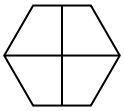 C. 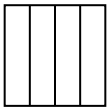 D. 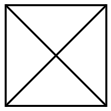

Réponses

1. _____
2. _____
3. _____
4. _____
5. _____
6. _____
7. _____
8. _____

1-8	88	75	63	50	38	25	13	0

Identification de Figures Divisées Nom: **Clé**

Quelle(s) figure(s) divisée(s) représente(nt) la même surface, si pas de réponse, écrire: 'aucune'

1) A. 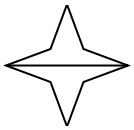 B. 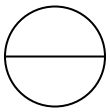 C. 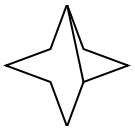 D. 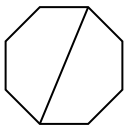

2) A. 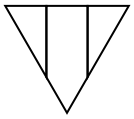 B. 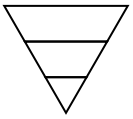 C. 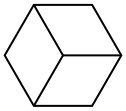 D. 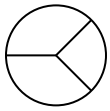

3) A. 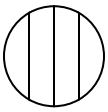 B. 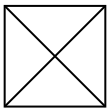 C. 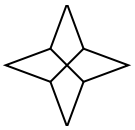 D. 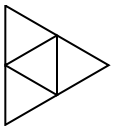

4) A. 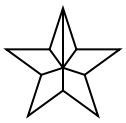 B. 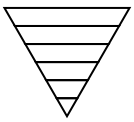 C. 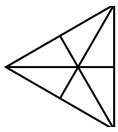 D. 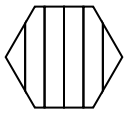

5) A. 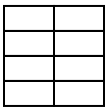 B. 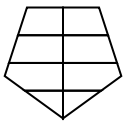 C. 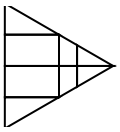 D. 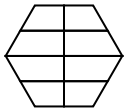

6) A. 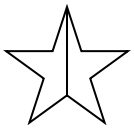 B. 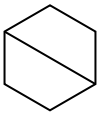 C. 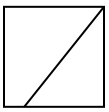 D. 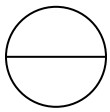

7) A. 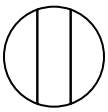 B. 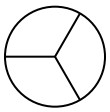 C. 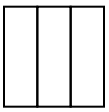 D. 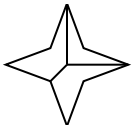

8) A. 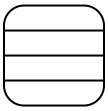 B. 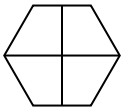 C. 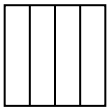 D. 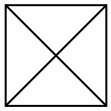

Réponses

1. **A,B,D**
2. **C**
3. **B,C,D**
4. **C**
5. **A**
6. **A,B,D**
7. **B,C**
8. **B,C,D**

1-8	88	75	63	50	38	25	13	0