Fraction unitaire d'un Entier sur une Droite Numérique

Nom:

Utilisez la droite numérique pour résoudre chaque problème. Le premier est résolu.

1)

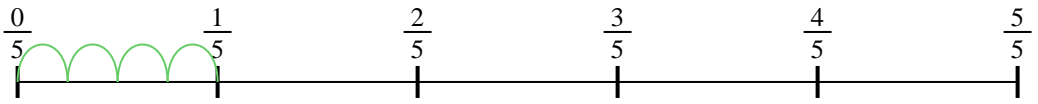

$\frac{1}{5} \div 4$

2)

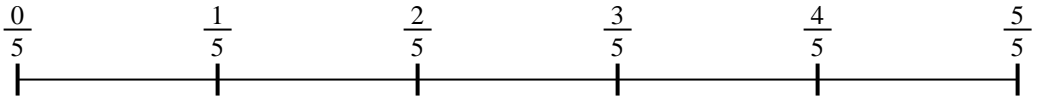

$\frac{1}{5} \div 3$

3)

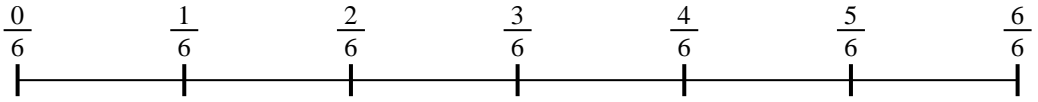

$\frac{1}{6} \div 2$

4)

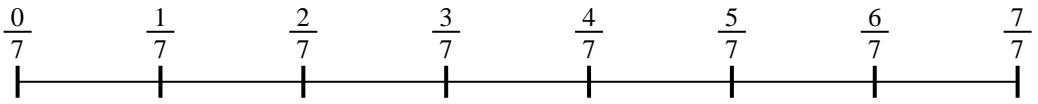

$\frac{1}{7} \div 4$

5)

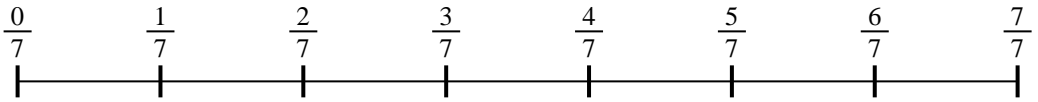

$\frac{1}{7} \div 2$

6)

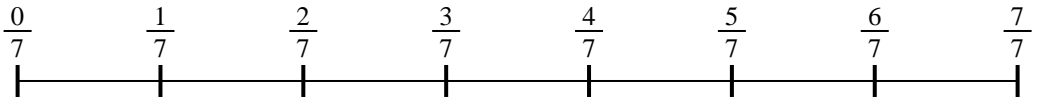

$\frac{1}{7} \div 3$

7)

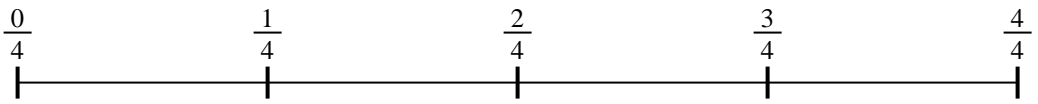

$\frac{1}{4} \div 5$

8)

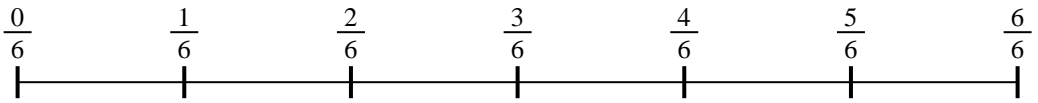

$\frac{1}{6} \div 4$

9)

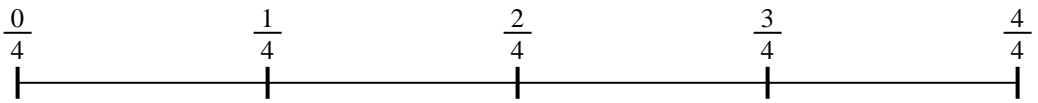

$\frac{1}{4} \div 6$

Réponses

1. _____
2. _____
3. _____
4. _____
5. _____
6. _____
7. _____
8. _____
9. _____

1-9	89	78	67	56	44	33	22	11	0

Fraction unitaire d'un Entier sur une Droite Numérique Nom: **Clé**

Utilisez la droite numérique pour résoudre chaque problème. Le premier est résolu.

1)

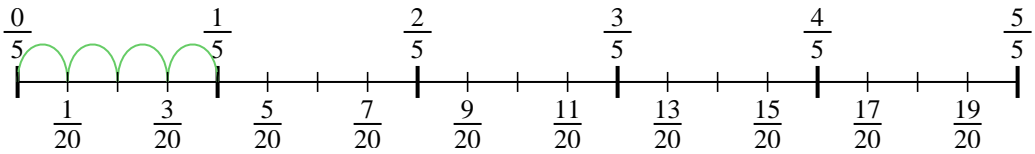

$\frac{1}{5} \div 4$

2)

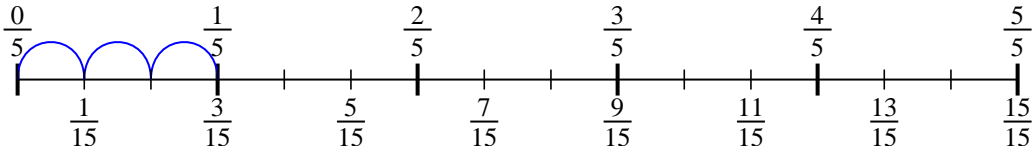

$\frac{1}{5} \div 3$

3)

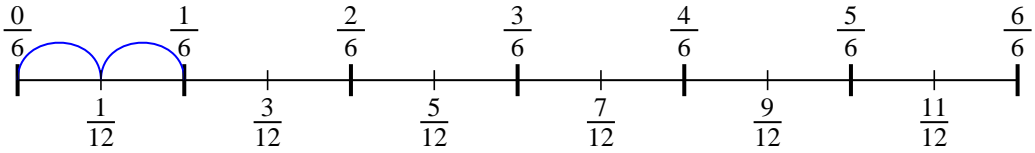

$\frac{1}{6} \div 2$

4)

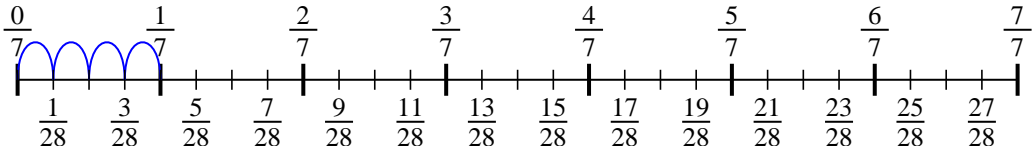

$\frac{1}{7} \div 4$

5)

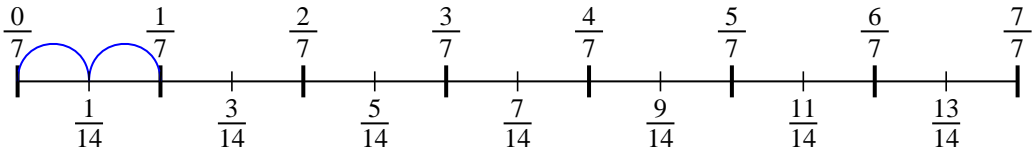

$\frac{1}{7} \div 2$

6)

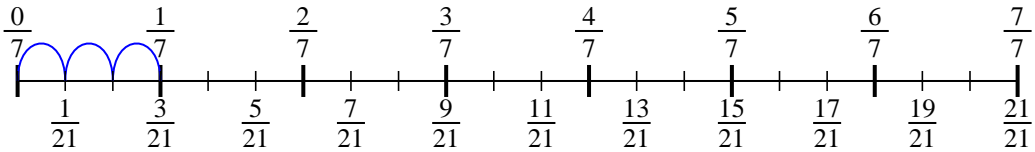

$\frac{1}{7} \div 3$

7)

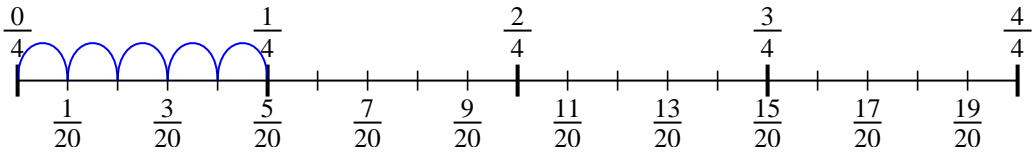

$\frac{1}{4} \div 5$

8)

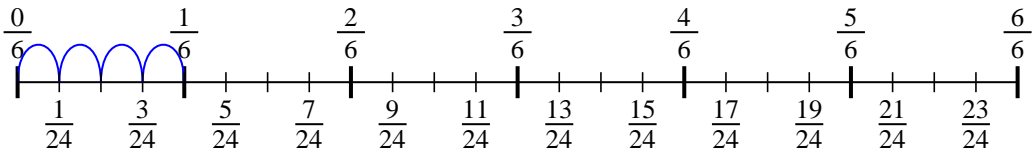

$\frac{1}{6} \div 4$

9)

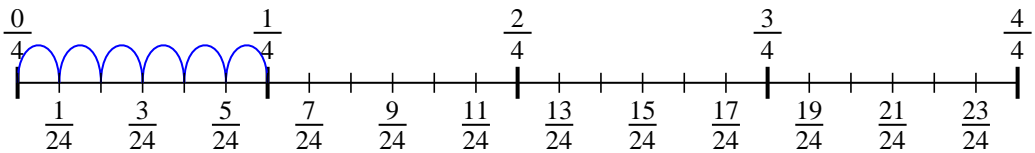

$\frac{1}{4} \div 6$

Réponses

1. $\frac{1}{20}$
2. $\frac{1}{15}$
3. $\frac{1}{12}$
4. $\frac{1}{28}$
5. $\frac{1}{14}$
6. $\frac{1}{21}$
7. $\frac{1}{20}$
8. $\frac{1}{24}$
9. $\frac{1}{24}$

1-9	89	78	67	56	44	33	22	11	0

Fraction unitaire d'un Entier sur une Droite Numérique

Nom:

Utilisez la droite numérique pour résoudre chaque problème. Le premier est résolu.

$1/15$	$1/12$	$1/24$	$1/14$
$1/20$	$1/24$	$1/21$	$1/28$
$1/20$			

1)

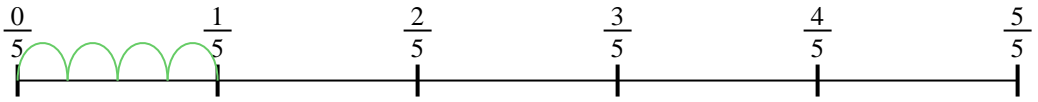

$1/5 \div 4$

2)

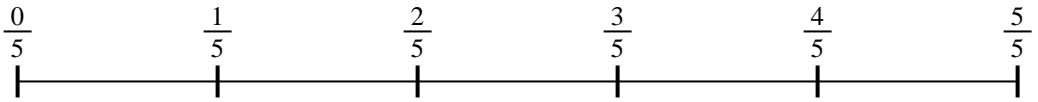

$1/5 \div 3$

3)

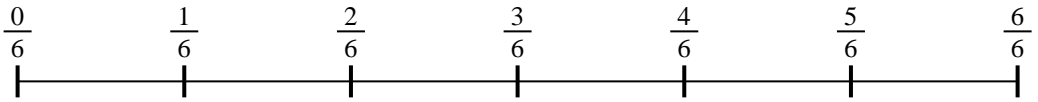

$1/6 \div 2$

4)

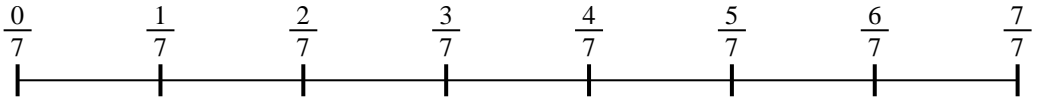

$1/7 \div 4$

5)

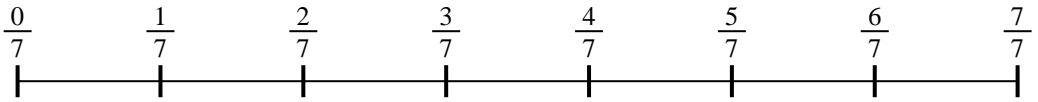

$1/7 \div 2$

6)

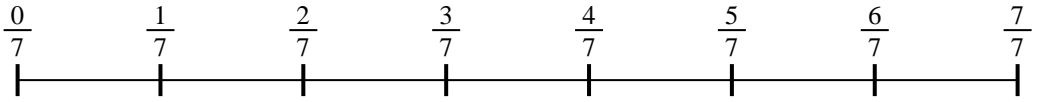

$1/7 \div 3$

7)

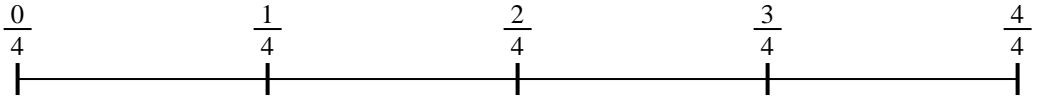

$1/4 \div 5$

8)

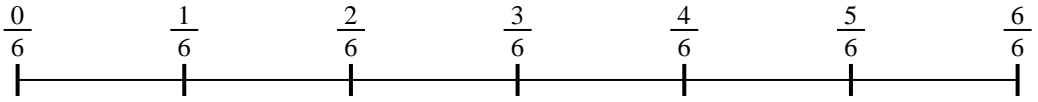

$1/6 \div 4$

9)

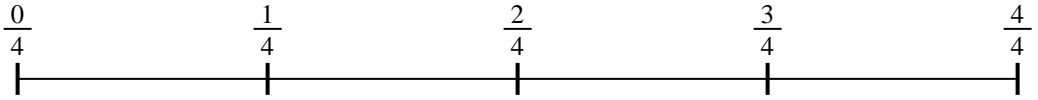

$1/4 \div 6$

Réponses

1. _____
2. _____
3. _____
4. _____
5. _____
6. _____
7. _____
8. _____
9. _____

1-9	89	78	67	56	44	33	22	11	0