Lecture de Coordonnées sur Graphique Nom:

Déterminez quelle coordonnées correspondant à chaque figure.

A.

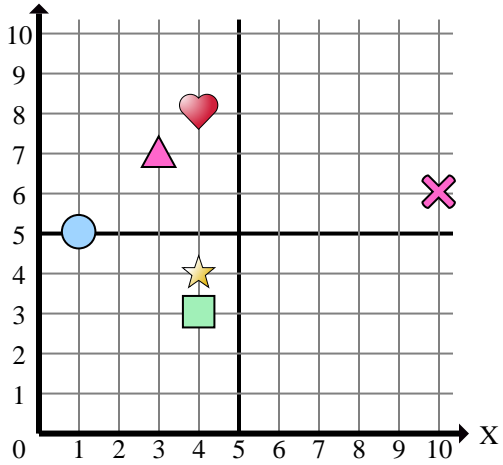

B.

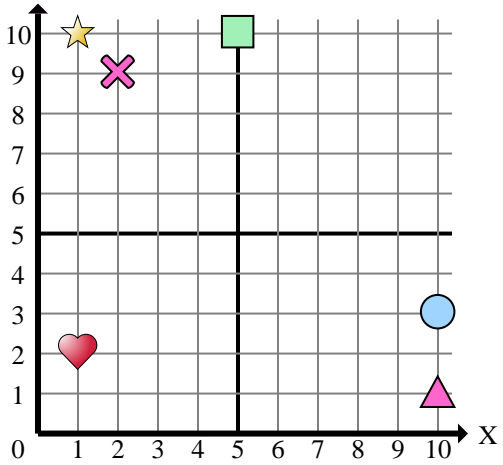

C.

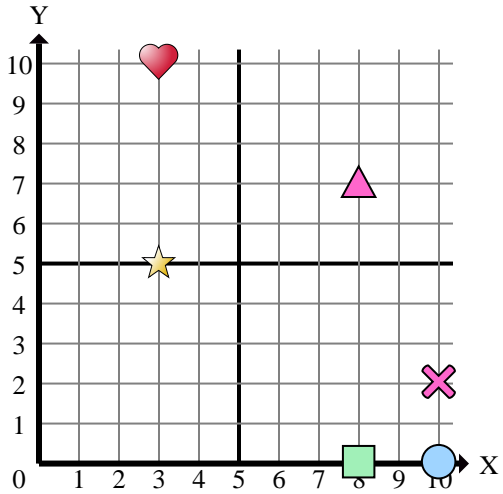

D.

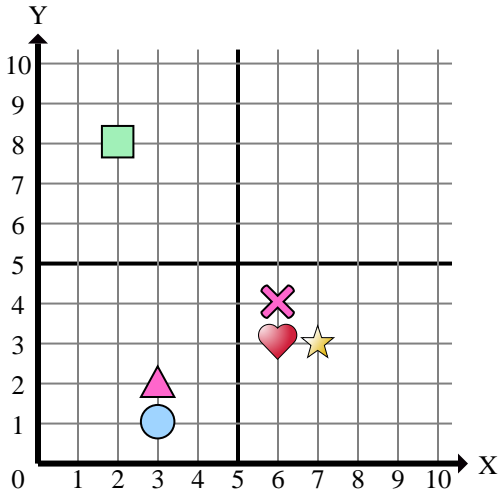

1) Which coordinate plane has a shape at (2 , 8)?

2) Which coordinate plane has a shape at (7 , 3)?

3) Which coordinate plane has a shape at (8 , 7)?

4) Which coordinate plane has a shape at (3 , 7)?

5) Which coordinate plane has a shape at (6 , 4)?

6) Which coordinate plane has a shape at (3 , 2)?

7) Which coordinate plane has a shape at (4 , 3)?

8) Which coordinate plane has a shape at (3 , 10)?

9) Which coordinate plane has a shape at (4 , 8)?

10) Which coordinate plane has a shape at (10 , 3)?

11) Which coordinate plane has a shape at (1 , 5)?

12) Which coordinate plane has a shape at (5 , 10)?

13) Which coordinate plane has a shape at (2 , 9)?

14) Which coordinate plane has a shape at (10 , 1)?

15) Which coordinate plane has a shape at (6 , 3)?

Réponses

1. _____
2. _____
3. _____
4. _____
5. _____
6. _____
7. _____
8. _____
9. _____
10. _____
11. _____
12. _____
13. _____
14. _____
15. _____

1-10	93	87	80	73	67	60	53	47	40	33
11-15	27	20	13	7	0					

Lecture de Coordonnées sur Graphique Nom: **Clé**

Déterminez quelle coordonnées correspondant à chaque figure.

A.

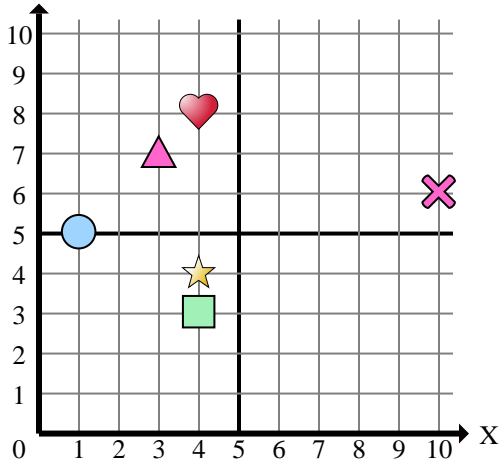

B.

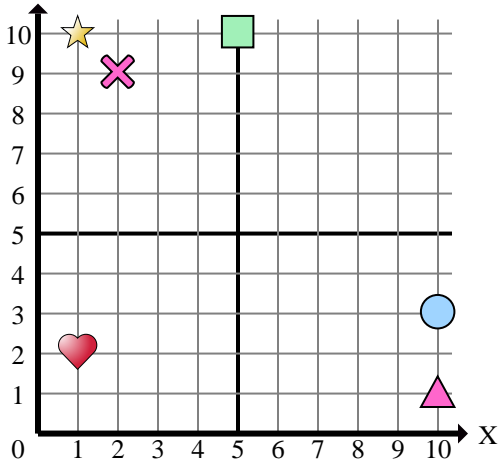

C.

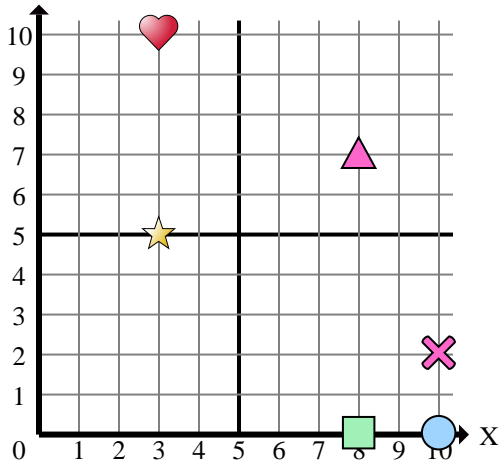

D.

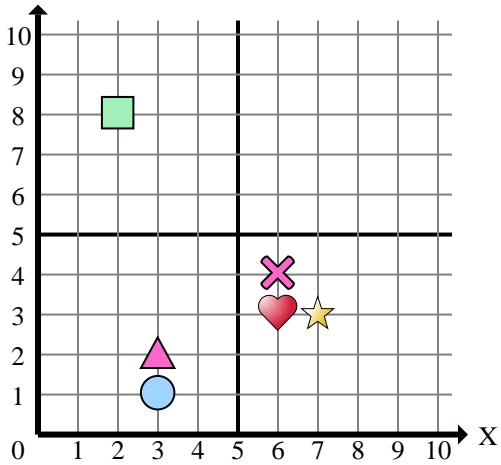

1) Which coordinate plane has a shape at (2 , 8)?

2) Which coordinate plane has a shape at (7 , 3)?

3) Which coordinate plane has a shape at (8 , 7)?

4) Which coordinate plane has a shape at (3 , 7)?

5) Which coordinate plane has a shape at (6 , 4)?

6) Which coordinate plane has a shape at (3 , 2)?

7) Which coordinate plane has a shape at (4 , 3)?

8) Which coordinate plane has a shape at (3 , 10)?

9) Which coordinate plane has a shape at (4 , 8)?

10) Which coordinate plane has a shape at (10 , 3)?

11) Which coordinate plane has a shape at (1 , 5)?

12) Which coordinate plane has a shape at (5 , 10)?

13) Which coordinate plane has a shape at (2 , 9)?

14) Which coordinate plane has a shape at (10 , 1)?

15) Which coordinate plane has a shape at (6 , 3)?

Réponses

1. **D**
2. **D**
3. **C**
4. **A**
5. **D**
6. **D**
7. **A**
8. **C**
9. **A**
10. **B**
11. **A**
12. **B**
13. **B**
14. **B**
15. **D**

1-10	93	87	80	73	67	60	53	47	40	33
11-15	27	20	13	7	0					