Lecture de Coordonnées sur Graphique

Nom:

Déterminez quelle coordonnées correspondant à chaque figure.

A.

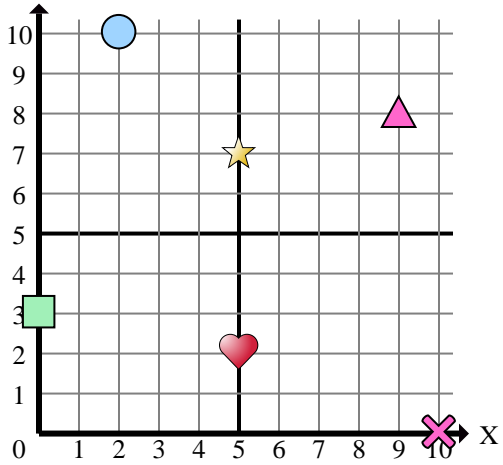

B.

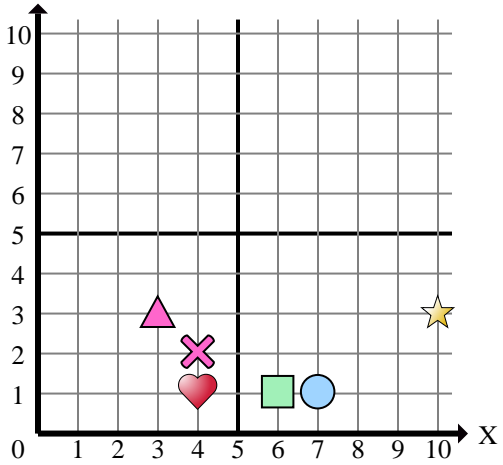

C.

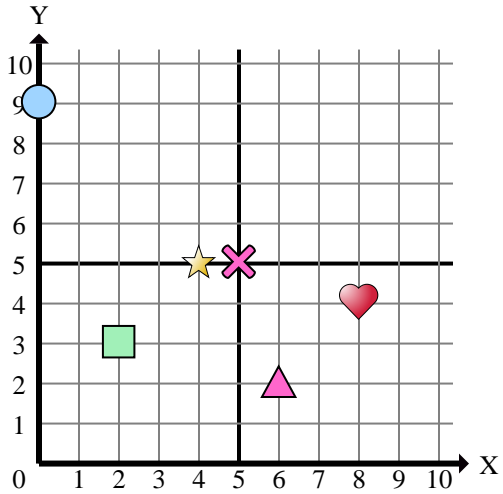

D.

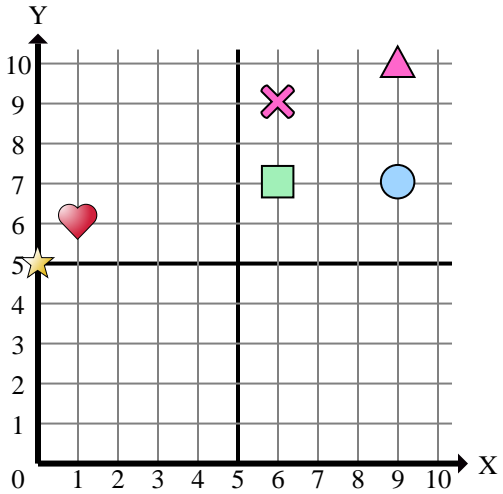

1) Which coordinate plane has a shape at (8 , 4)?

2) Which coordinate plane has a shape at (0 , 3)?

3) Which coordinate plane has a shape at (10 , 0)?

4) Which coordinate plane has a shape at (5 , 2)?

5) Which coordinate plane has a shape at (2 , 10)?

6) Which coordinate plane has a shape at (10 , 3)?

7) Which coordinate plane has a shape at (6 , 1)?

8) Which coordinate plane has a shape at (9 , 10)?

9) Which coordinate plane has a shape at (6 , 2)?

10) Which coordinate plane has a shape at (7 , 1)?

11) Which coordinate plane has a shape at (0 , 9)?

12) Which coordinate plane has a shape at (3 , 3)?

13) Which coordinate plane has a shape at (9 , 8)?

14) Which coordinate plane has a shape at (4 , 5)?

15) Which coordinate plane has a shape at (5 , 7)?

Réponses

1. _____
2. _____
3. _____
4. _____
5. _____
6. _____
7. _____
8. _____
9. _____
10. _____
11. _____
12. _____
13. _____
14. _____
15. _____

Maths

www.CommonCoreSheets.fr

1-10	93	87	80	73	67	60	53	47	40	33
11-15	27	20	13	7	0					

Lecture de Coordonnées sur Graphique Nom: **Clé**

Déterminez quelle coordonnées correspondant à chaque figure.

A.

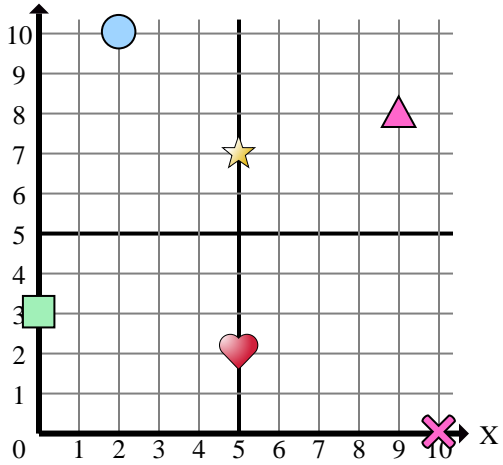

B.

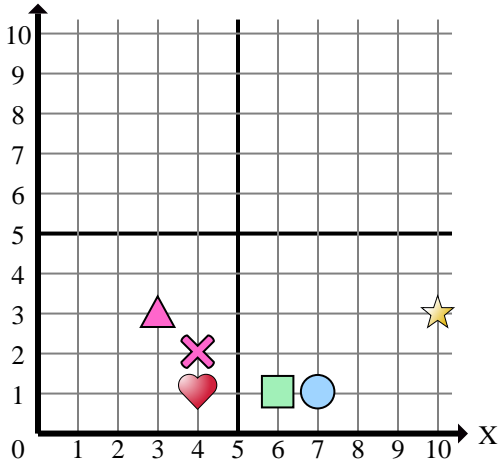

C.

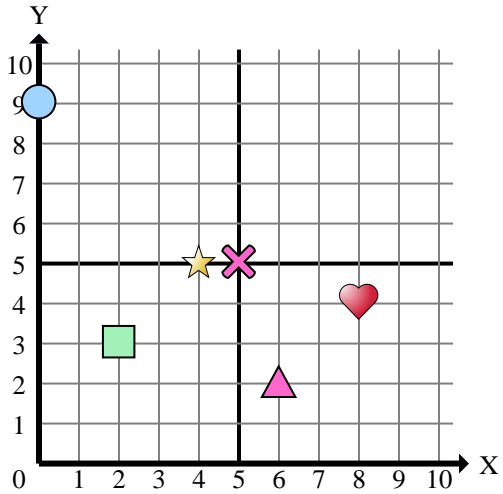

D.

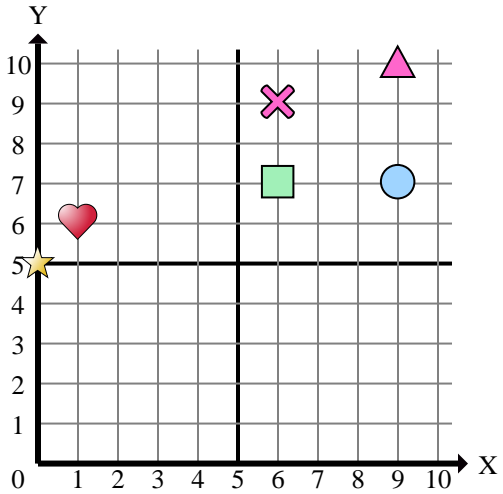

1) Which coordinate plane has a shape at (8 , 4)?

2) Which coordinate plane has a shape at (0 , 3)?

3) Which coordinate plane has a shape at (10 , 0)?

4) Which coordinate plane has a shape at (5 , 2)?

5) Which coordinate plane has a shape at (2 , 10)?

6) Which coordinate plane has a shape at (10 , 3)?

7) Which coordinate plane has a shape at (6 , 1)?

8) Which coordinate plane has a shape at (9 , 10)?

9) Which coordinate plane has a shape at (6 , 2)?

10) Which coordinate plane has a shape at (7 , 1)?

11) Which coordinate plane has a shape at (0 , 9)?

12) Which coordinate plane has a shape at (3 , 3)?

13) Which coordinate plane has a shape at (9 , 8)?

14) Which coordinate plane has a shape at (4 , 5)?

15) Which coordinate plane has a shape at (5 , 7)?

Réponses

1. C
2. A
3. A
4. A
5. A
6. B
7. B
8. D
9. C
10. B
11. C
12. B
13. A
14. C
15. A

Maths

www.CommonCoreSheets.fr

1-10	93	87	80	73	67	60	53	47	40	33
11-15	27	20	13	7	0					