Arrondir à la Dizaine avec une Droite Numérique

Nom:

Utilisez la droite numérique associée pour arrondir à la dizaine.

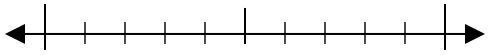

Ex)

60

1)

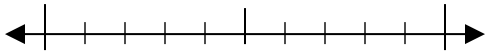

72

2)

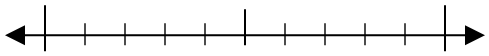

23

3)

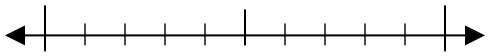

63

4)

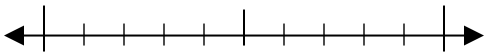

377

5)

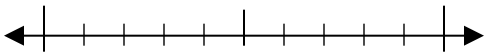

223

6)

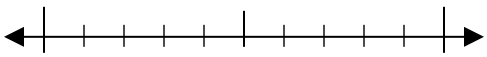

916

7)

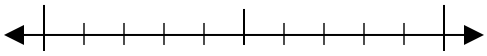

341

8)

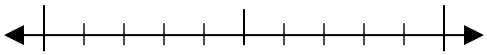

3 935

9)

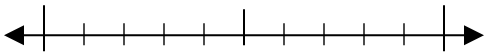

8 922

Réponses

Ex. **60**

1. _____
2. _____
3. _____
4. _____
5. _____
6. _____
7. _____
8. _____
9. _____

1-9	89	78	67	56	44	33	22	11	0

Arrondir à la Dizaine avec une Droite Numérique Nom: **Clé**

Utilisez la droite numérique associée pour arrondir à la dizaine.

Ex)

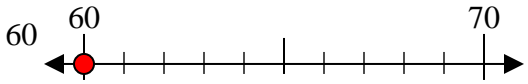

1)

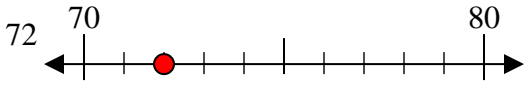

2)

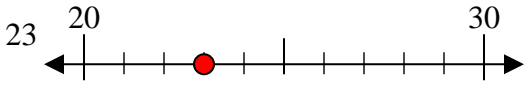

3)

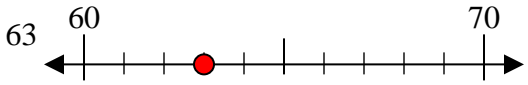

4)

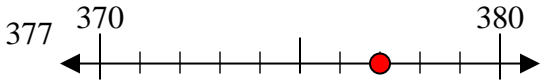

5)

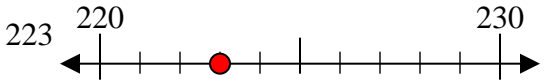

6)

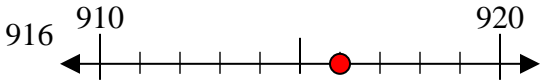

7)

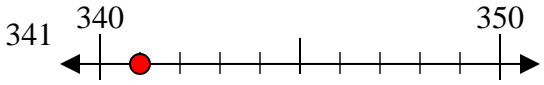

8)

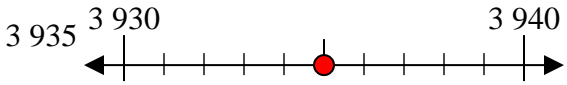

9)

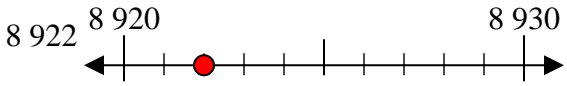

Réponses

Ex.	60
1.	70
2.	20
3.	60
4.	380
5.	220
6.	920
7.	340
8.	3940
9.	8920

1-9	89	78	67	56	44	33	22	11	0