Arrondir à la Dizaine avec une Droite Numérique

Nom:

Utilisez la droite numérique associée pour arrondir à la dizaine.

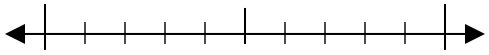

Ex)

95

1)

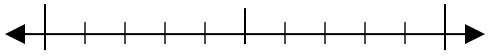

95

2)

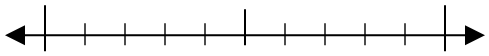

27

3)

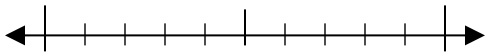

84

4)

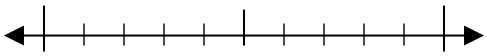

110

5)

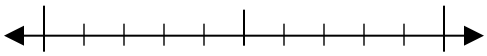

415

6)

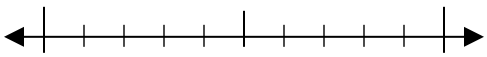

408

7)

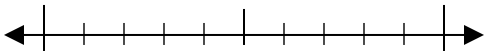

428

8)

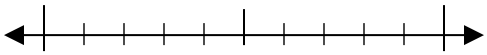

5 370

9)

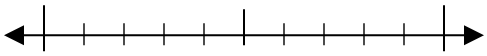

7 902

Réponses

Ex. **100**

1. _____
2. _____
3. _____
4. _____
5. _____
6. _____
7. _____
8. _____
9. _____

1-9	89	78	67	56	44	33	22	11	0

Arrondir à la Dizaine avec une Droite Numérique Nom: **Clé**

Utilisez la droite numérique associée pour arrondir à la dizaine.

Ex)

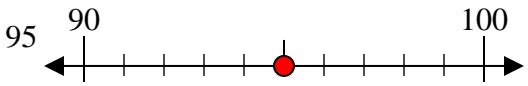

1)

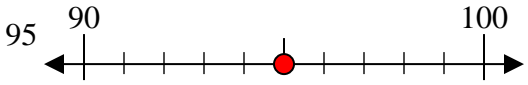

2)

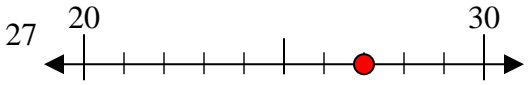

3)

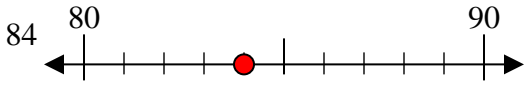

4)

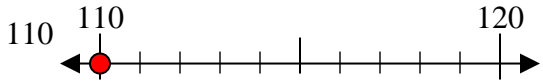

5)

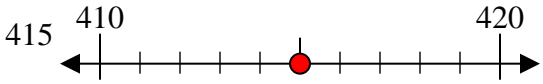

6)

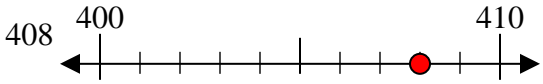

7)

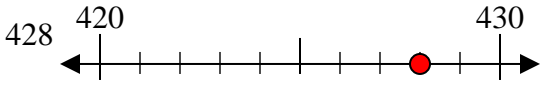

8)

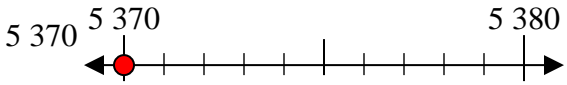

9)

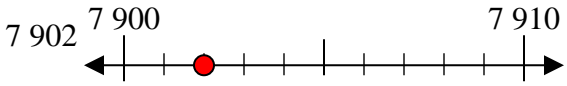

Réponses

Ex.	100
1.	100
2.	30
3.	80
4.	110
5.	420
6.	410
7.	430
8.	5370
9.	7900

1-9	89	78	67	56	44	33	22	11	0