Arrondir à la Dizaine avec une Droite Numérique Nom:

Utilisez la droite numérique associée pour arrondir à la dizaine.

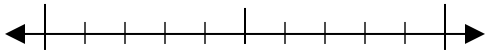

Ex) 26

1) 99

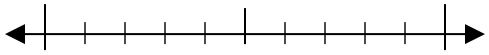

2) 50

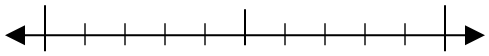

3) 94

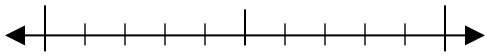

4) 481

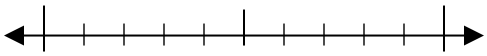

5) 461

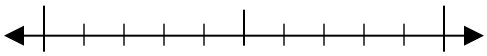

6) 576

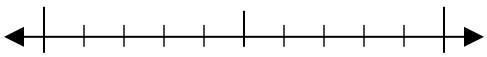

7) 598

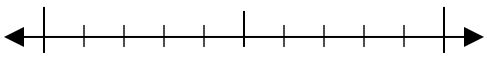

8)

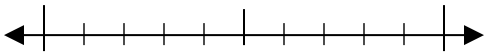

1 791

9)

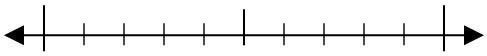

4 128

Réponses

Ex. 30

1. _____
2. _____
3. _____
4. _____
5. _____
6. _____
7. _____
8. _____
9. _____

1-9	89	78	67	56	44	33	22	11	0

Arrondir à la Dizaine avec une Droite Numérique Nom: **Clé**

Utilisez la droite numérique associée pour arrondir à la dizaine.

Ex)

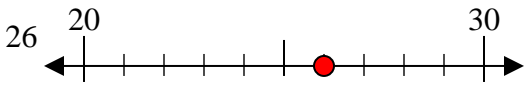

1)

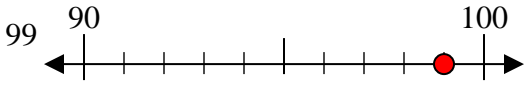

2)

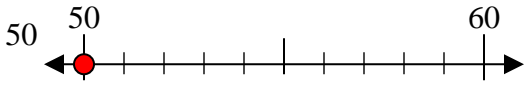

3)

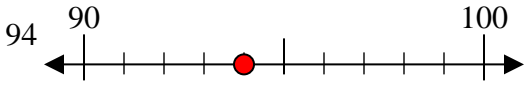

4)

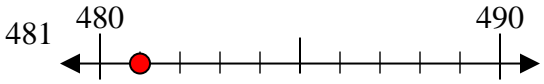

5)

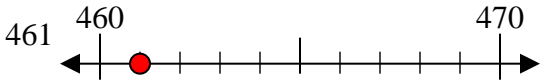

6)

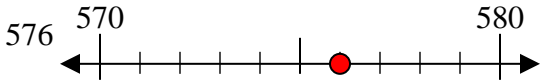

7)

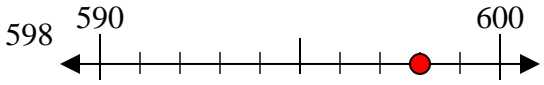

8)

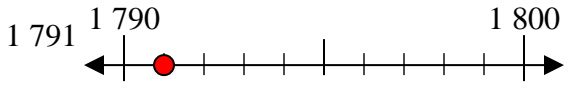

9)

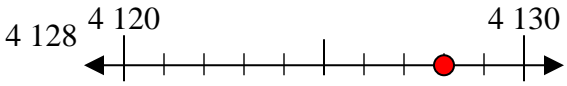

Réponses

Ex.	30
1.	100
2.	50
3.	90
4.	480
5.	460
6.	580
7.	600
8.	1790
9.	4130

1-9	89	78	67	56	44	33	22	11	0