Identifier des Polygones Réguliers et Irréguliers Nom:

Déterminer si la figure est régulière ou irrégulière.

1)

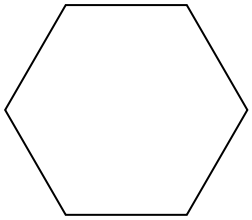

2)

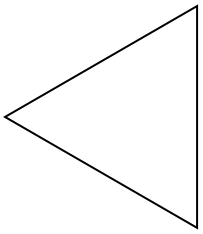

3)

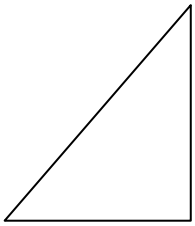

4)

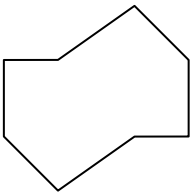

5)

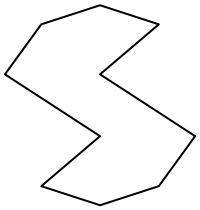

6)

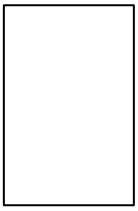

7)

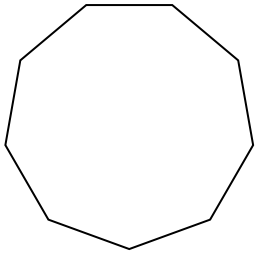

8)

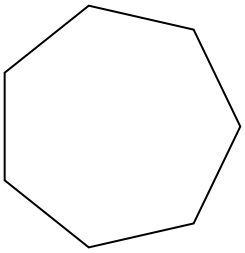

9)

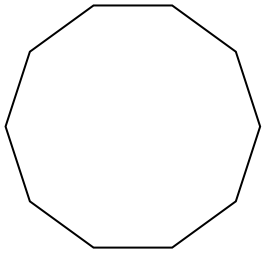

10)

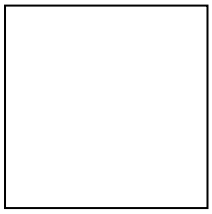

11)

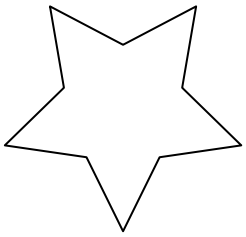

12)

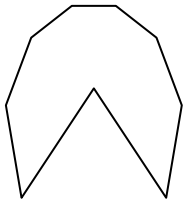

13)

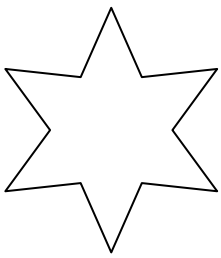

14)

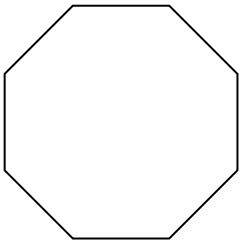

15)

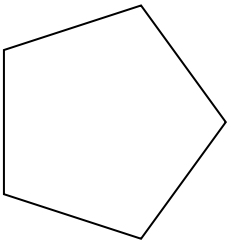

Réponses

1. _____
2. _____
3. _____
4. _____
5. _____
6. _____
7. _____
8. _____
9. _____
10. _____
11. _____
12. _____
13. _____
14. _____
15. _____

1-10	93	87	80	73	67	60	53	47	40	33
11-15	27	20	13	7	0					

Identifier des Polygones Réguliers et Irréguliers Nom: **Clé**

Déterminer si la figure est régulière ou irrégulière.

1)

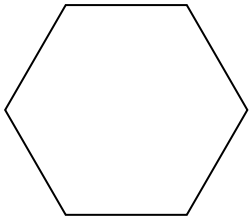

2)

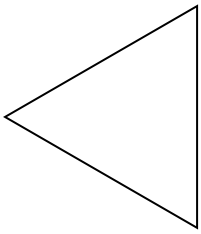

3)

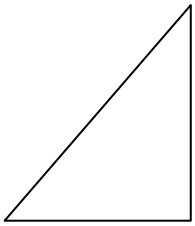

4)

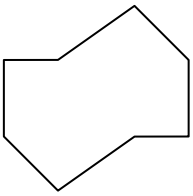

5)

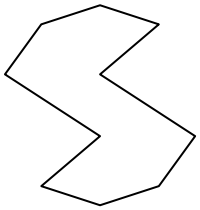

6)

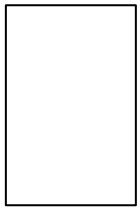

7)

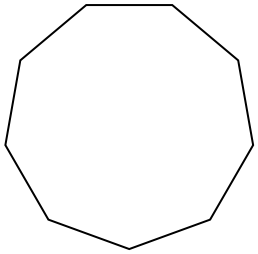

8)

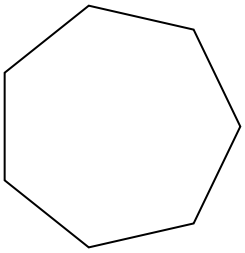

9)

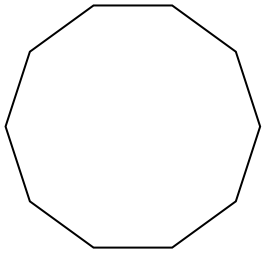

10)

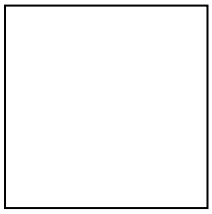

11)

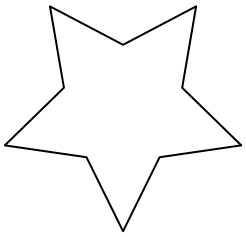

12)

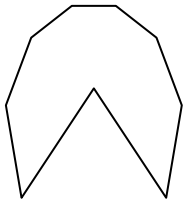

13)

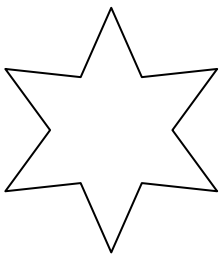

14)

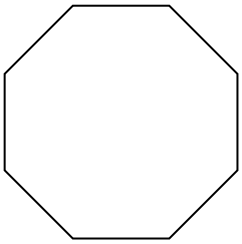

15)

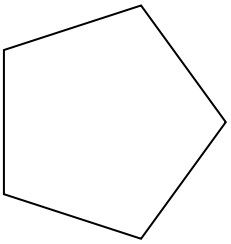

Réponses

1. régulière
2. régulière
3. irrégulière
4. irrégulière
5. irrégulière
6. irrégulière
7. régulière
8. régulière
9. régulière
10. régulière
11. irrégulière
12. irrégulière
13. irrégulière
14. régulière
15. régulière

1-10	93	87	80	73	67	60	53	47	40	33
11-15	27	20	13	7	0					