Création d'horloges Nom:

Dessinez l'aiguille des heures et des minutes sur l'horloge pour qu'elle représente l'heure indiquée.

1)

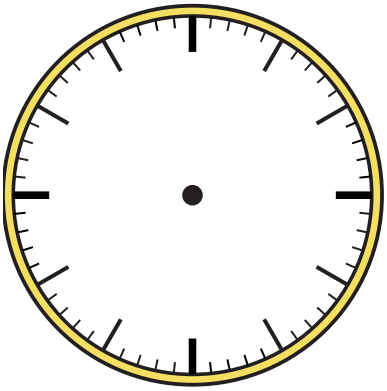

11:30

2) 7:45

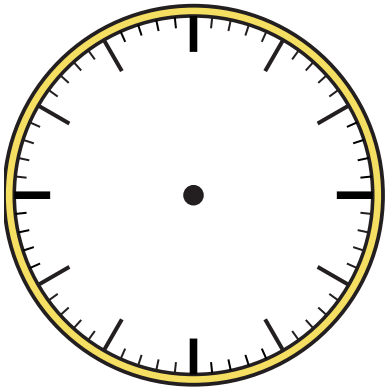

3) 8:00

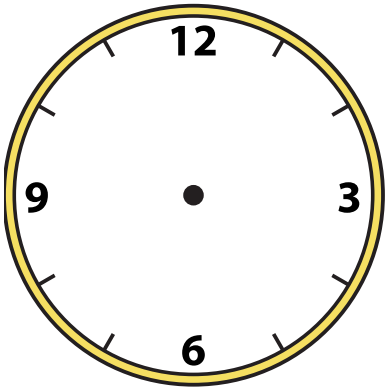

4)

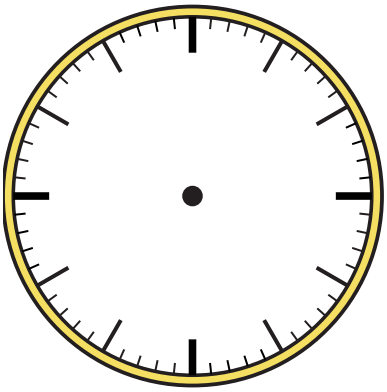

10:15

5) 8:45

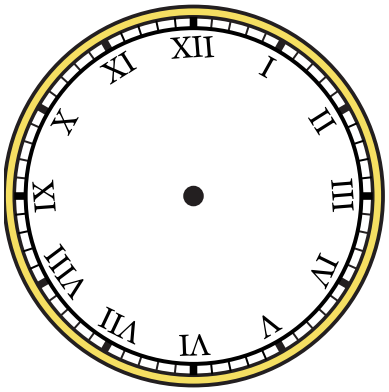

6) 2:00

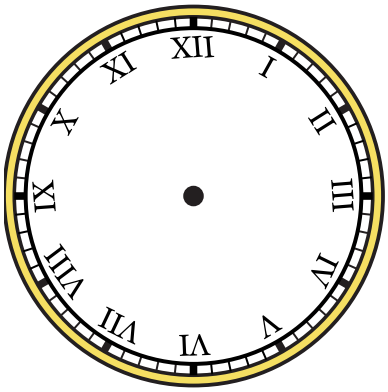

7)

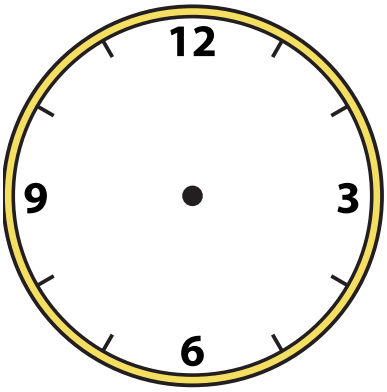

12:30

8)

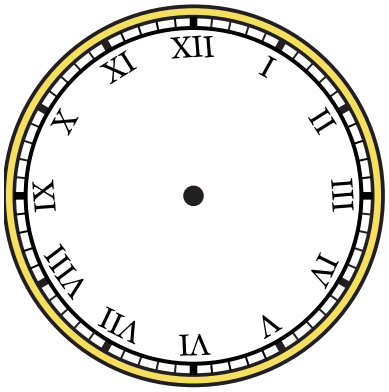

12:15

9)

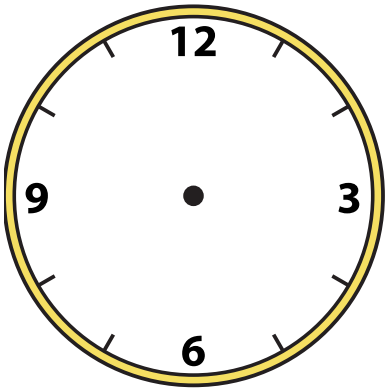

12:00

1-9	89	78	67	56	44	33	22	11	0

Création d'horloges Nom: **Clé**

Dessinez l'aiguille des heures et des minutes sur l'horloge pour qu'elle représente l'heure indiquée.

1)

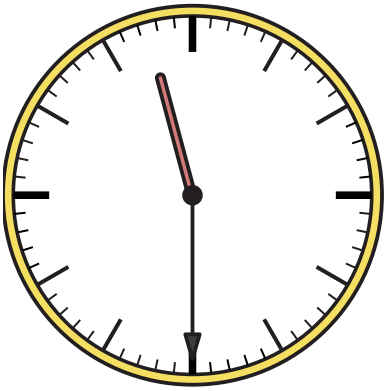

11:30

2) 7:45

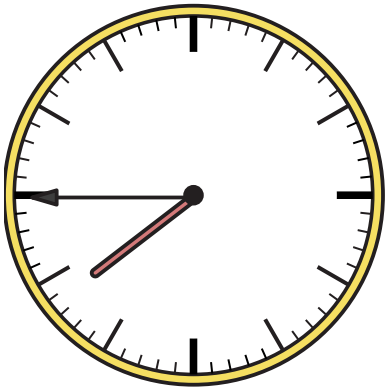

3) 8:00

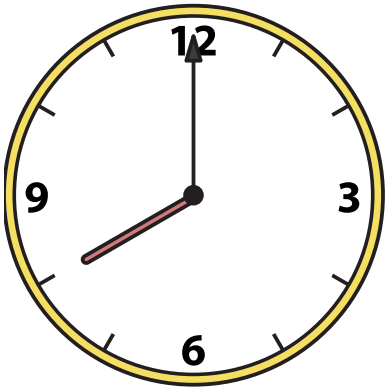

4)

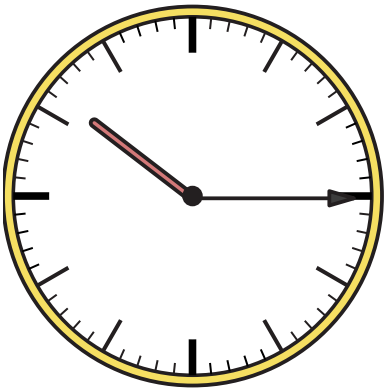

10:15

5) 8:45

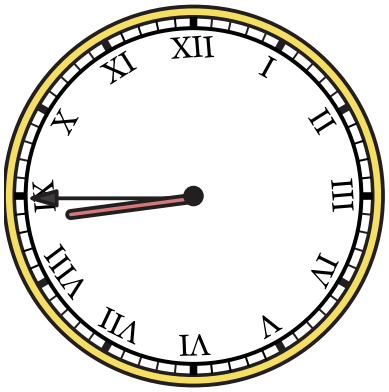

6) 2:00

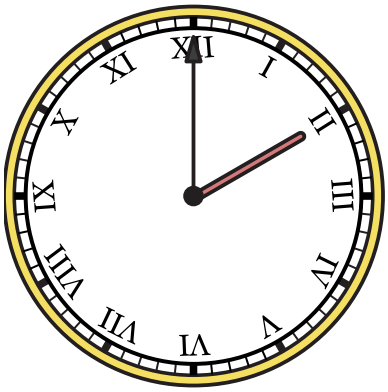

7)

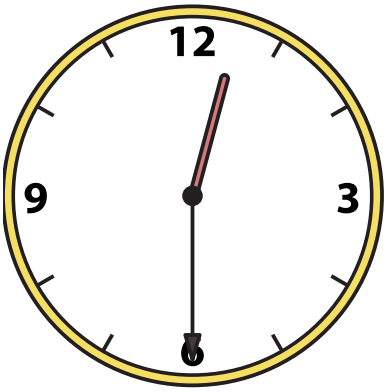

12:30

8)

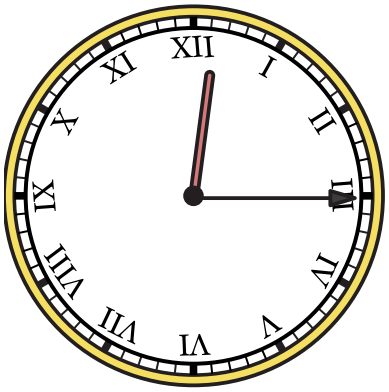

12:15

9)

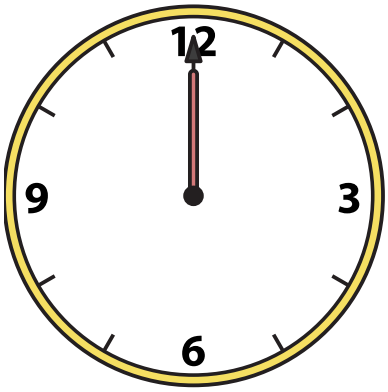

12:00

1-9	89	78	67	56	44	33	22	11	0