Création d'horloges Nom:

Dessinez l'aiguille des heures et des minutes sur l'horloge pour qu'elle représente l'heure indiquée.

1) 6:45

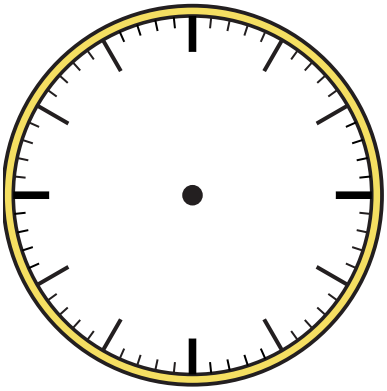

2)

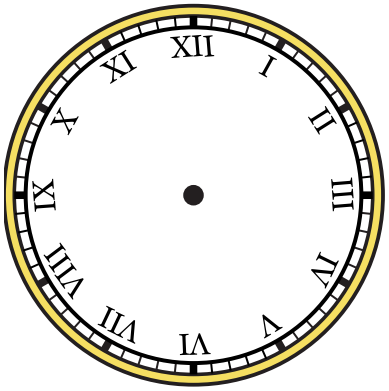

11:30

3)

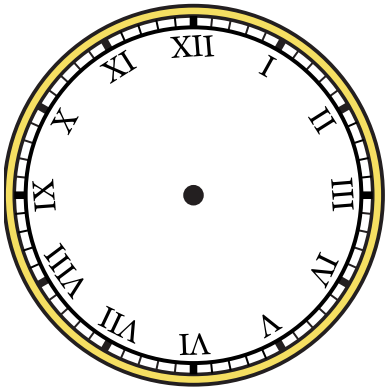

12:00

4) 9:45

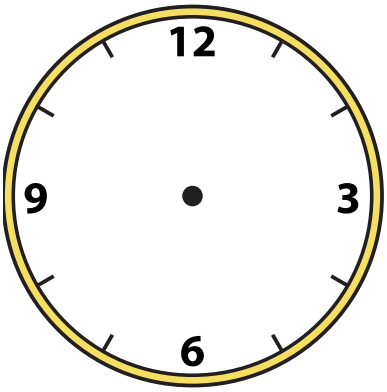

5)

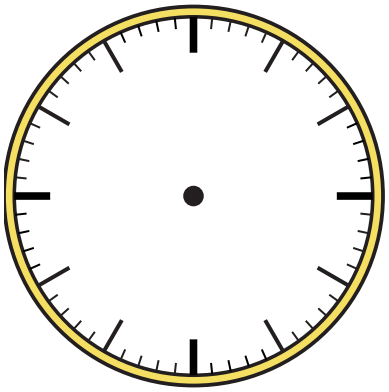

12:00

6) 1:45

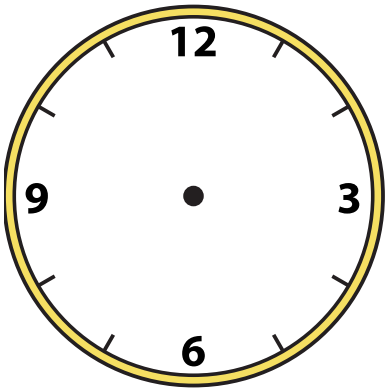

7)

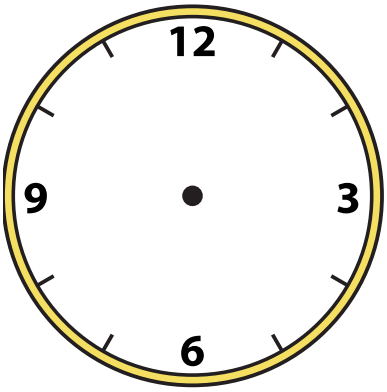

10:15

8) 3:15

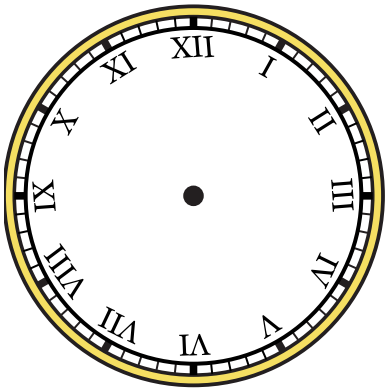

9)

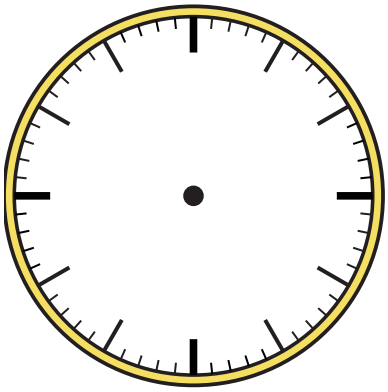

11:15

1-9	89	78	67	56	44	33	22	11	0

Création d'horloges Nom: **Clé**

Dessinez l'aiguille des heures et des minutes sur l'horloge pour qu'elle représente l'heure indiquée.

1) 6:45

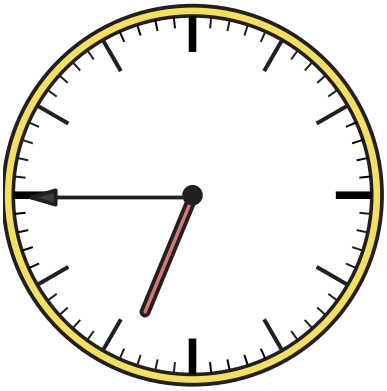

2)

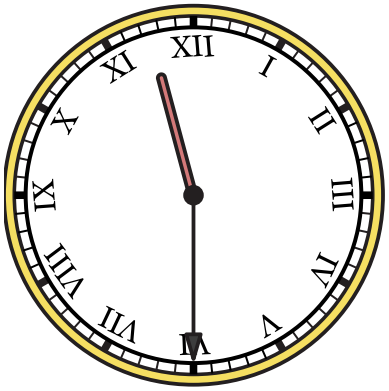

11:30

3)

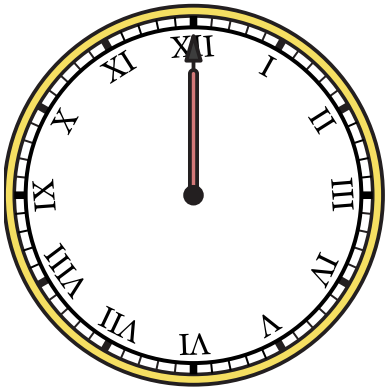

12:00

4) 9:45

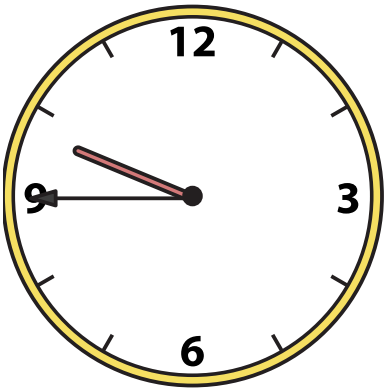

5)

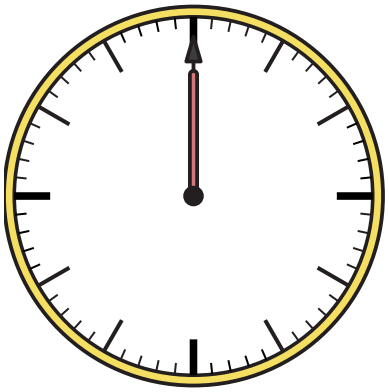

12:00

6) 1:45

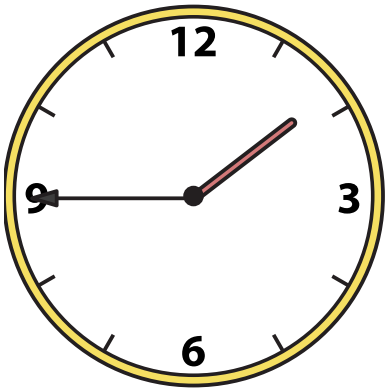

7)

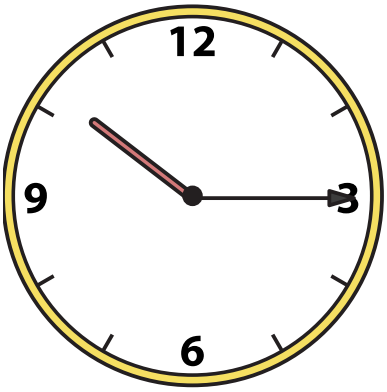

10:15

8) 3:15

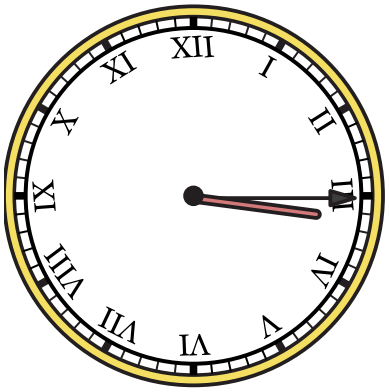

9)

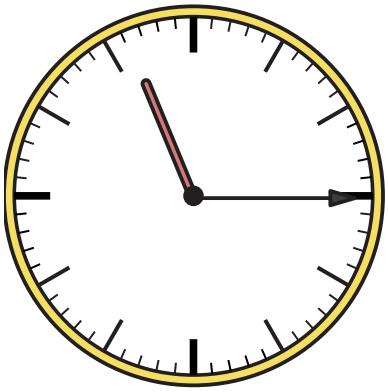

11:15

1-9	89	78	67	56	44	33	22	11	0