Dessinez l'aiguille des heures et des minutes sur l'horloge pour qu'elle représente l'heure indiquée.

1) 3:00

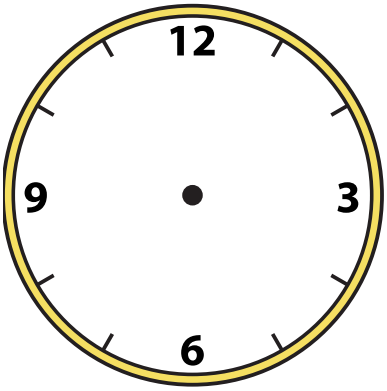

2)

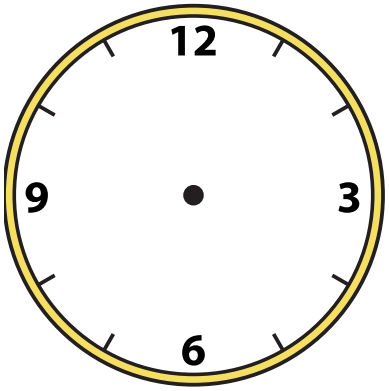

10:00

3) 5:30

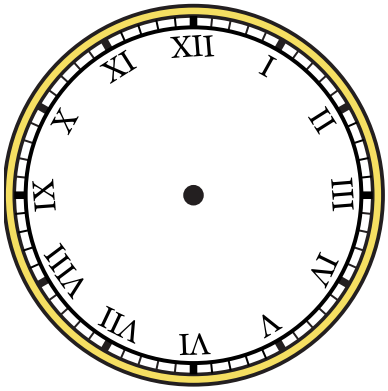

4) 7:00

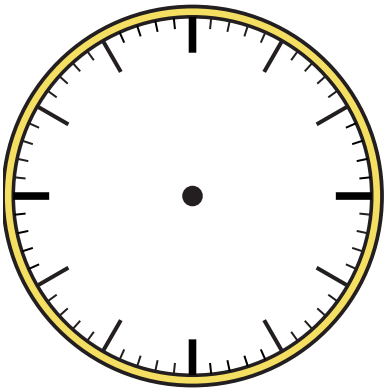

5)

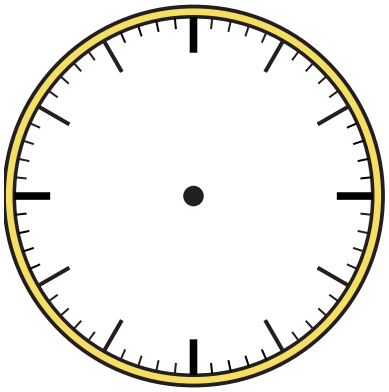

10:30

6) 2:15

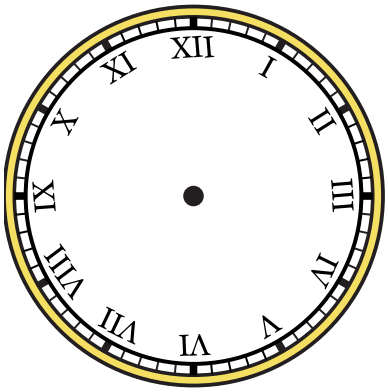

7) 7:45

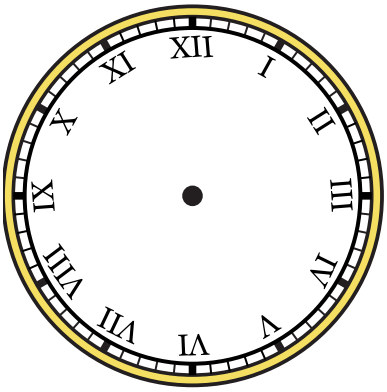

8) 9:30

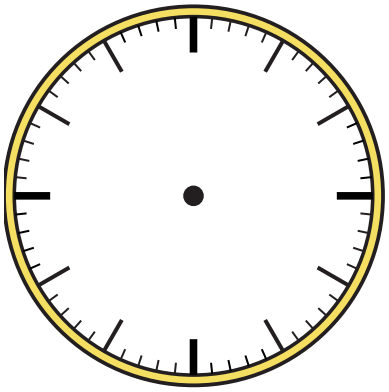

9) 1:15

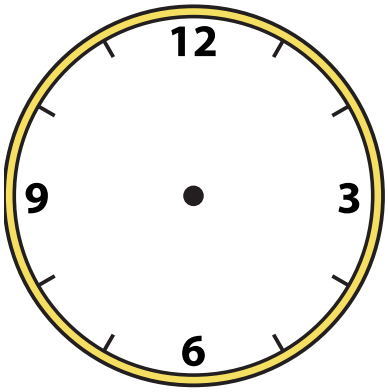

1-9	89	78	67	56	44	33	22	11	0

Création d'horloges Nom: **Clé**

Dessinez l'aiguille des heures et des minutes sur l'horloge pour qu'elle représente l'heure indiquée.

1) 3:00

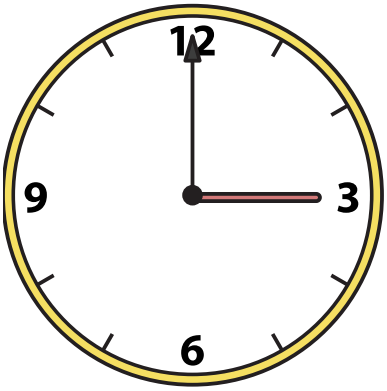

2)

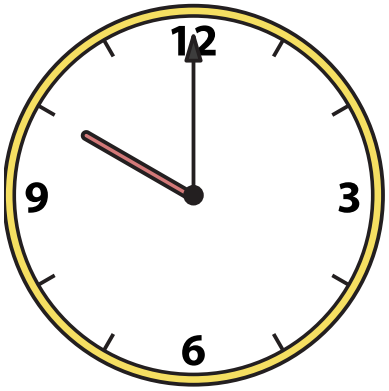

10:00

3) 5:30

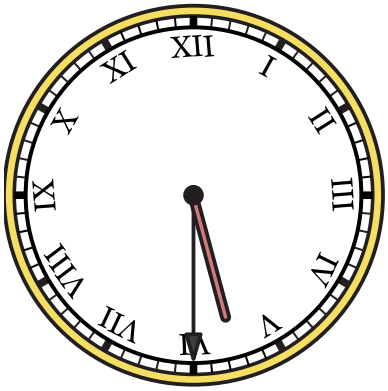

4) 7:00

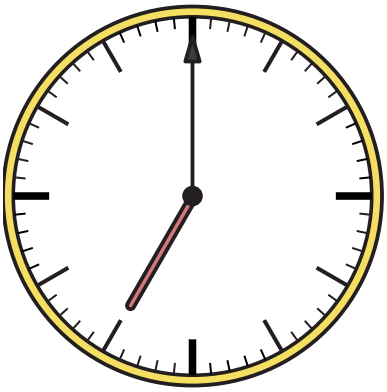

5)

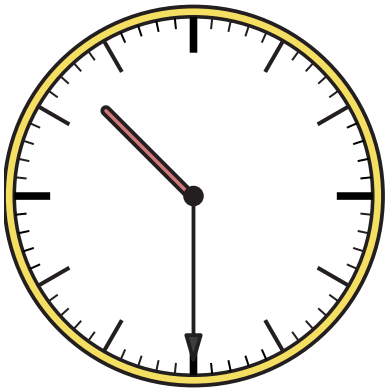

10:30

6) 2:15

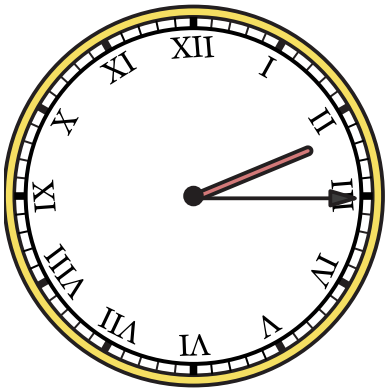

7) 7:45

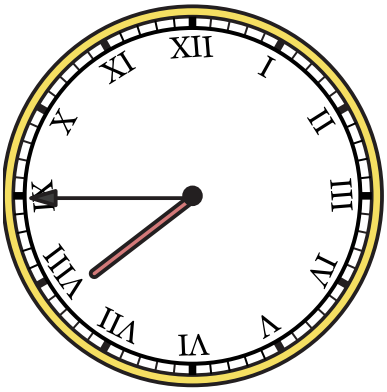

8) 9:30

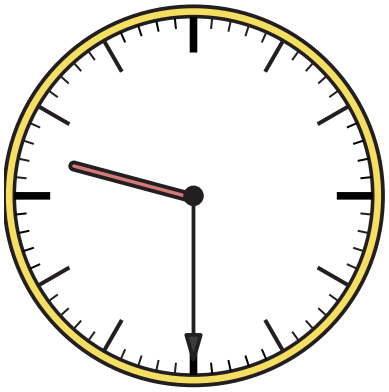

9) 1:15

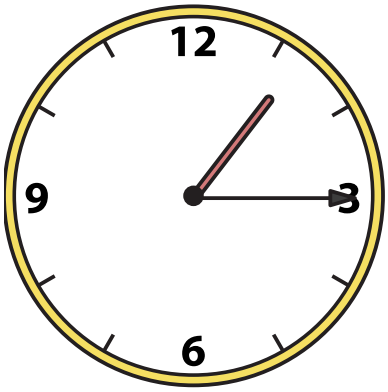