Création d'horloges Nom:

Dessinez l'aiguille des heures et des minutes sur l'horloge pour qu'elle représente l'heure indiquée.

1) 7:45

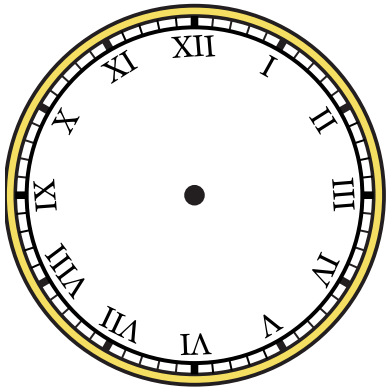

2) 9:15

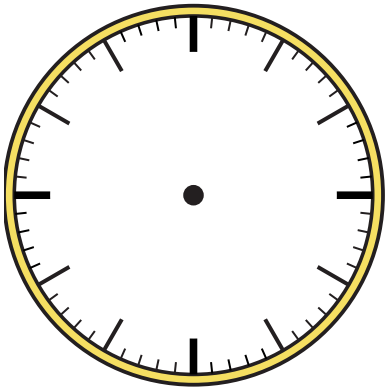

3) 7:30

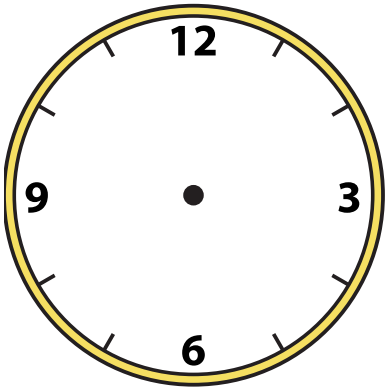

4)

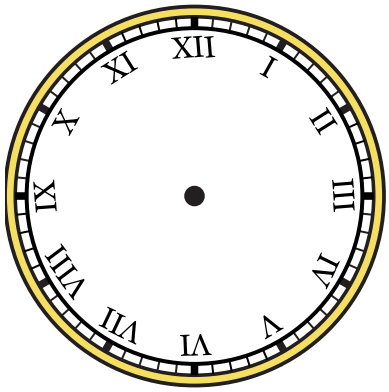

10:30

5)

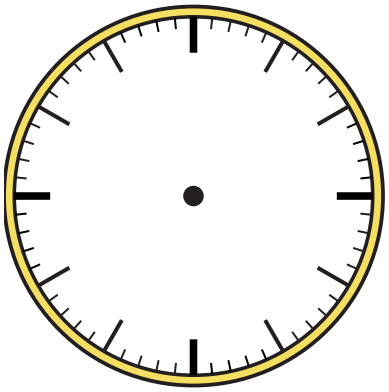

12:30

6)

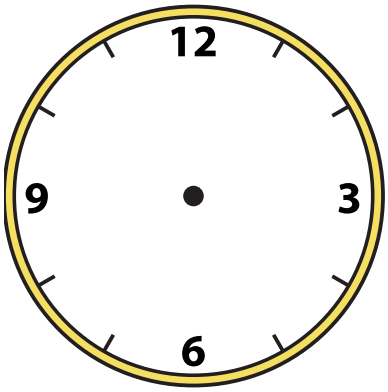

10:00

7)

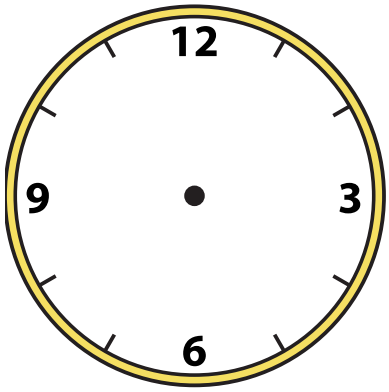

11:00

8)

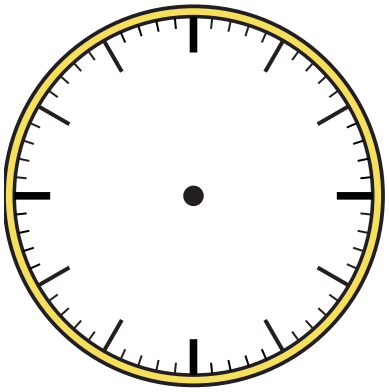

12:45

9) 1:45

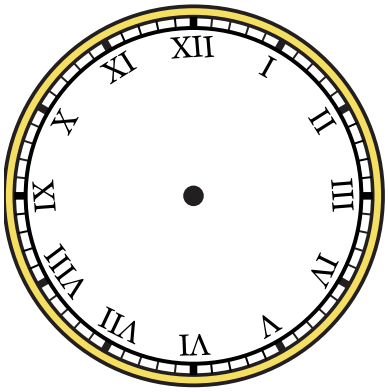

Création d'horloges Nom: **Clé**

Dessinez l'aiguille des heures et des minutes sur l'horloge pour qu'elle représente l'heure indiquée.

1) 7:45

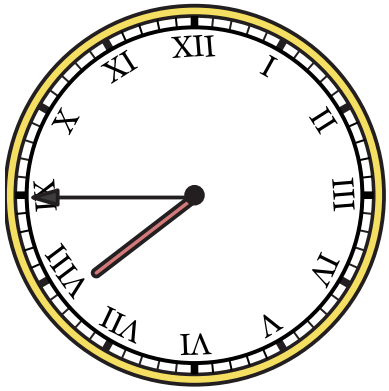

2) 9:15

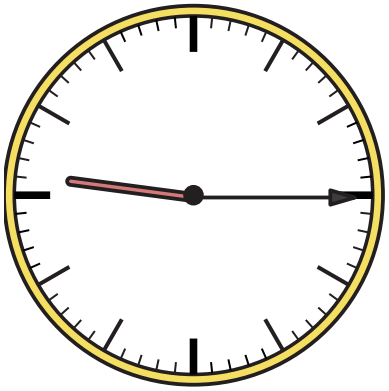

3) 7:30

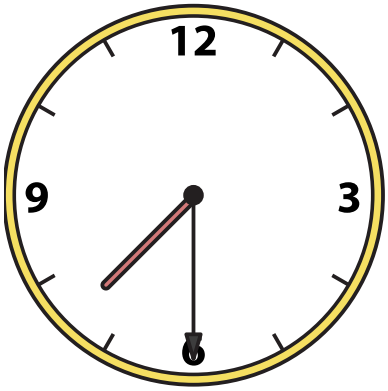

4)

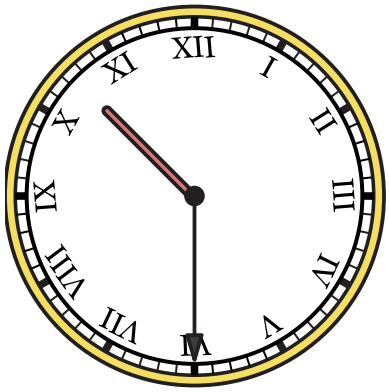

10:30

5)

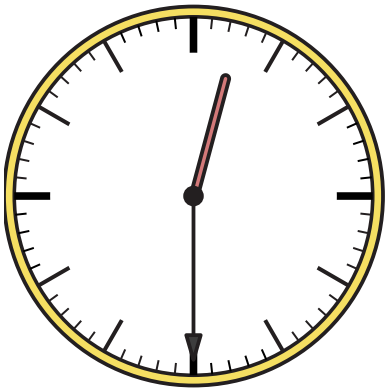

12:30

6)

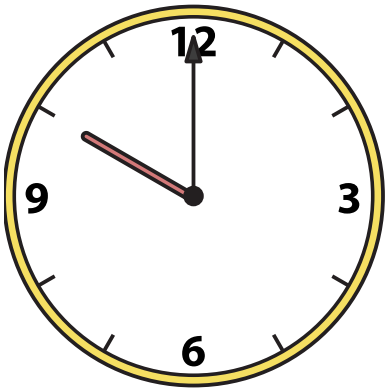

10:00

7)

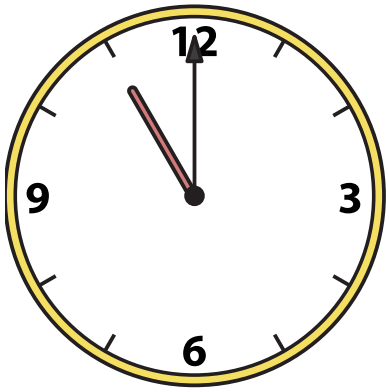

11:00

8)

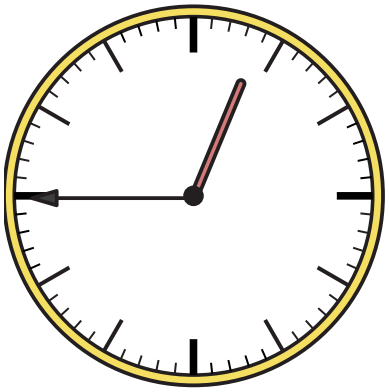

12:45

9) 1:45

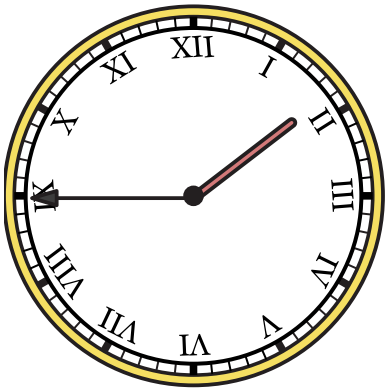