Création d'horloges Nom:

Dessinez l'aiguille des heures et des minutes sur l'horloge pour qu'elle représente l'heure indiquée.

1)

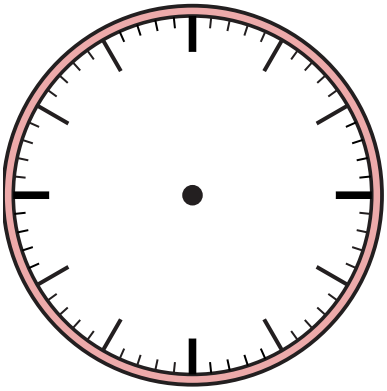

11:55

2) 7:15

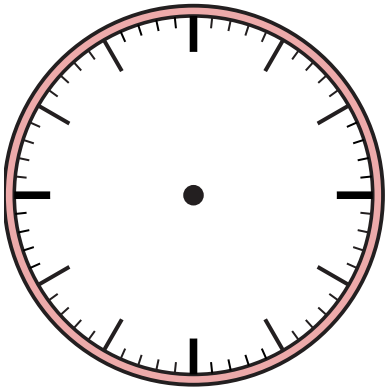

3) 8:15

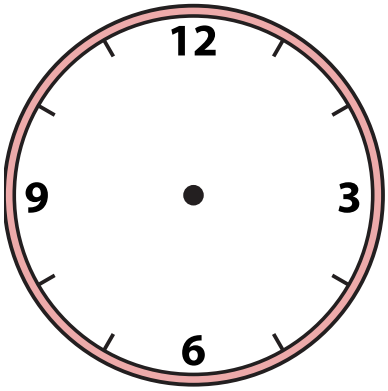

4)

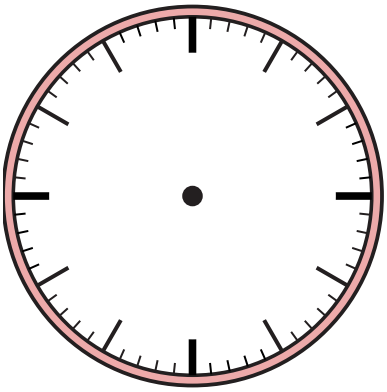

10:17

5) 8:29

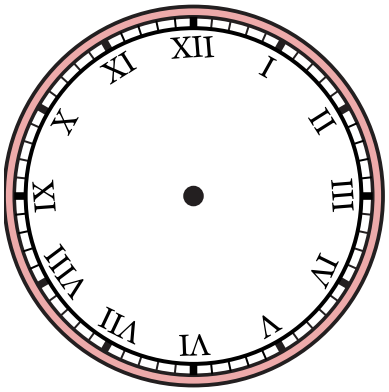

6) 2:09

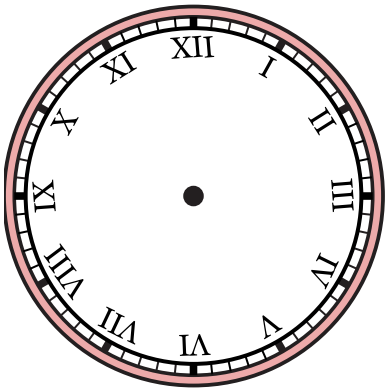

7)

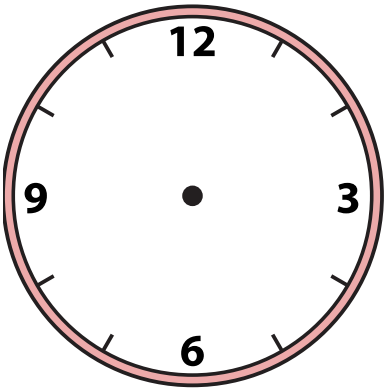

12:43

8) 4:16

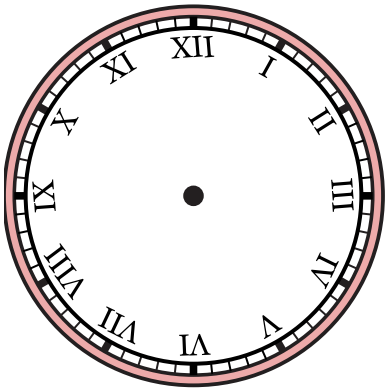

9)

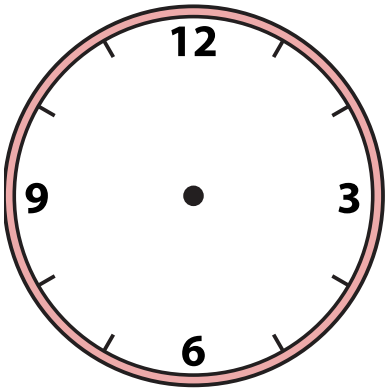

12:50

1-9	89	78	67	56	44	33	22	11	0

Création d'horloges Nom: **Clé**

Dessinez l'aiguille des heures et des minutes sur l'horloge pour qu'elle représente l'heure indiquée.

1)

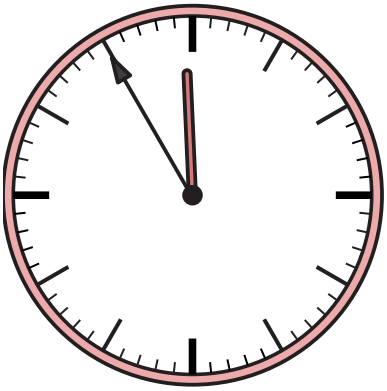

11:55

2) 7:15

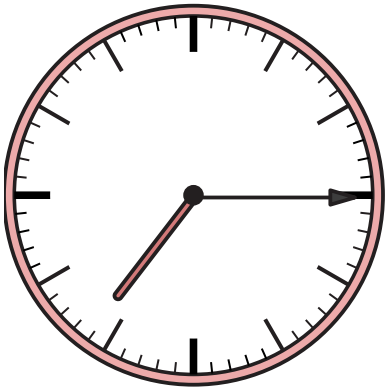

3) 8:15

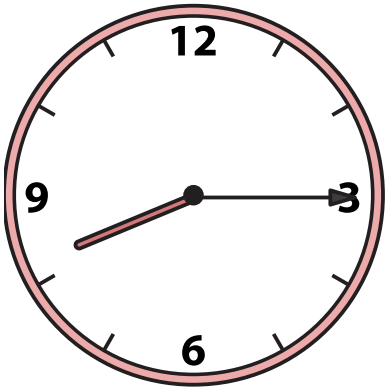

4)

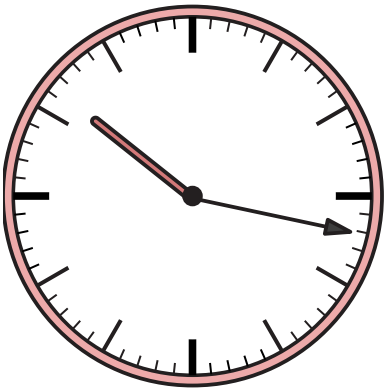

10:17

5) 8:29

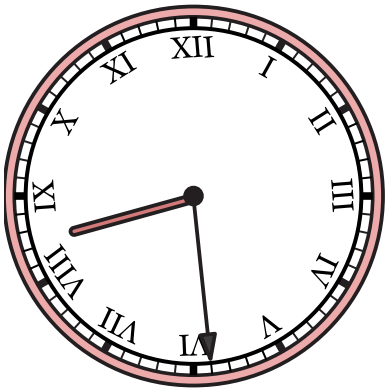

6) 2:09

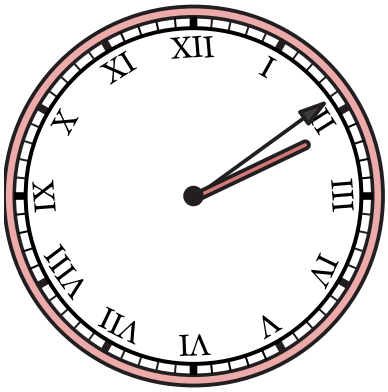

7)

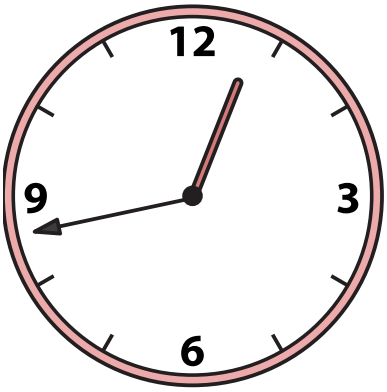

12:43

8) 4:16

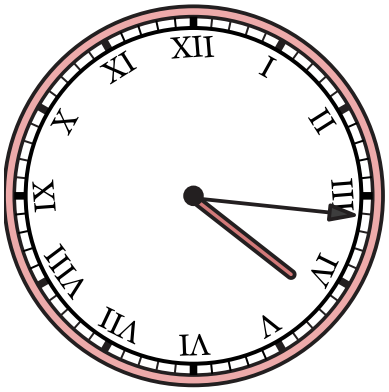

9)

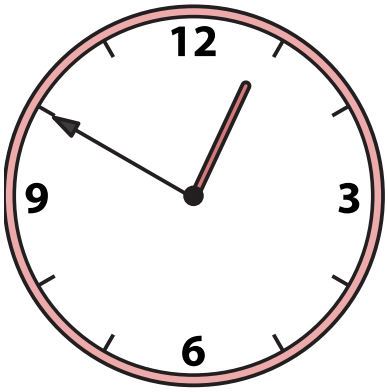

12:50

1-9	89	78	67	56	44	33	22	11	0