Création d'horloges Nom:

Dessinez l'aiguille des heures et des minutes sur l'horloge pour qu'elle représente l'heure indiquée.

1) 6:00

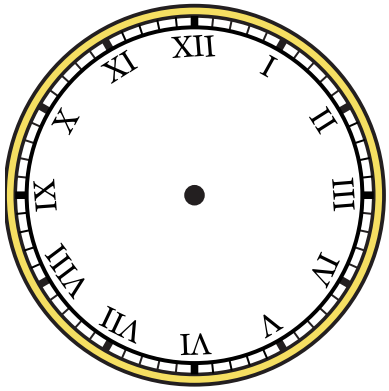

2)

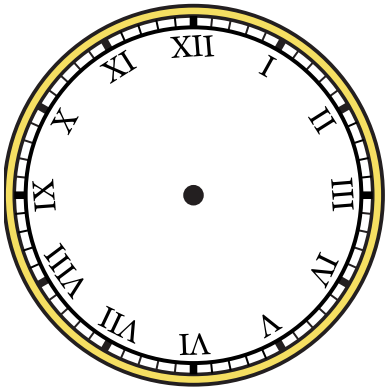

12:40

3)

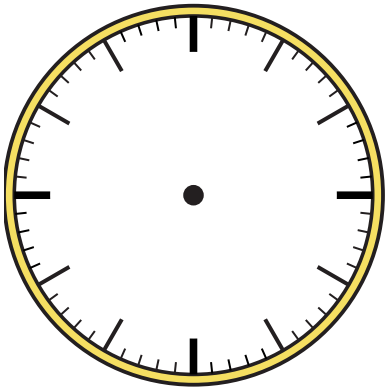

12:35

4) 8:15

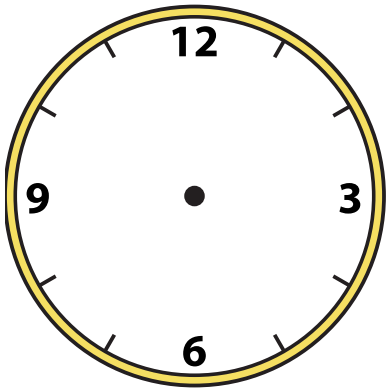

5) 9:35

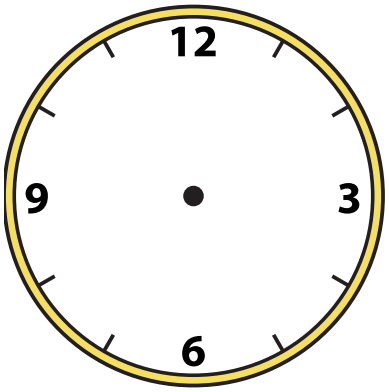

6) 2:55

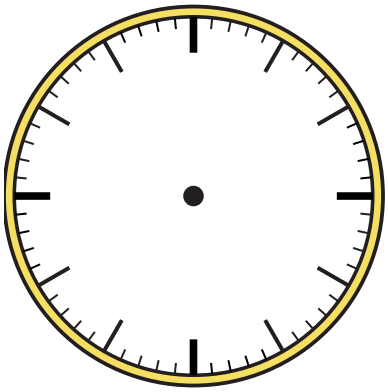

7) 8:10

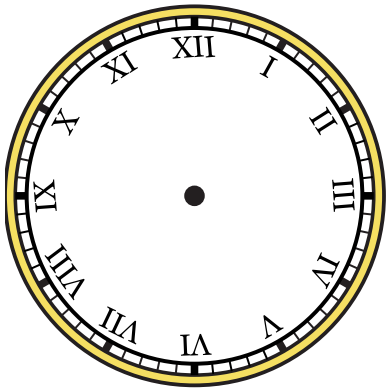

8) 5:40

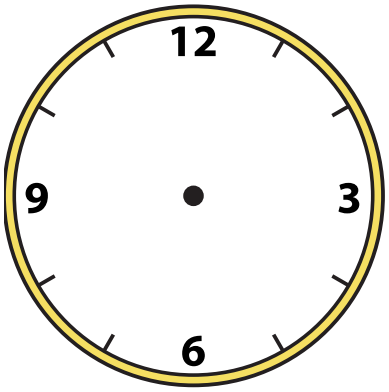

9) 9:55

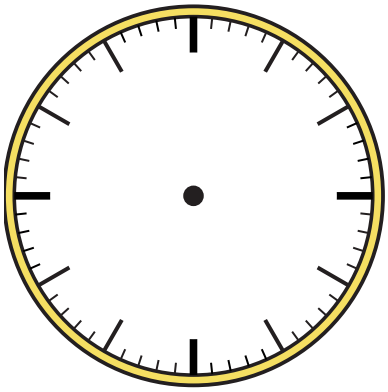

1-9	89	78	67	56	44	33	22	11	0

Création d'horloges Nom: **Clé**

Dessinez l'aiguille des heures et des minutes sur l'horloge pour qu'elle représente l'heure indiquée.

1) 6:00

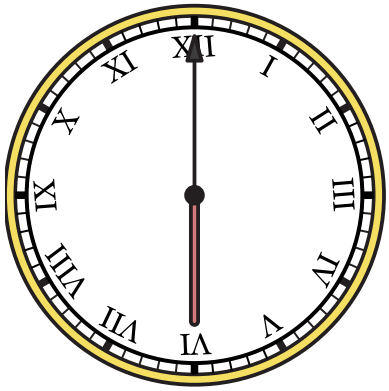

2)

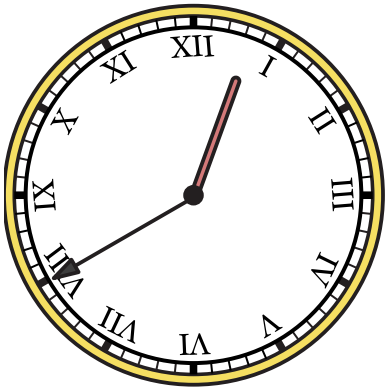

12:40

3)

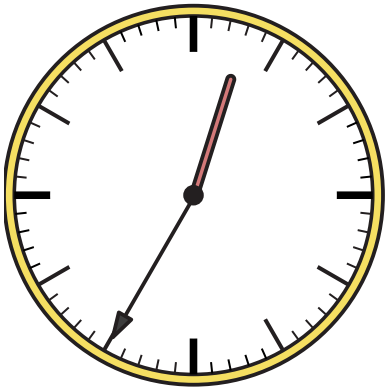

12:35

4) 8:15

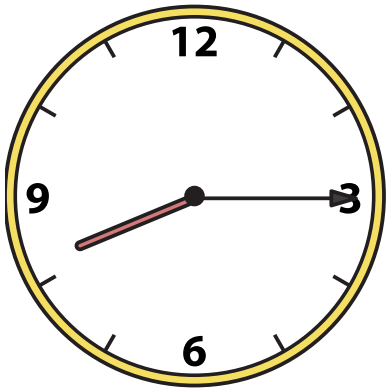

5) 9:35

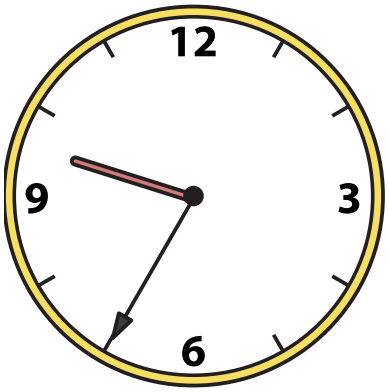

6) 2:55

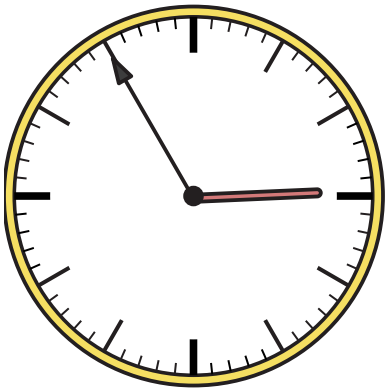

7) 8:10

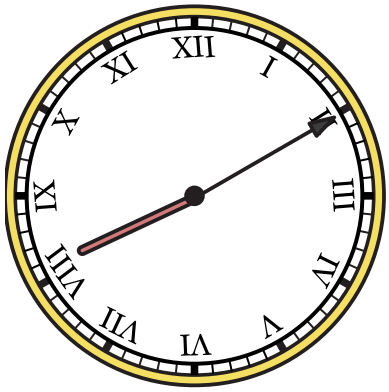

8) 5:40

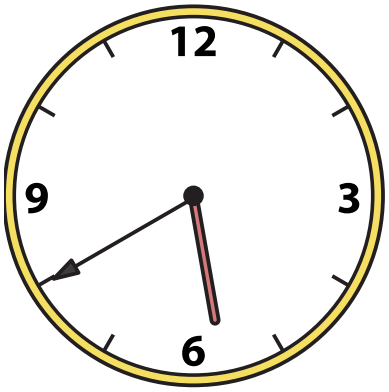

9) 9:55

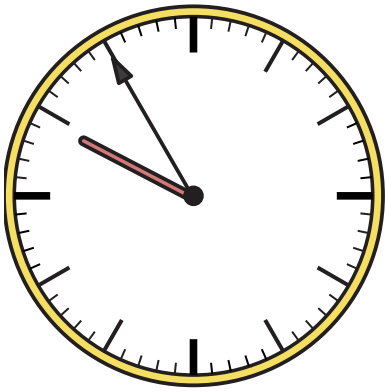