Trouver l'heure de début avec une ligne numérique Nom:

Résoudre chaque problème.

1)

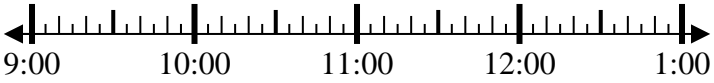

Start: _____
Elapsed: 1 hr et 25 mins
End: 10:45

2)

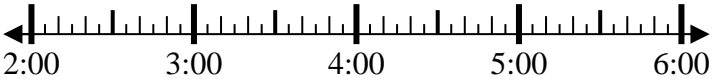

Start: _____
Elapsed: 2 hrs et 55 mins
End: 4:55

3)

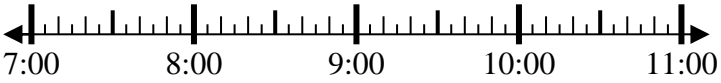

Start: _____
Elapsed: 2 hrs et 15 mins
End: 9:55

4)

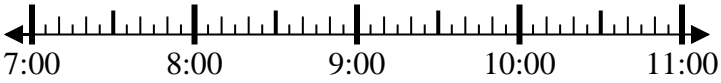

Start: _____
Elapsed: 1 hr et 10 mins
End: 8:25

5)

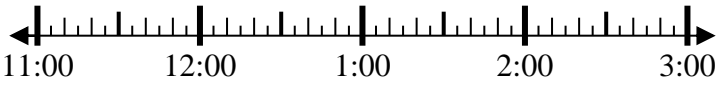

Start: _____
Elapsed: 2 hrs et 25 mins
End: 1:40

6)

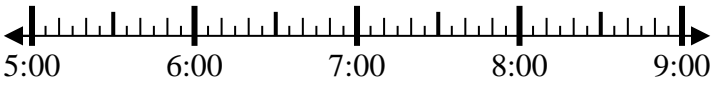

Start: _____
Elapsed: 1 hr et 25 mins
End: 6:55

7)

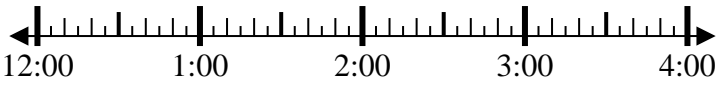

Start: _____
Elapsed: 2 hrs et 40 mins
End: 2:40

8)

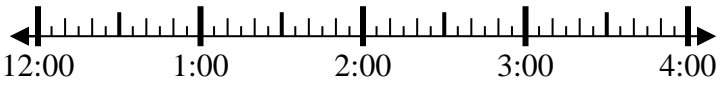

Start: _____
Elapsed: 1 hr et 20 mins
End: 1:35

Réponses

1. _____
2. _____
3. _____
4. _____
5. _____
6. _____
7. _____
8. _____

1-8	88	75	63	50	38	25	13	0

Trouver l'heure de début avec une ligne numérique Nom: **Clé**

Résoudre chaque problème.

1)

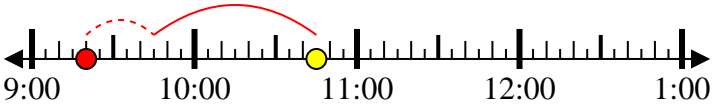

Start: 9:20
Elapsed: 1 hr et 25 mins
End: 10:45

2)

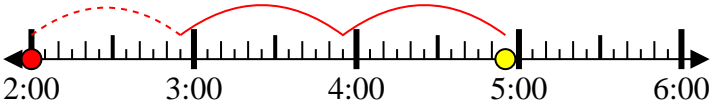

Start: 2:00
Elapsed: 2 hrs et 55 mins
End: 4:55

3)

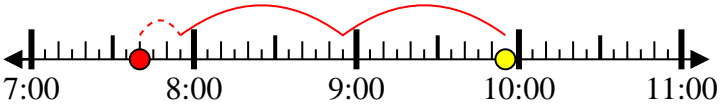

Start: 7:40
Elapsed: 2 hrs et 15 mins
End: 9:55

4)

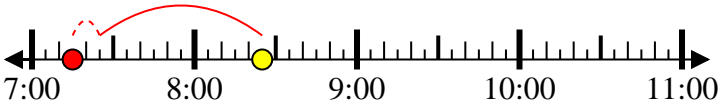

Start: 7:15
Elapsed: 1 hr et 10 mins
End: 8:25

5)

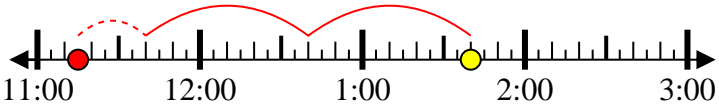

Start: 11:15
Elapsed: 2 hrs et 25 mins
End: 1:40

6)

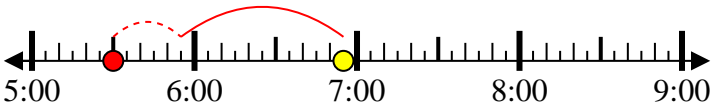

Start: 5:30
Elapsed: 1 hr et 25 mins
End: 6:55

7)

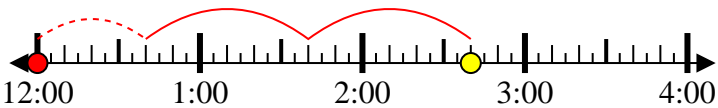

Start: 12:00
Elapsed: 2 hrs et 40 mins
End: 2:40

8)

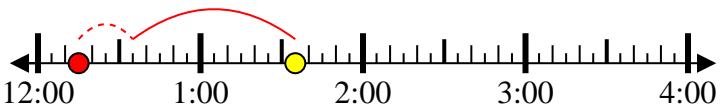

Start: 12:15
Elapsed: 1 hr et 20 mins
End: 1:35

Réponses

1. **9:20**
2. **2:00**
3. **7:40**
4. **7:15**
5. **11:15**
6. **5:30**
7. **12:00**
8. **12:15**

1-8	88	75	63	50	38	25	13	0