Compléter les Droites Numériques Nom:

Remplissez les blancs sur une droite numérique. Les incréments sont de 1.

1)

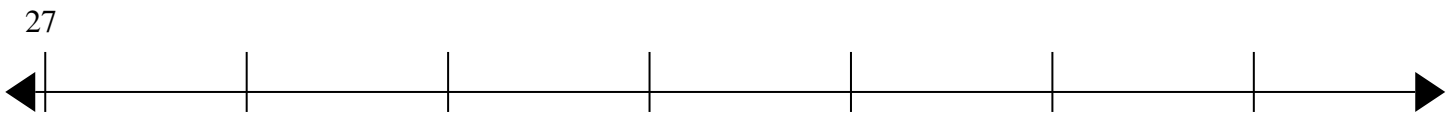

2)

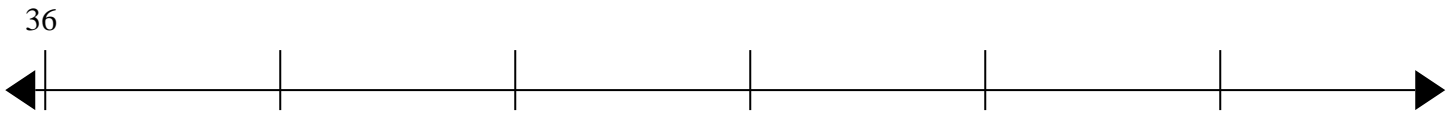

3)

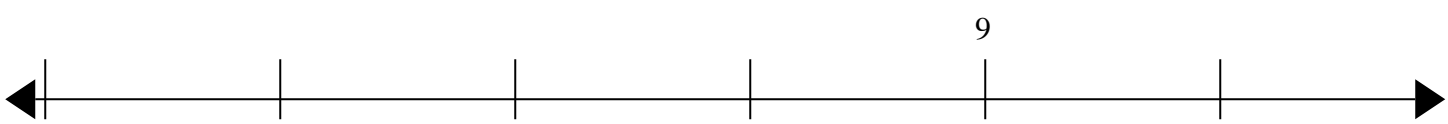

4)

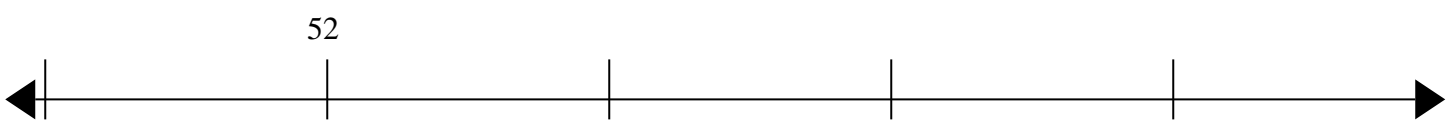

5)

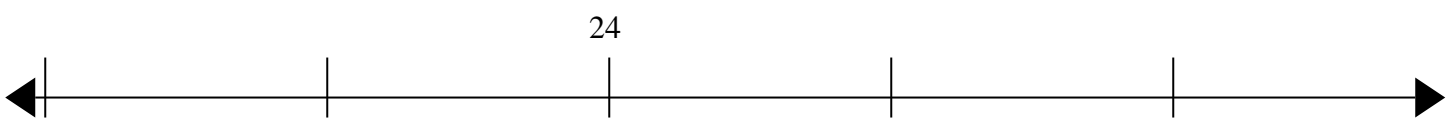

6)

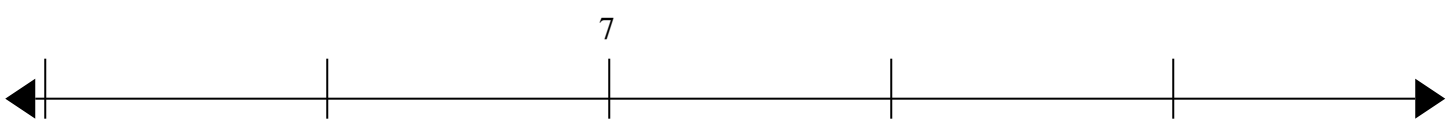

7)

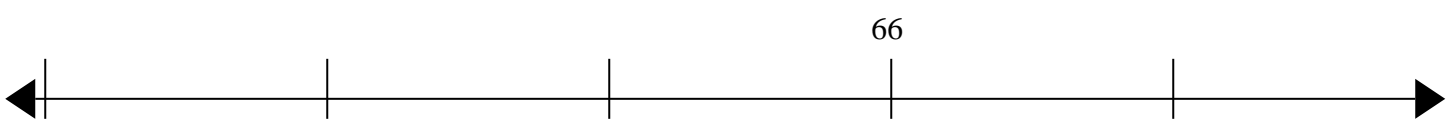

8)

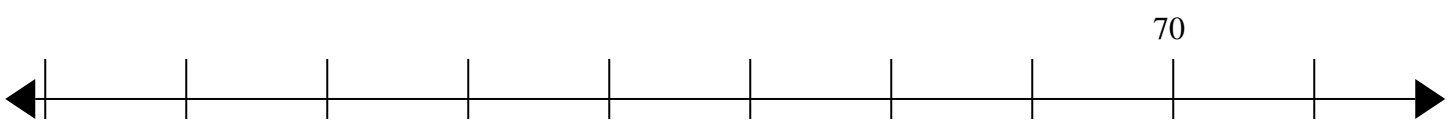

9)

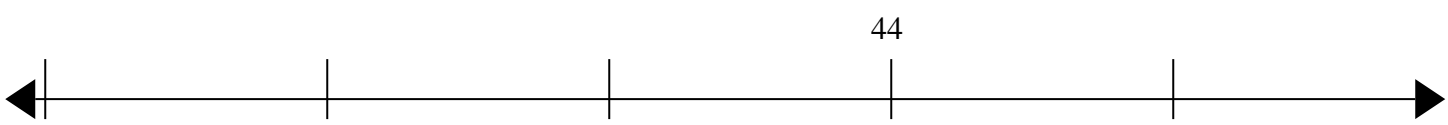

10)

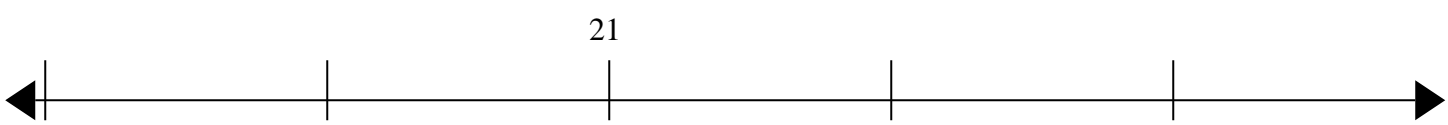

1-10	90	80	70	60	50	40	30	20	10	0

Compléter les Droites Numériques Nom: **Clé**

Remplissez les blancs sur une droite numérique. Les incréments sont de 1.

1) 27 28 29 30 31 32 33

2) 36 37 38 39 40 41

3) 5 6 7 8 9 10

4) 51 52 53 54 55

5) 22 23 24 25 26

6) 5 6 7 8 9

7) 63 64 65 66 67

8) 62 63 64 65 66 67 68 69 70 71

9) 41 42 43 44 45

10) 19 20 21 22 23

1-10	90	80	70	60	50	40	30	20	10	0